NOME:

PROFESSORA: DATA:___/___/_____

CONTE E MARQUE UM X NA QUANTIDADE CERTA

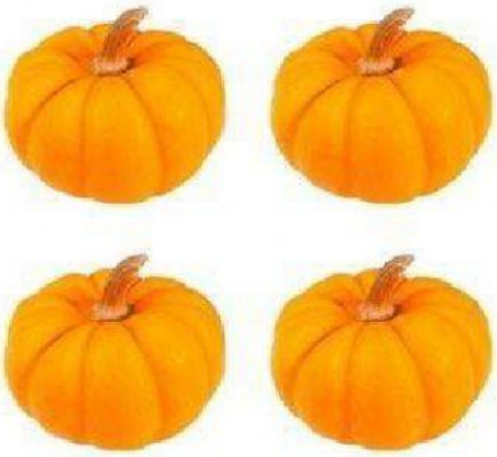

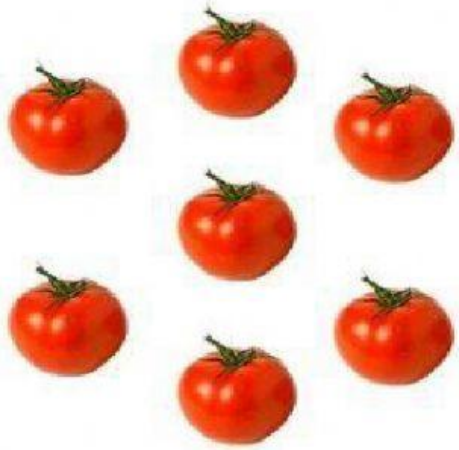

5	3	4	6	7	5

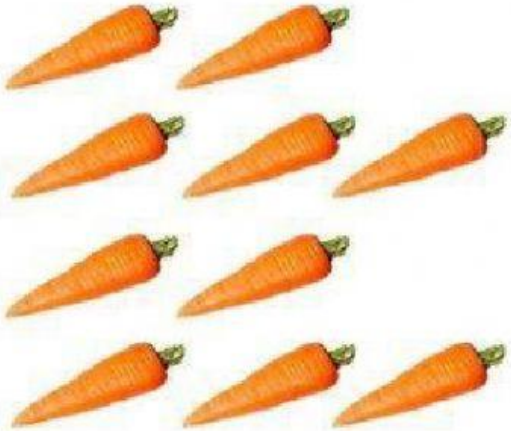

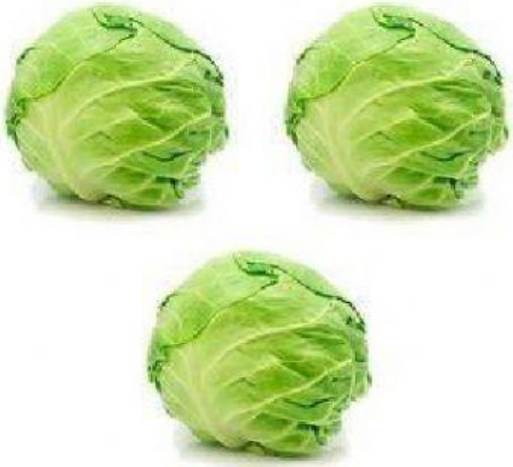

6	8	10	4	2	3

LIVEWORKSHEETS