How do these 3D Shapes Move?

For each 3D shape below, select "yes" or "no" for each type of movement that is listed on the side. If the shape can do it, then choose "yes", but if it can't, then choose "no".

	sphere 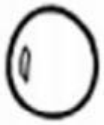	cylinder 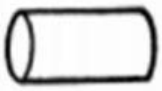	cube 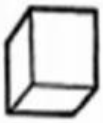	cone 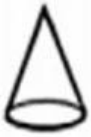
It rolls.	Yes No	Yes No	Yes No	Yes No
It can slide.	Yes No	Yes No	Yes No	Yes No
It stacks.	Yes No	Yes No	Yes No	Yes No

LIVEWORKSHEETS