Họ và tên: .....

*Ngày …. tháng …. năm 202…*

# PHIẾU TOÁN SỐ 44

## *Phép trừ trong phạm vi 10*

### 1. Số?

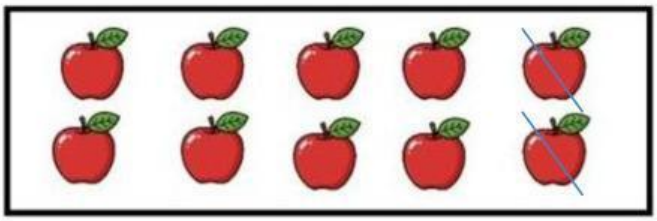

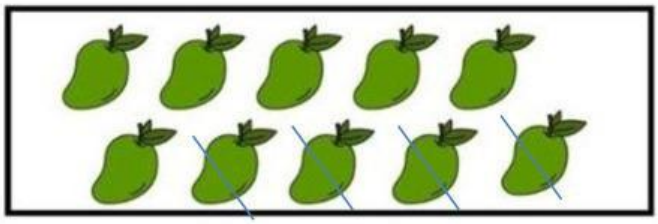

### 2. Số?

| | | | |
|---|---|---|---|
| 1 + 9 = ….. | 2 + 8 = ….. | 3 + 7 = ….. | 4 + 6 = ….. |
| 10 – 1 = ….. | 10 – 2 = ….. | 10 – 3 = ….. | 10 – 4 = ….. |
| 10 – 8 = ….. | 10 – 8 = ….. | 10 – 7 = ….. | 10 – 5 = ….. |

### 3. Số?

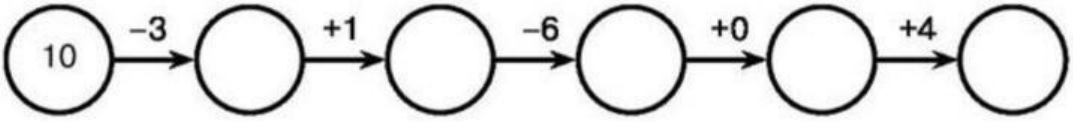


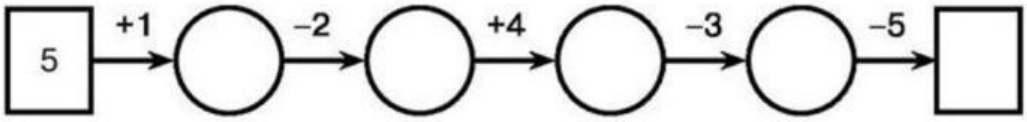


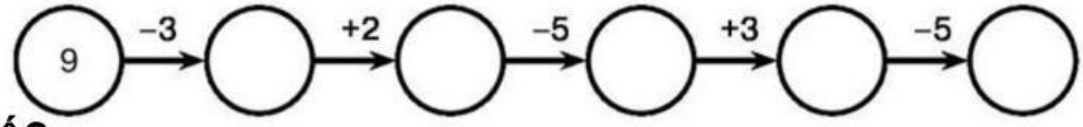


### 4. Số?

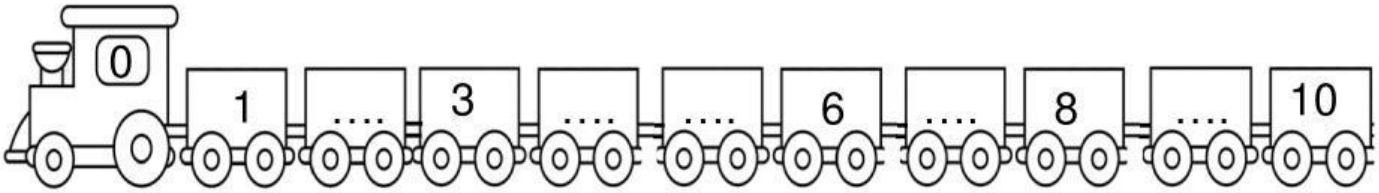


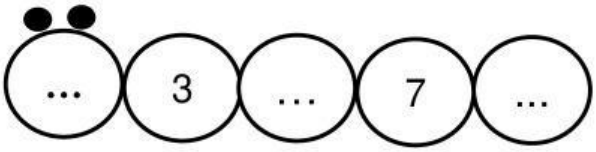


| | | | | | |
|---|---|---|---|---|---|
| 10 | 8 | … | 4 | … | 0 |



LIVEWORKSHEETS

## 5. Số?

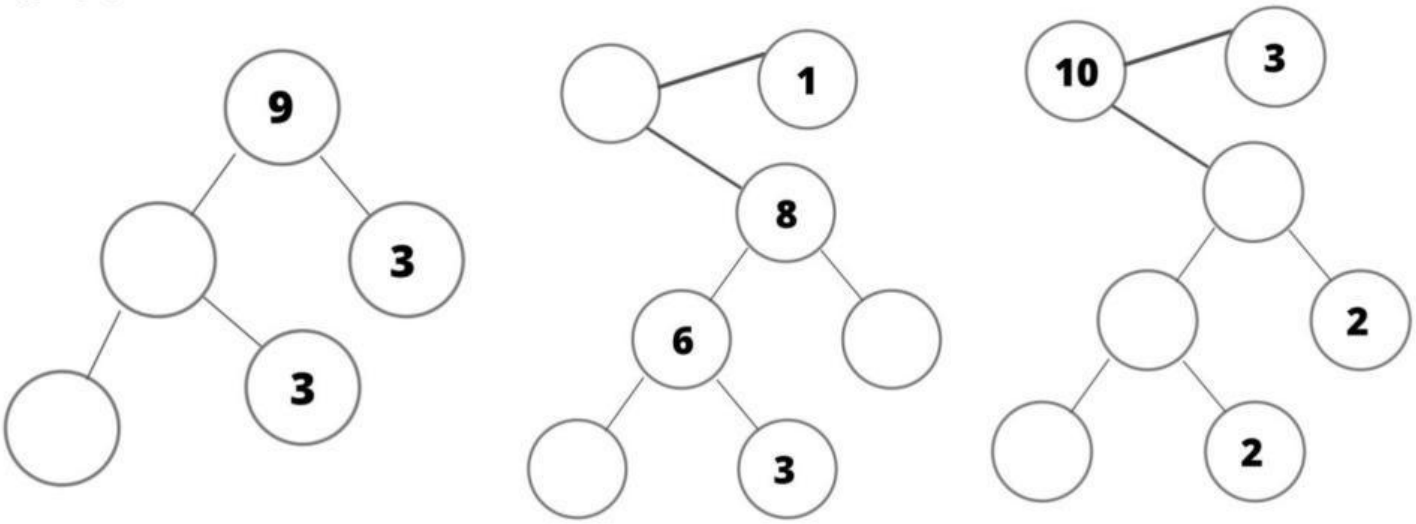


## 6. Số?

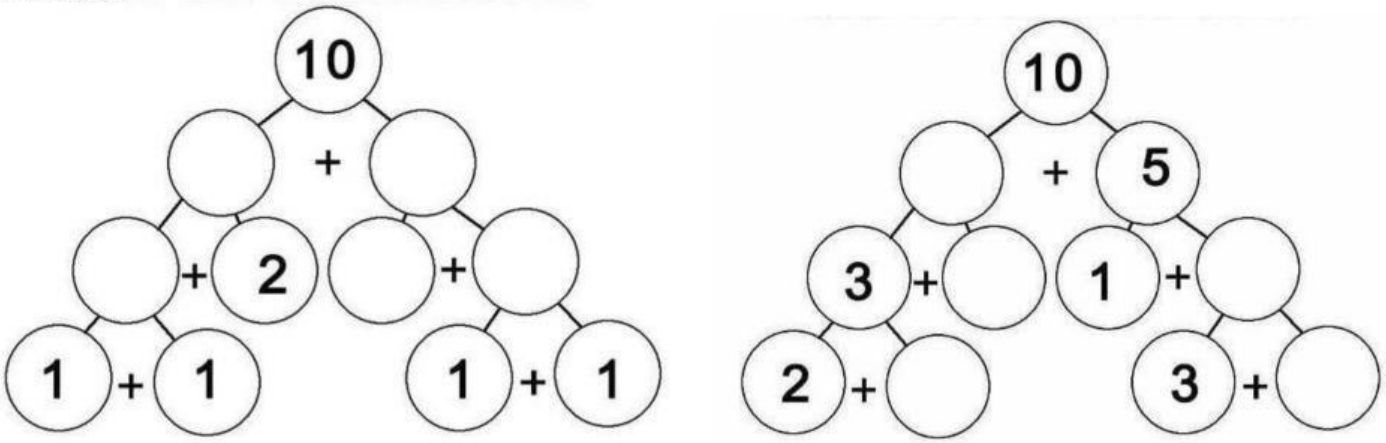


## 7. Số?

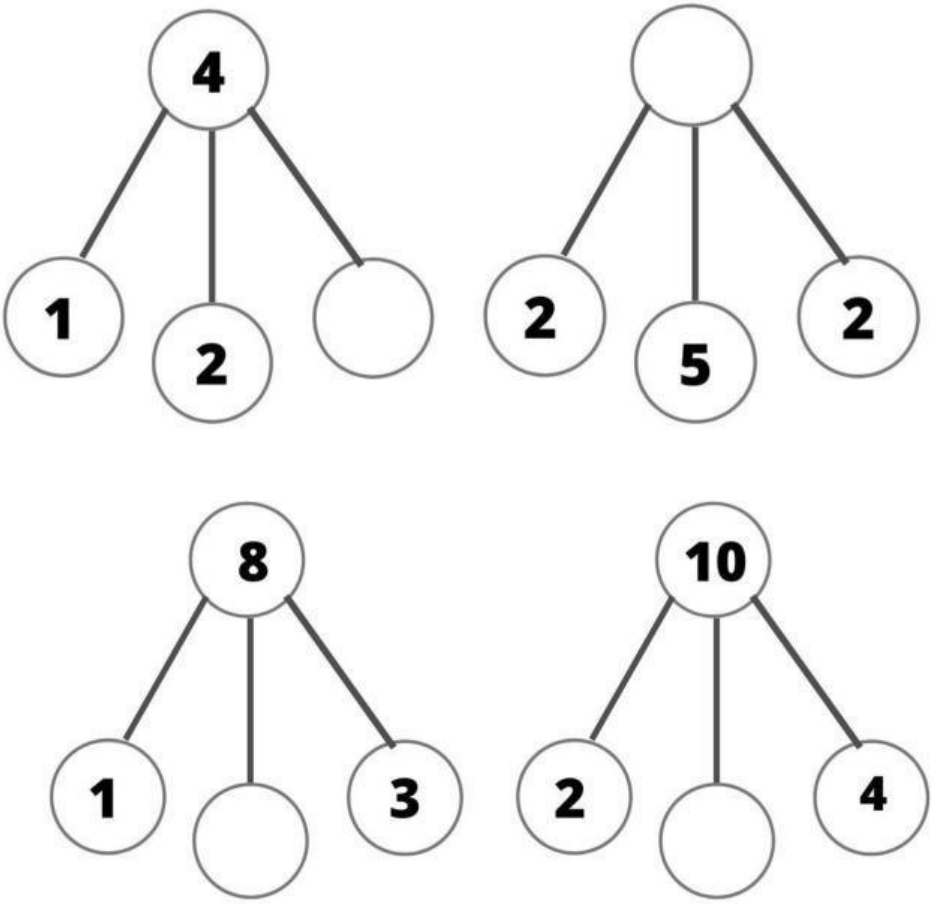