



¿Cuántas frutas hay?


Cuenta las frutas y escribe el número correcto.




Three red apples are shown in a row. To the right of the apples is an equals sign (=) and a dotted line (.....) for writing the answer.




Five oranges are shown in a row. To the right of the oranges is an equals sign (=) and a dotted line (.....) for writing the answer.



Four pineapples are shown in a row. To the right of the pineapples is an equals sign (=) and a dotted line (.....) for writing the answer.



Two slices of watermelon are shown in a row. To the right of the watermelon slices is an equals sign (=) and a dotted line (.....) for writing the answer.



One lemon is shown. To the right of the lemon is an equals sign (=) and a dotted line (.....) for writing the answer.