

IDENTIFY 3D SHAPES

Name: _____

Date: _____

Class: _____

1. Write the name of each shape.

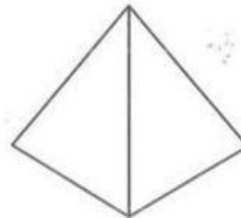
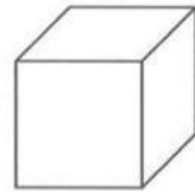
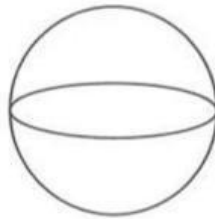
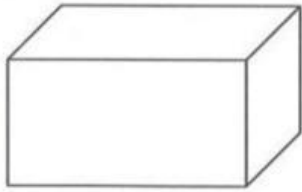
cylinder

cuboid

sphere

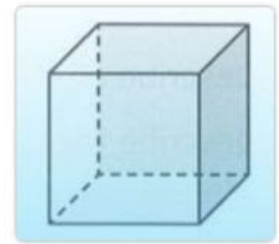
cube

pyramid

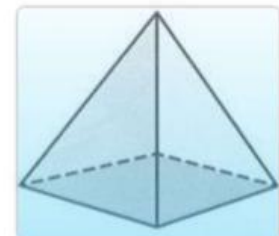



2. Choose the correct shape.

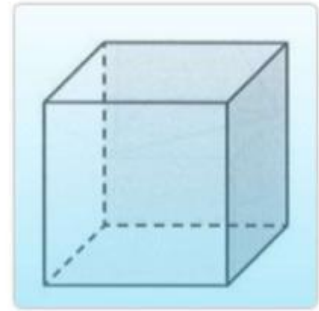
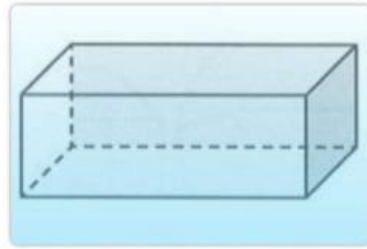
cube



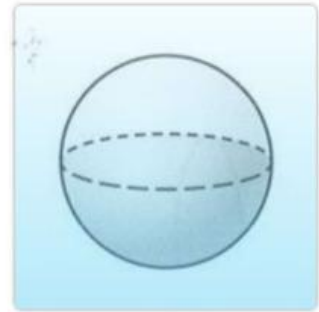

pyramid




cuboid



cylinder



3. Choose the correct word.



cylinder

sphere

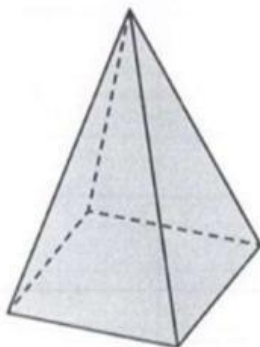
pyramid



pyramid

sphere

cylinder



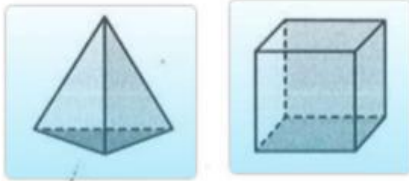
sphere

cuboid

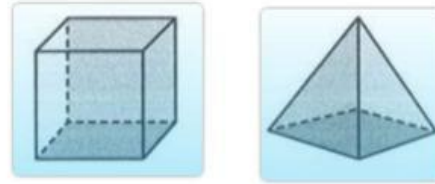
pyramid

4. Choose the correct shape.

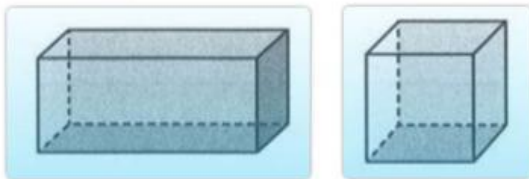
This is a cube.



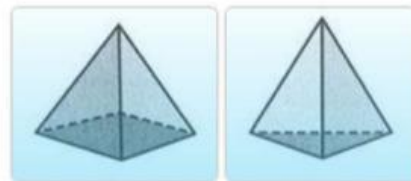
This is a pyramid.




This is a cuboid.



This is a square-based pyramid.



5. Write the name of the shape that each object looks like.



cube



sphere



cylinder

