COUNT SHAPES!

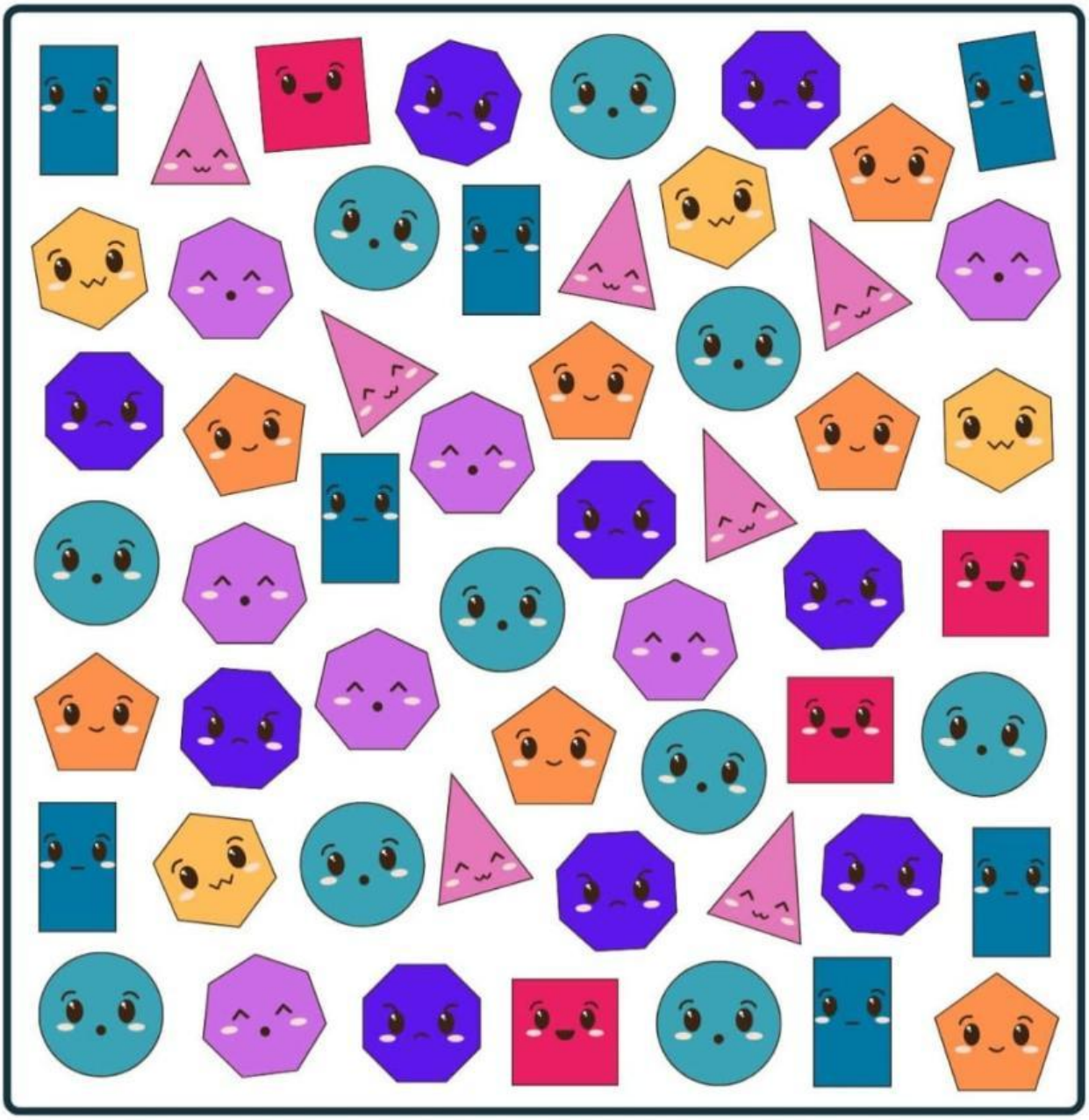

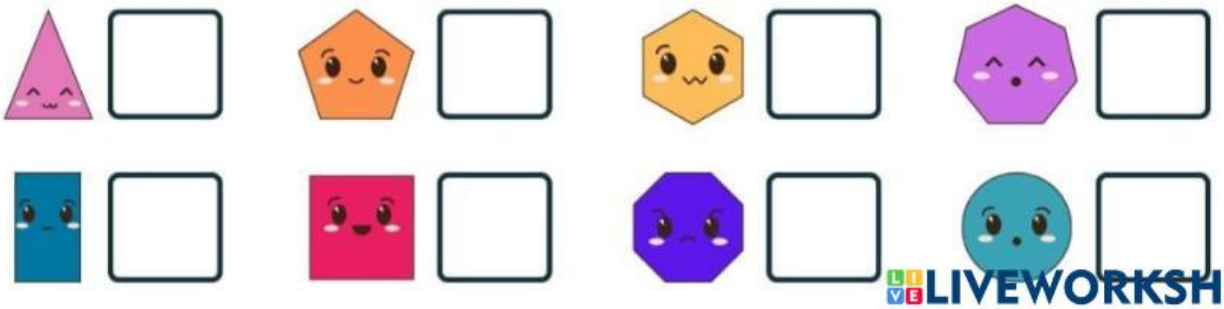

Count the shapes and write your answers in the boxes below

LIVEWORKSHEETS