Congruent Triangles Theorems-G10

Name:

Q: Match the Diagram with the appropriate congruent triangles theorem

Congruent Triangle Theorems	Diagrams
SAS	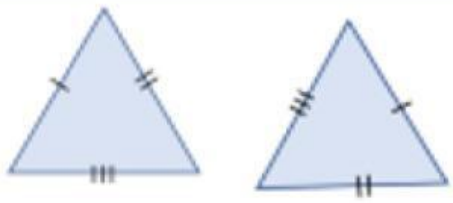
AAS	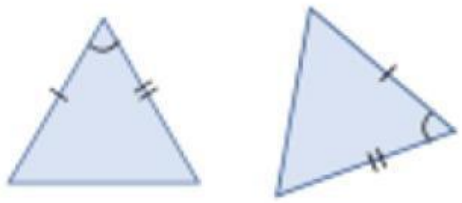
SSS	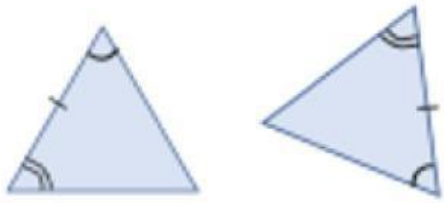
ASA	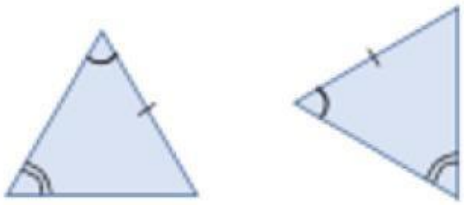

LIVEWORKSHEETS