



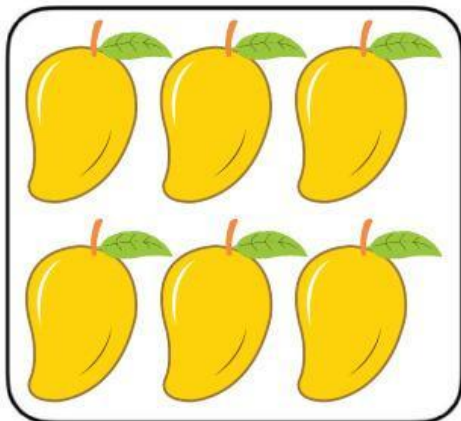
# Berapa Jumlah Buah Dibawah Ini?



=



=



=

**Hitunglah Hasil Penjumlahan  
dan Pengurangan Dibawah Ini**

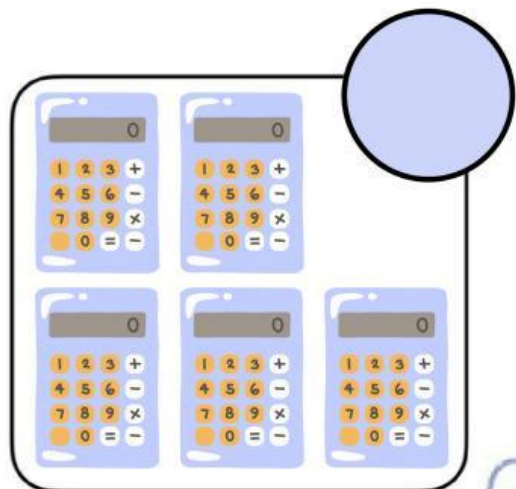
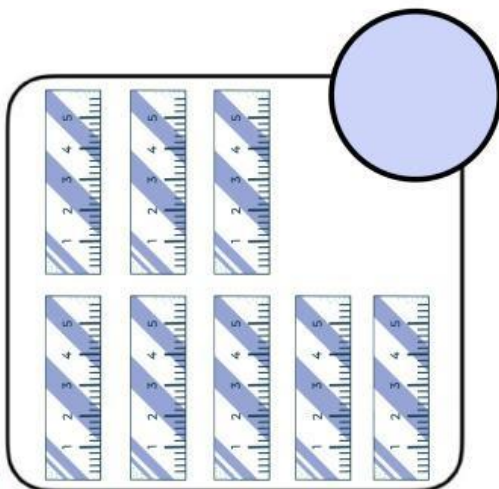
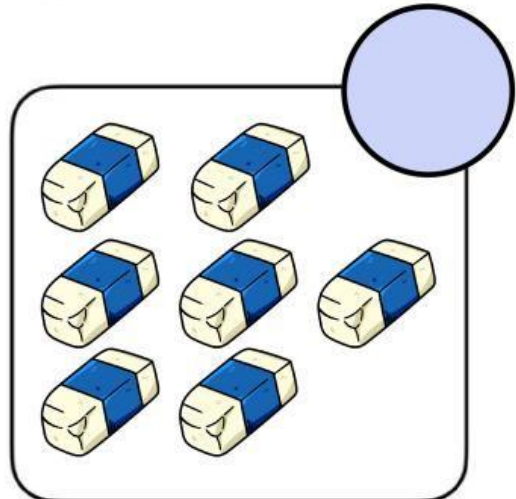
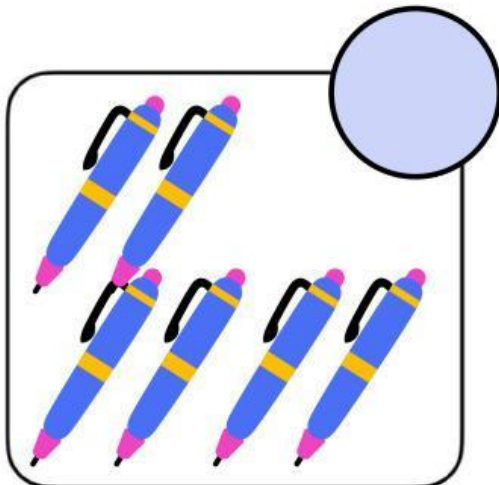
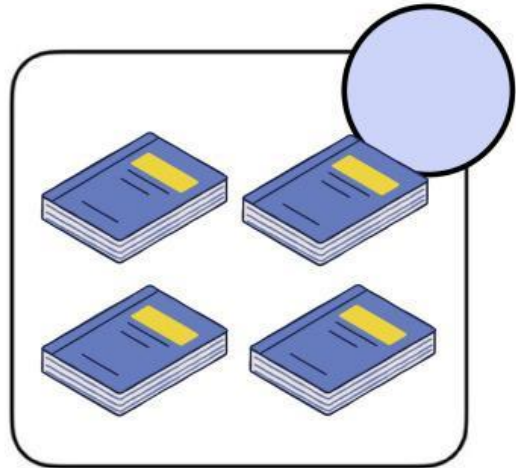
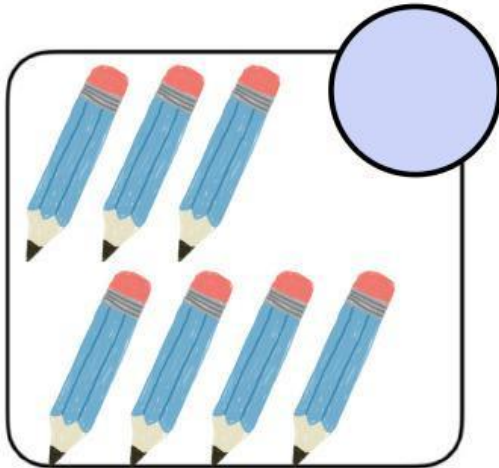
$$\boxed{2} + \boxed{3} = \boxed{\phantom{00}}$$

$$\boxed{3} + \boxed{5} = \boxed{\phantom{00}}$$

$$\boxed{5} - \boxed{2} = \boxed{\phantom{00}}$$


$$\boxed{8} - \boxed{3} = \boxed{\phantom{00}}$$

# Berikan Centang Pada Benda yang Berjumlah 7






# Berapa Jumlah Hewan Dibawah Ini?



3

6

8



4

3

2

Hitung Hasil Penjumlahan, lalu  
Hubungkan dengan jawaban Yang  
Benar

