Simple Addition

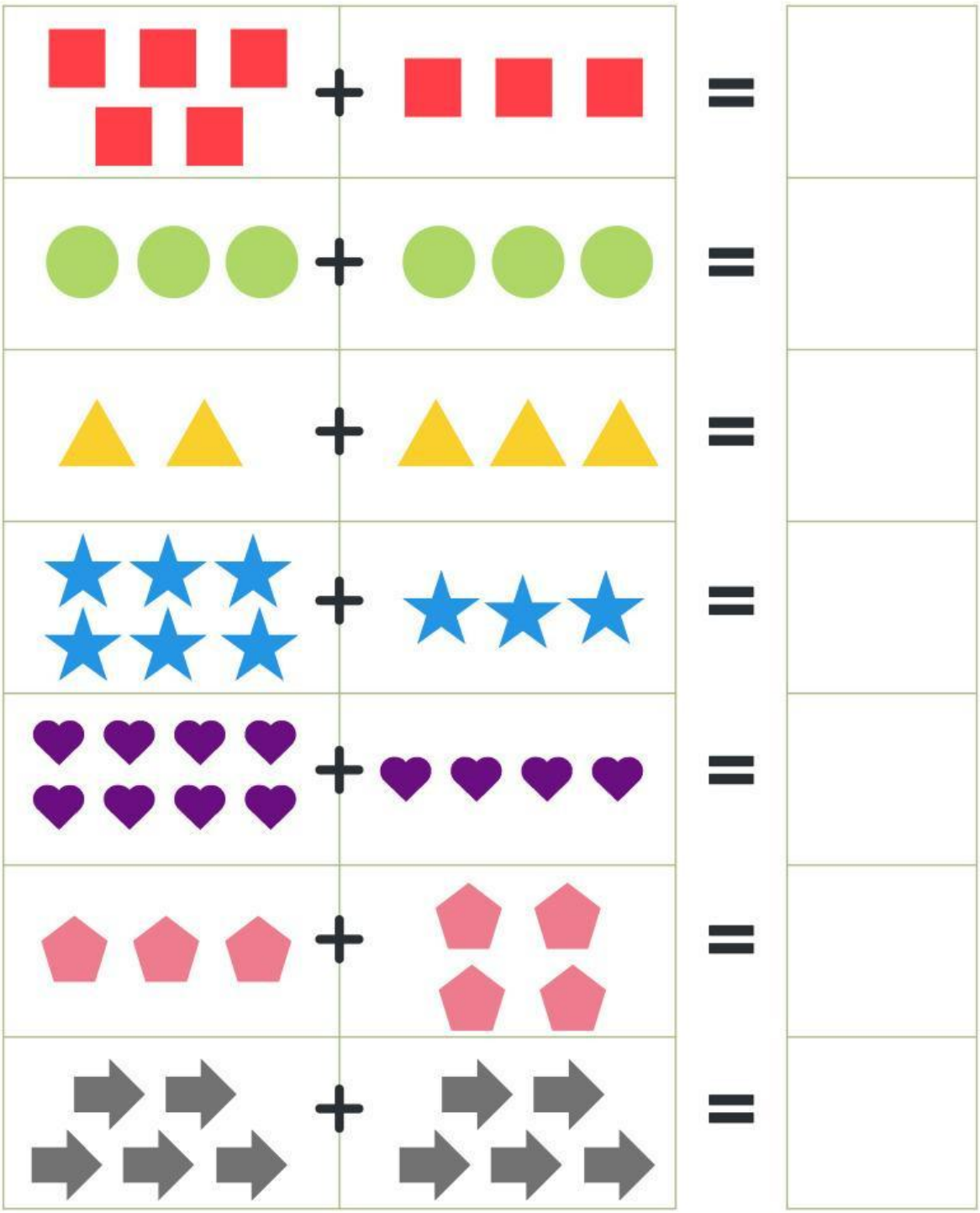

Let's count and add the shapes together! Write the number of shapes in the empty box on the right.

LIVEWORKSHEETS

Simple Addition

Let's count and add the shapes together! Write the number of shapes in the empty box on the right.

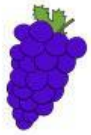	+	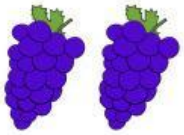	=	
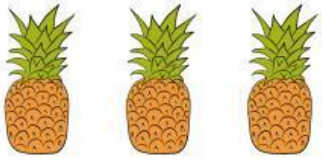	+	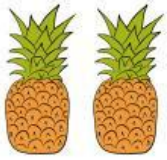	=	
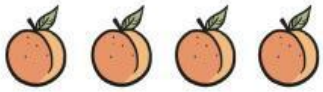	+	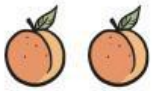	=	
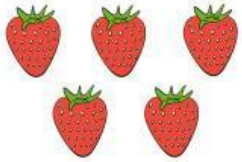	+	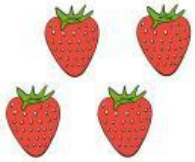	=	
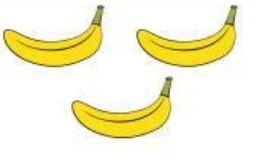	+	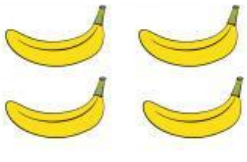	=	
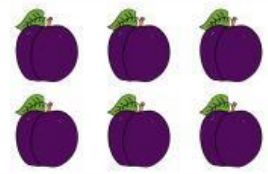	+	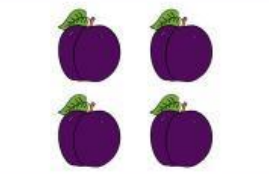	=	
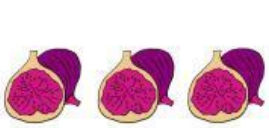	+	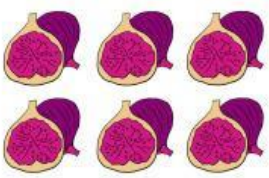	=	

LIVEWORKSHEETS