Name: _____ Class: _____

ADDITION

Draw a line to the total number.

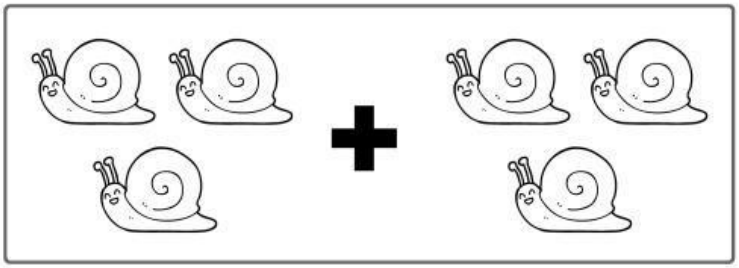

• 5

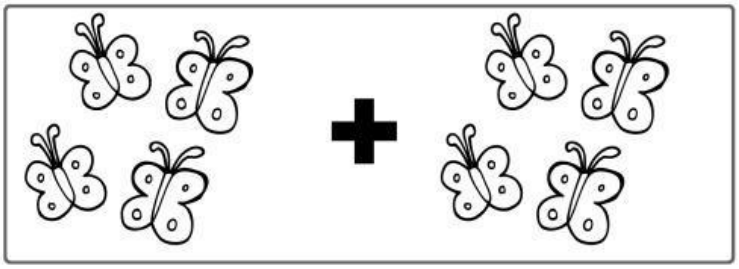

• 6

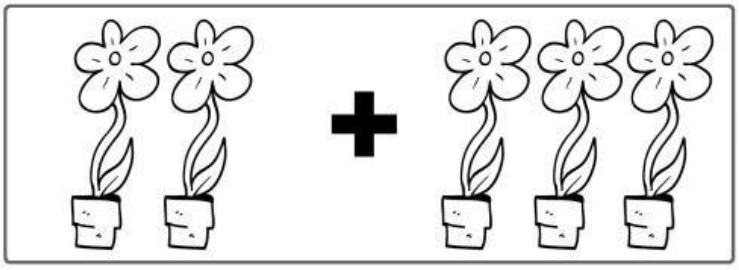

• 8

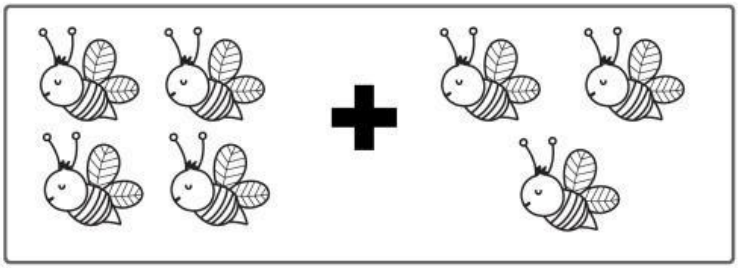

• 3

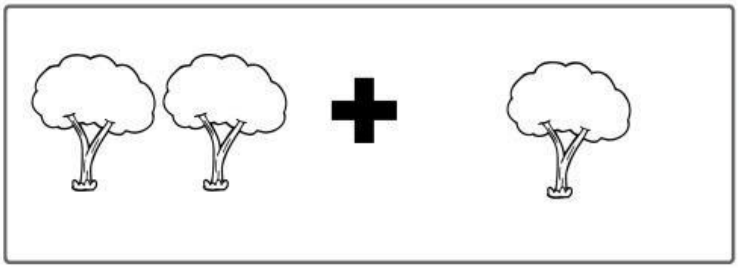

• 7

LIVEWORKSHEETS

Matching Addition

2 + 6	five plus four equals nine
5 + 4	six plus one equals seven
6 + 1	three plus three equals six
3 + 3	two plus six equals eight

LIVEWORKSHEETS