Fill in the table with the correct information it needs:

Shape	Number of straight sides	Number of curved sides	Number of corners
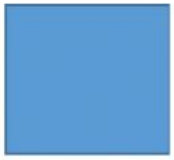			
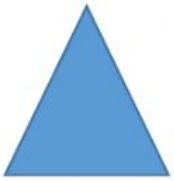			
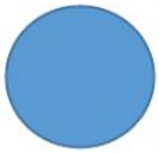			
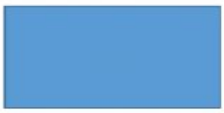			
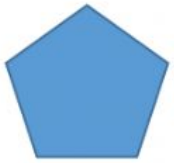			
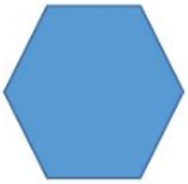			

LIVEWORKSHEETS

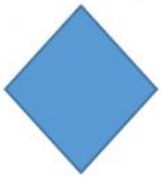			
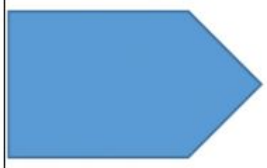			

How many lines of symmetry does these shapes have:

shape	Lines of symmetry.
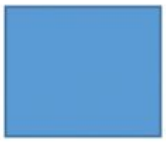	
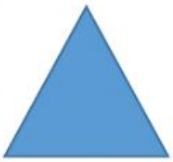	
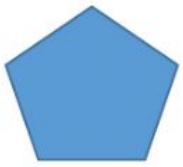	
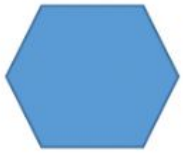	

LIVEWORKSHEETS

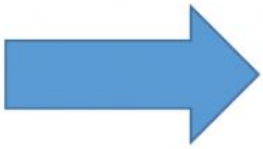	
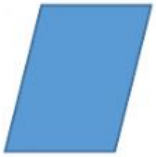	

LIVEWORKSHEETS