CONJUNTOS

FAÇA UM X NO QUADRINHO QUE CORRESPONDE À QUANTIDADE DE OBJETOS EM CADA CONJUNTO.

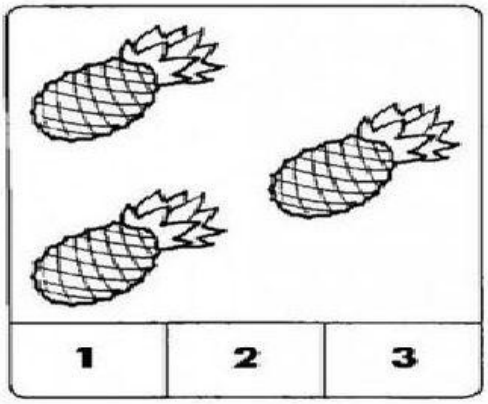

1	2	3

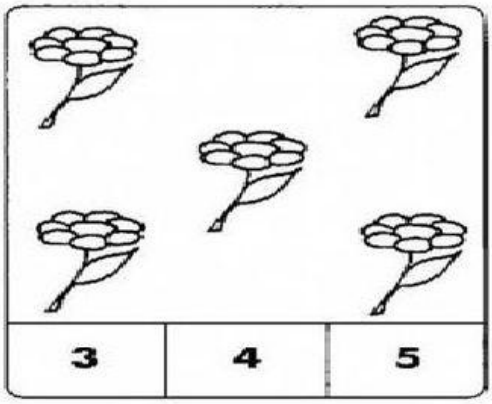

3	4	5

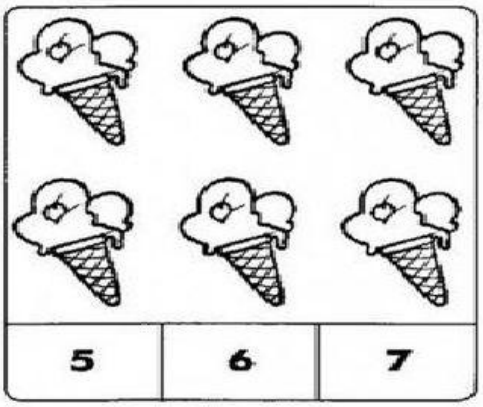

5	6	7

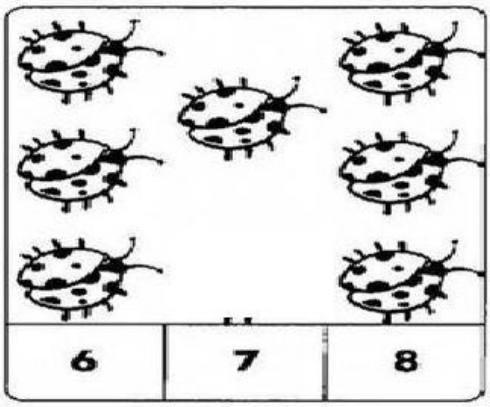

6	7	8

LIVEWORKSHEETS