Belajar Menulis Angka

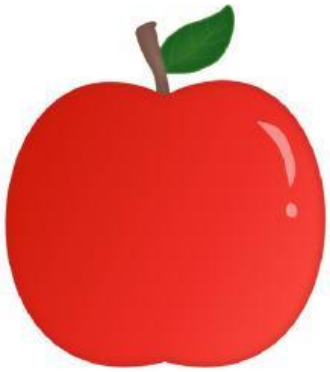

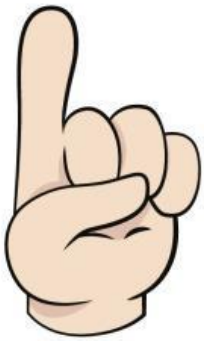

Ayo tebalkan angka dibawah ini dan mulai belajar menulisnya tanpa garis bantu!

Satu

1

0 + 1 = 1

LIVEWORKSHEETS

Belajar Menulis Angka

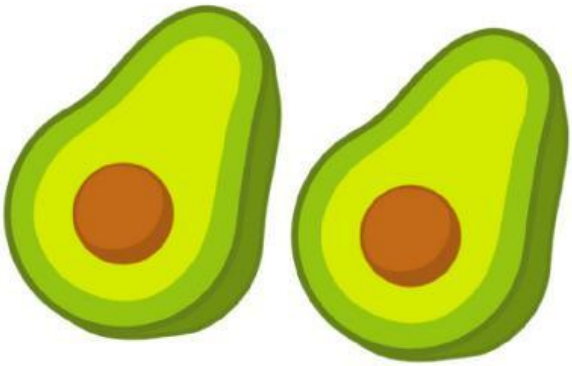

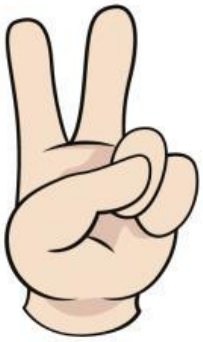

Ayo tebalkan angka dibawah ini dan mulai belajar menulisnya tanpa garis bantu!

Dua

2

1 + 1 = 2

LIVEWORKSHEETS

Belajar Menulis Angka

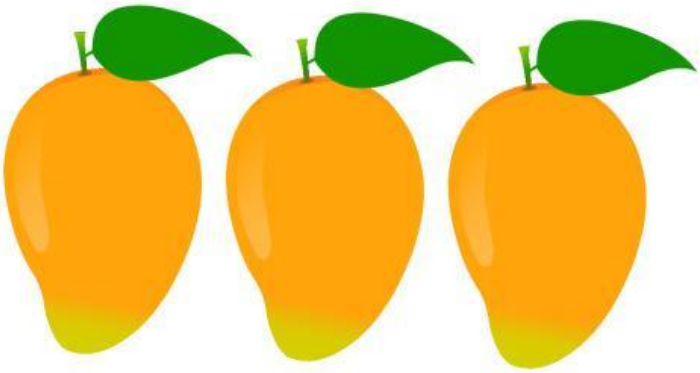

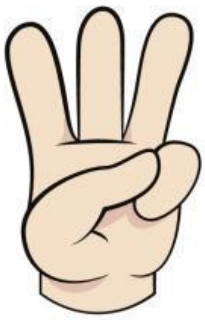

Ayo tebalkan angka dibawah ini dan mulai belajar menulisnya tanpa garis bantu!

Tiga

3

1 + 2 = 3

LIVEWORKSHEETS

Belajar Menulis Angka

Ayo tebalkan angka dibawah ini dan mulai belajar menulisnya tanpa garis bantu!

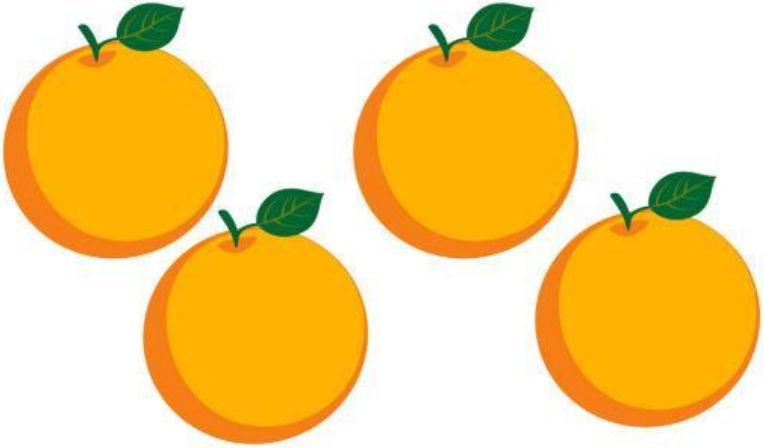

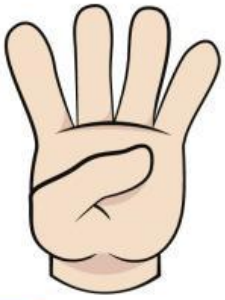

Empat

4

1 + 3 = 4

LIVEWORKSHEETS

Belajar Menulis Angka

Ayo tebalkan angka dibawah ini dan mulai belajar menulisnya tanpa garis bantu!

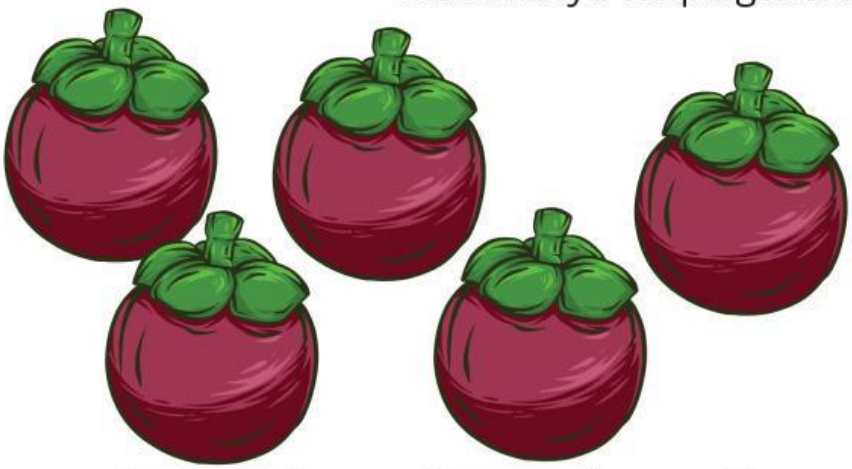

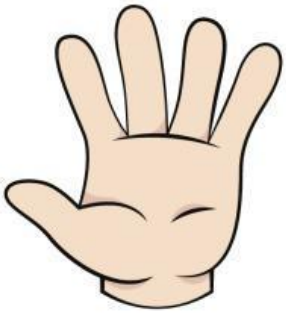

Lima

5

1 + 4 = 5

LIVEWORKSHEETS

Belajar Menulis Angka

Ayo tebalkan angka dibawah ini dan mulai belajar menulisnya tanpa garis bantu!

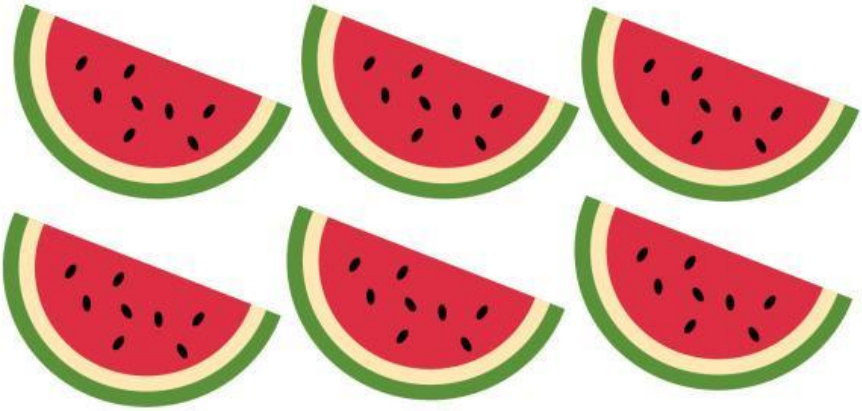

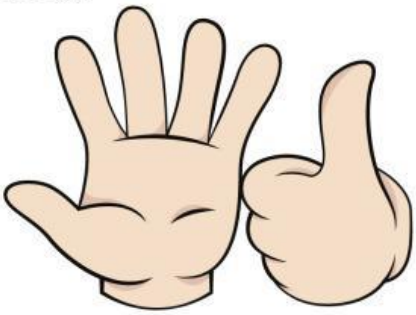

Enam

6

1 + 5 = 6

LIVEWORKSHEETS

Belajar Menulis Angka

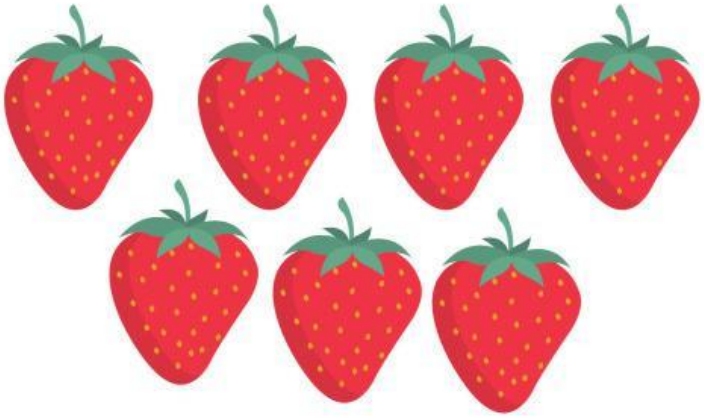

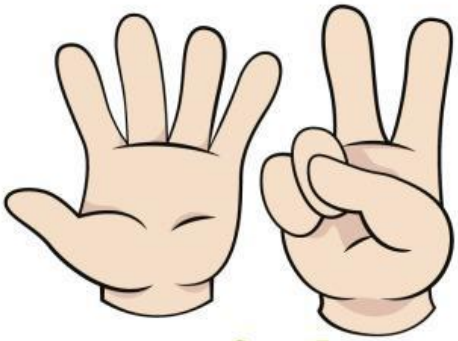

Ayo tebalkan angka dibawah ini dan mulai belajar menulisnya tanpa garis bantu!

Tujuh

7

1 + 6 = 7

LIVEWORKSHEETS

Belajar Menulis Angka

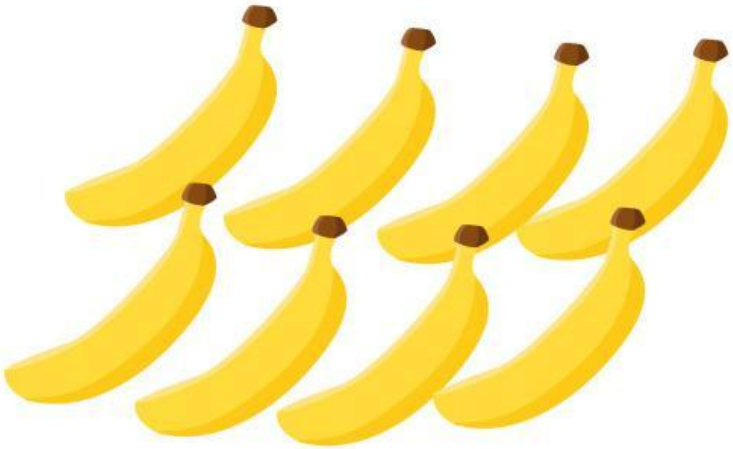

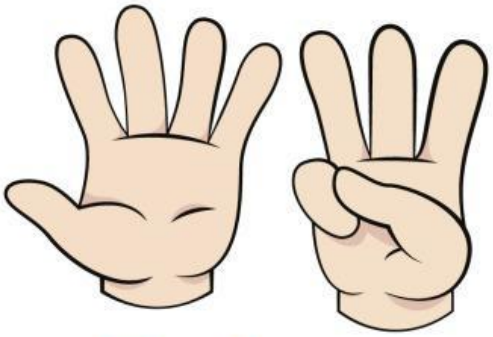

Ayo tebalkan angka dibawah ini dan mulai belajar menulisnya tanpa garis bantu!

Delapan

8 8 8 8

8 8

1 + 7 = 8

LIVEWORKSHEETS

Belajar Menulis Angka

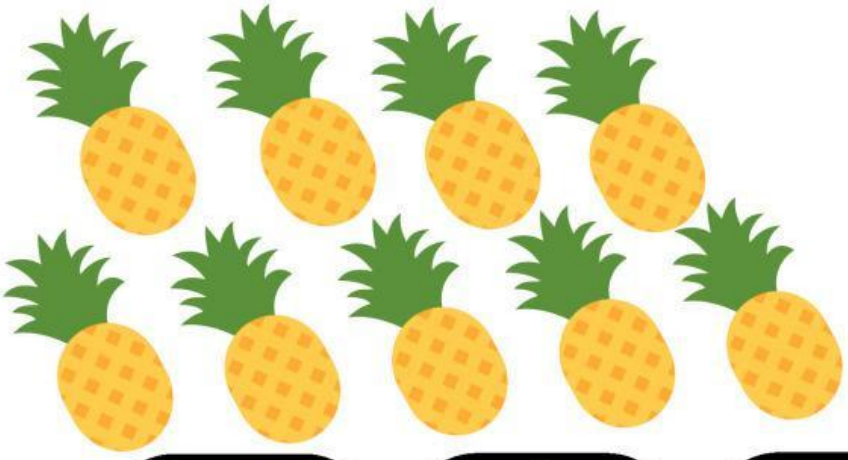

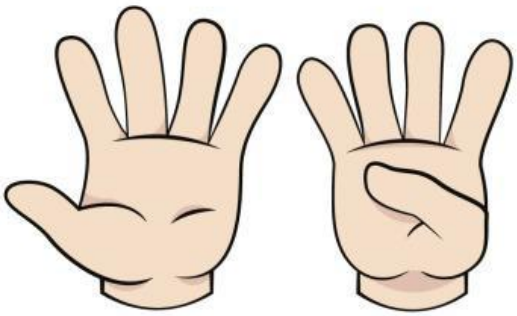

Ayo tebalkan angka dibawah ini dan mulai belajar menulisnya tanpa garis bantu!

Sembilan

9

1 + 8 = 9

LIVEWORKSHEETS

Belajar Menulis Angka

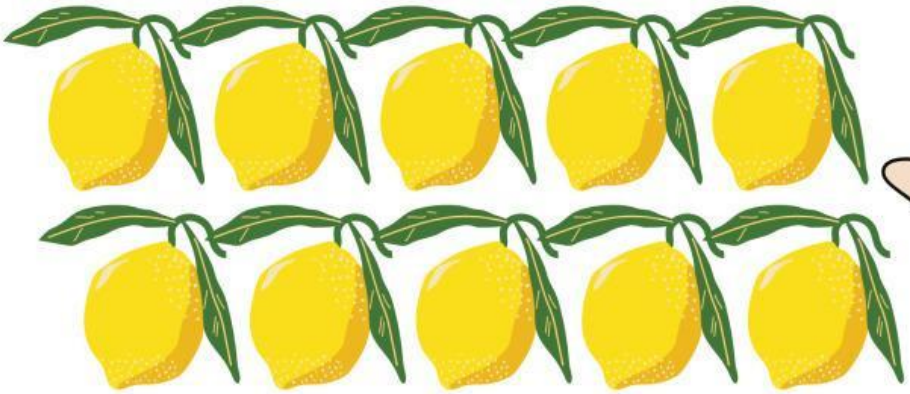

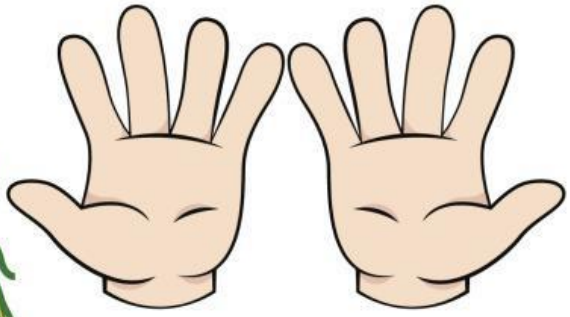

Ayo tebalkan angka dibawah ini dan mulai belajar menulisnya tanpa garis bantu!

Sepuluh

10 10 10 10

10 10

1 + 9 = 10

LIVEWORKSHEETS

Mari Berhitung

Tulislah angka yang benar dari penjumlahan berikut!

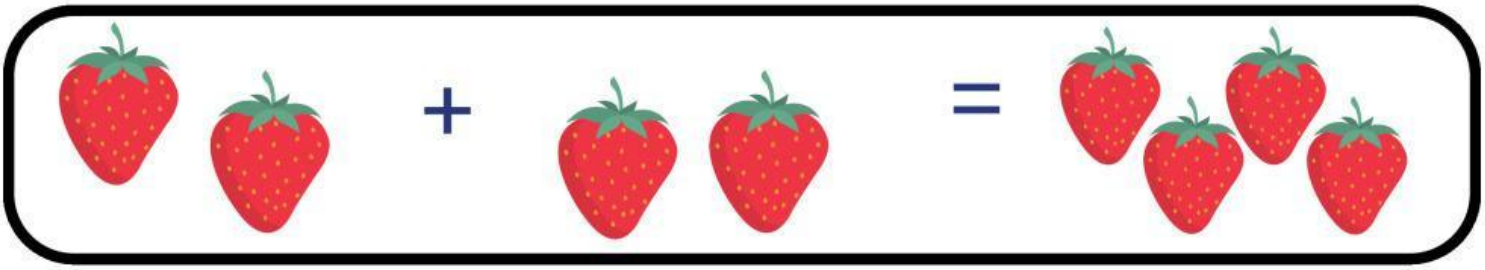

○ + ○ = ○

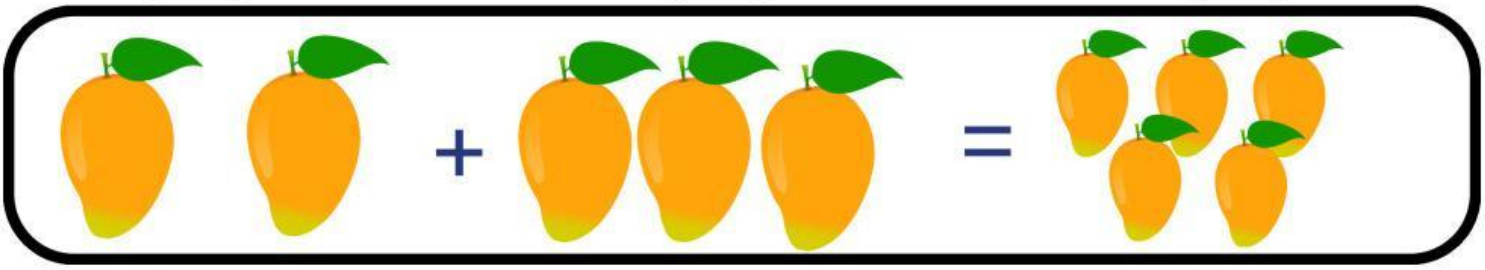

○ + ○ = ○

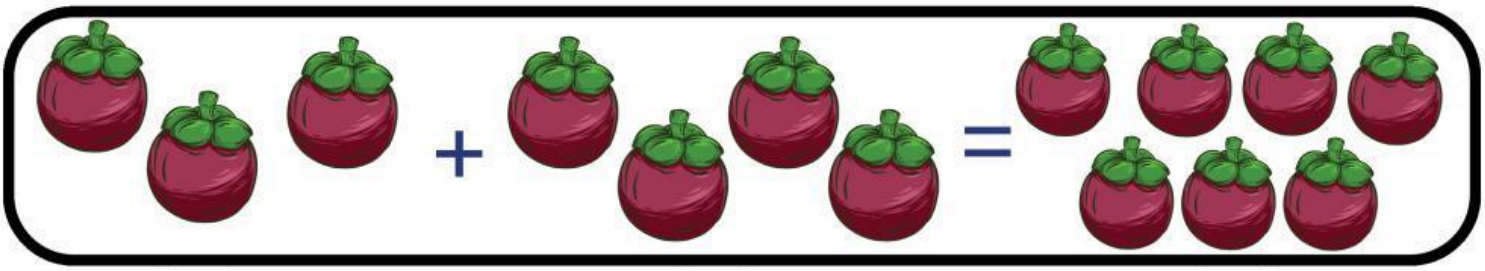

○ + ○ = ○

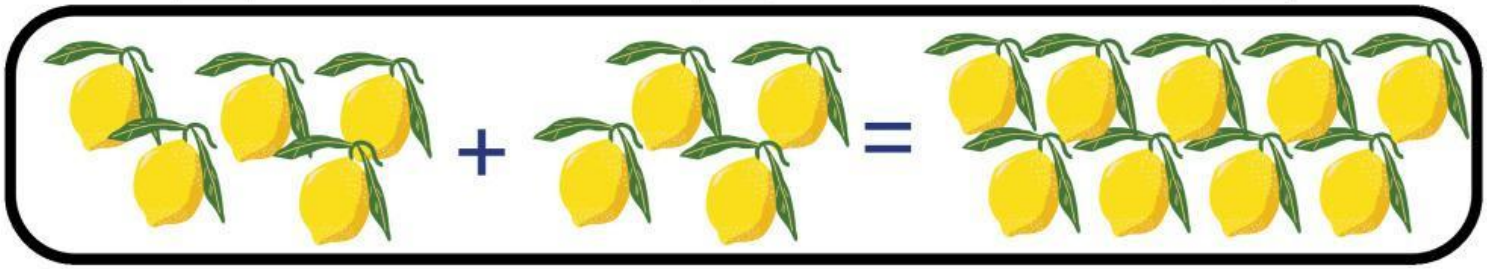

○ + ○ = ○

LIVEWORKSHEETS

Mari Berhitung

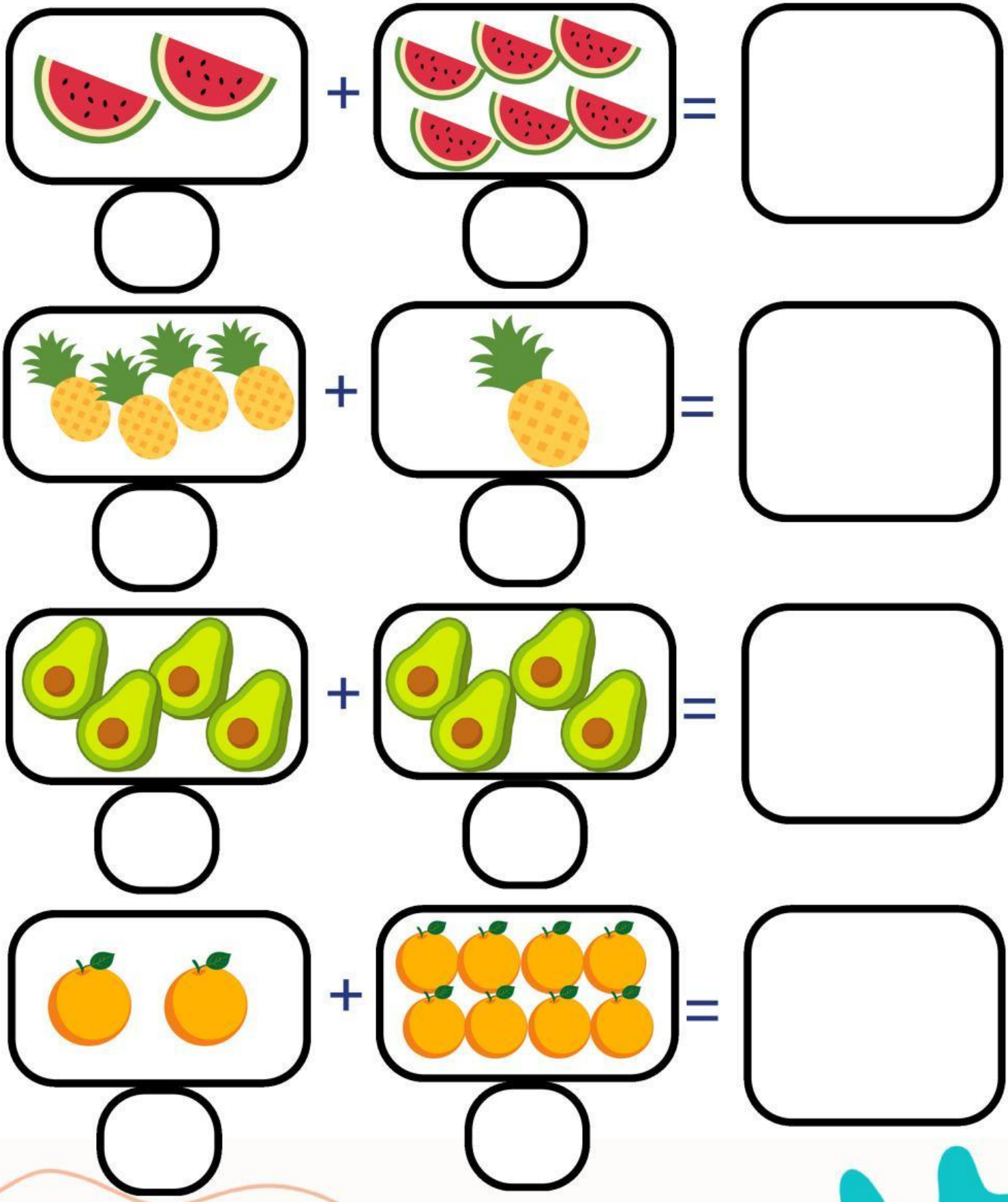

Tulislah angka yang benar dari penjumlahan berikut!

LIVEWORKSHEETS

Mari Berhitung

Tulislah angka yang benar dari pengurangan berikut!

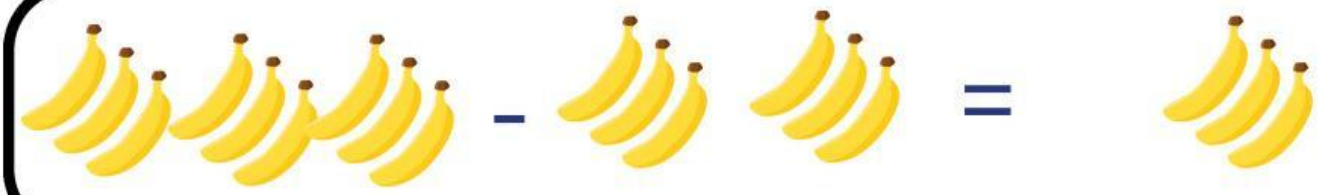

_ - _ = _

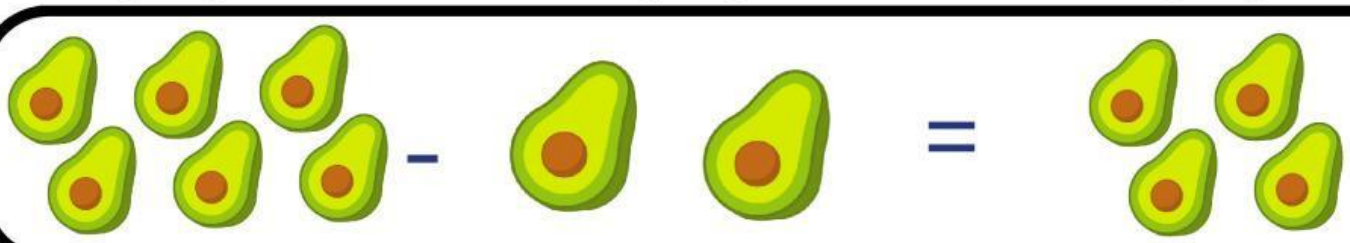

_ - _ = _

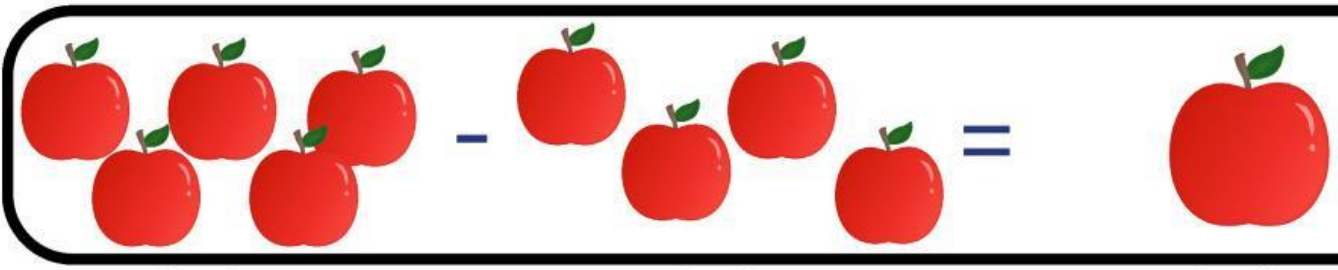

_ - _ = _

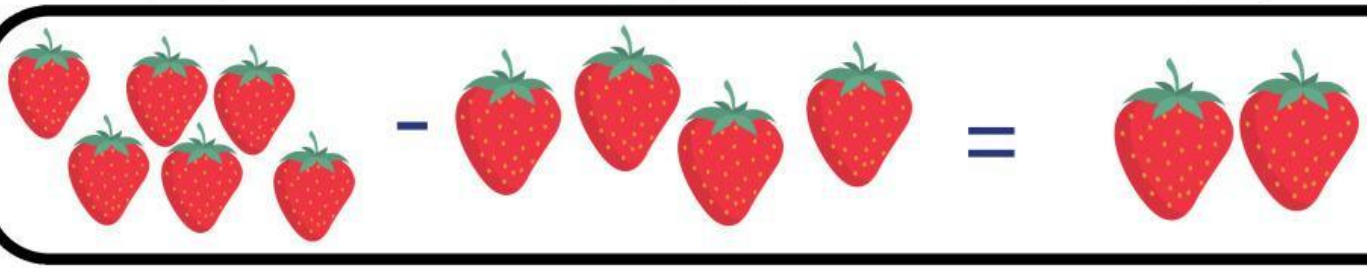

_ - _ = _

LIVEWORKSHEETS

Mari Berhitung

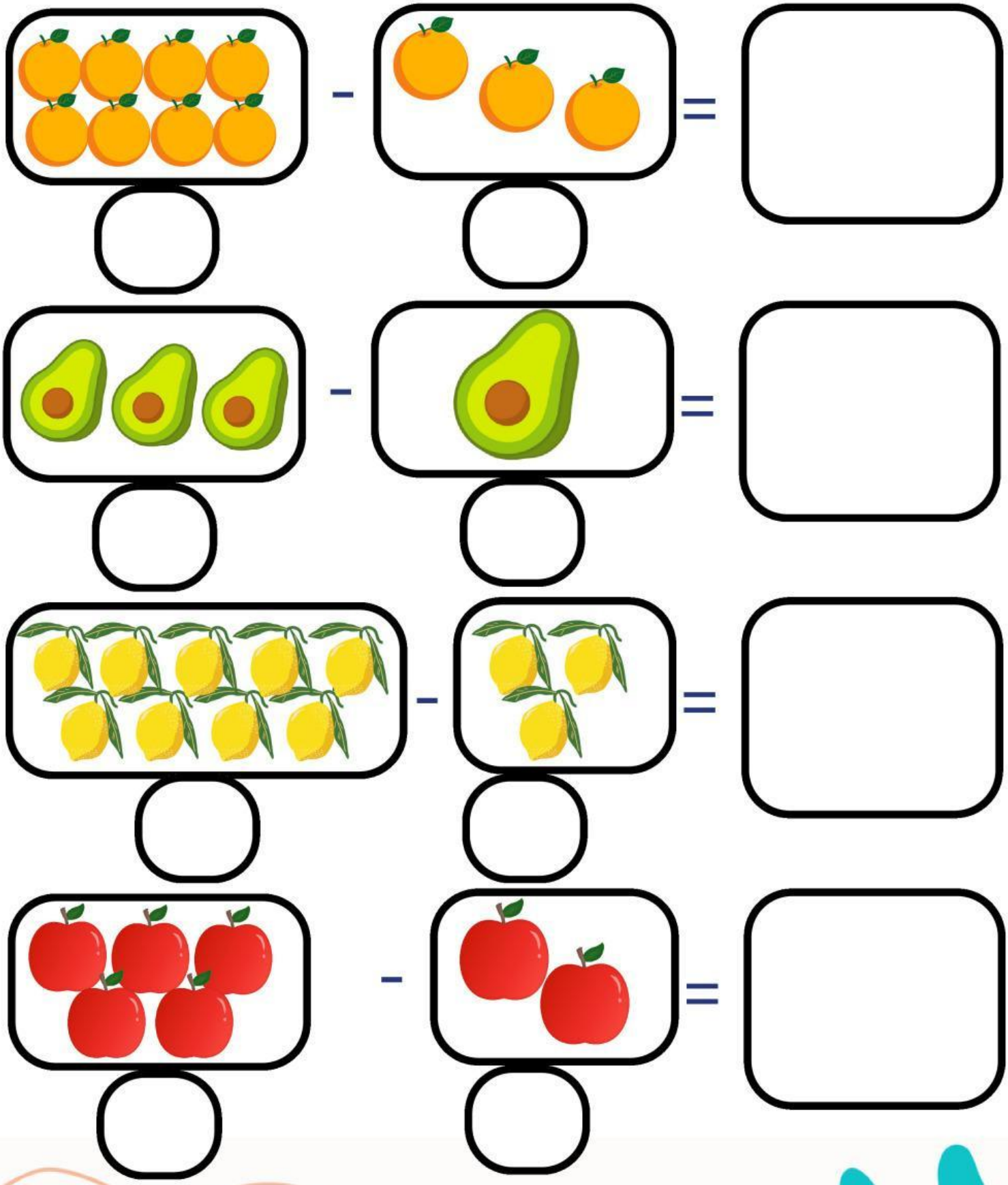

Tulislah angka yang benar dari pengurangan berikut!

LIVEWORKSHEETS

Mari Berhitung

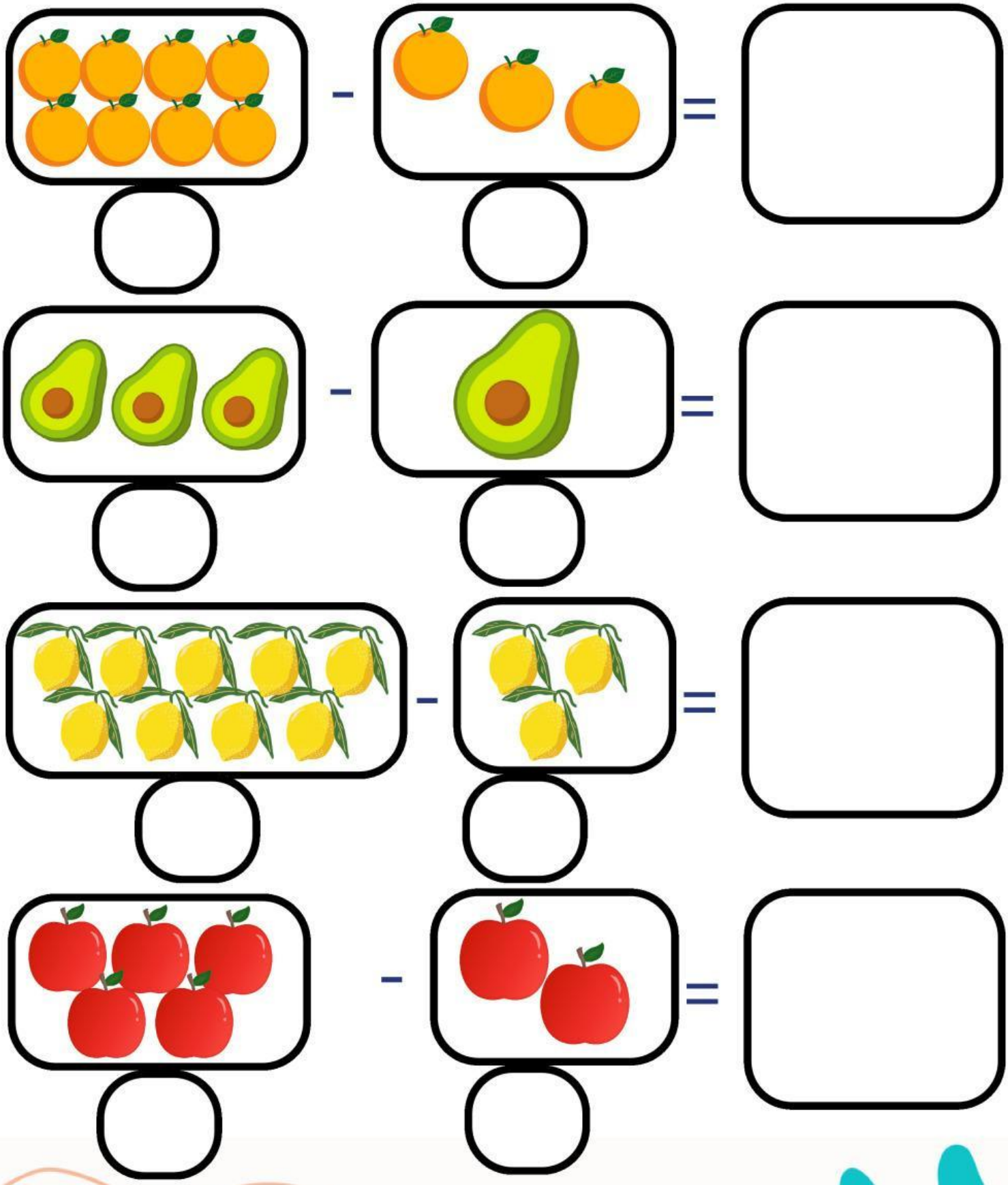

Tulislah angka yang benar dari pengurangan berikut!

LIVEWORKSHEETS