Nama Anggota Kelompok : Kelas : _____

• _____. • _____. • _____

• _____. • _____. • _____

JENIS-JENIS GARIS

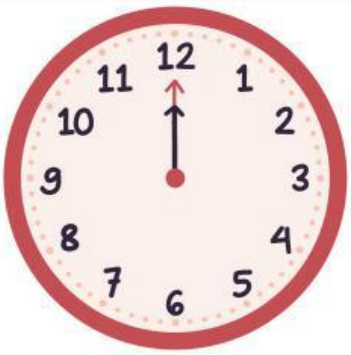

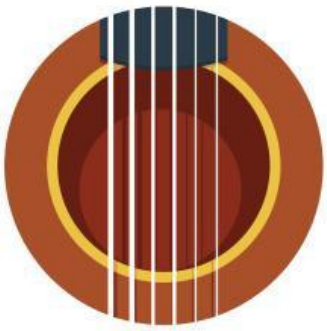

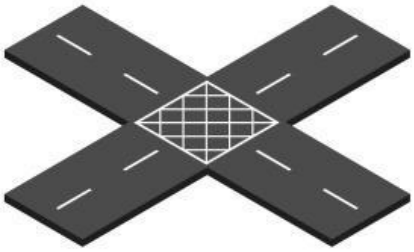

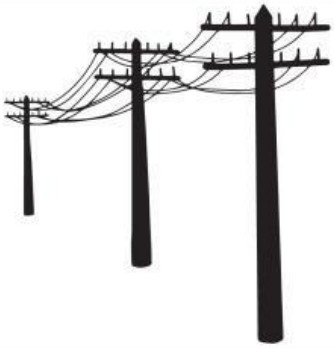

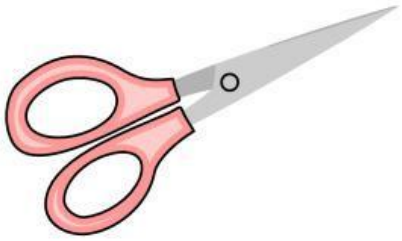

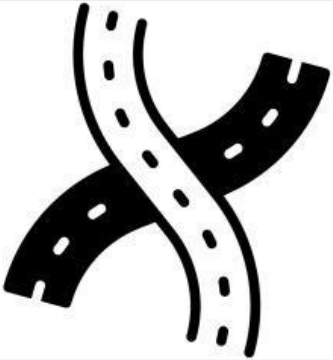

Tuliskan gambar mana yang menunjukan garis sejajar, garis yang berpotongan, garis tegak lurus dan garis yang berimpit

_____

_____

_____

_____

_____

_____

LIVEWORKSHEETS

Jenis Sudut

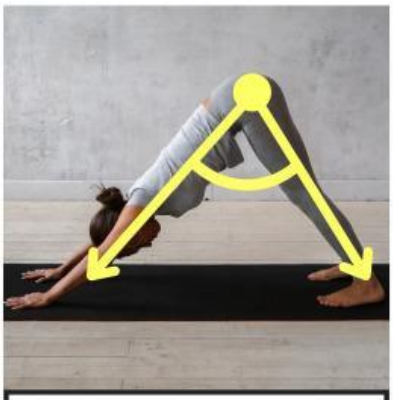

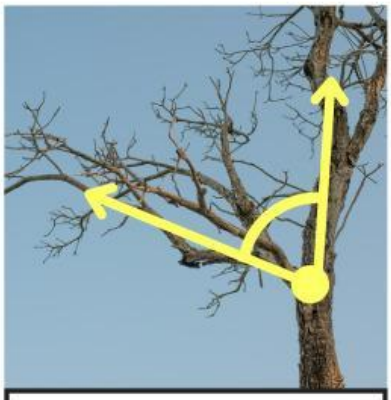

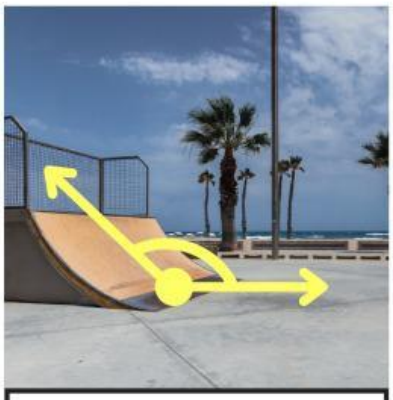

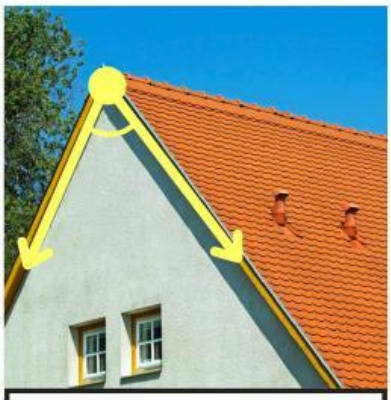

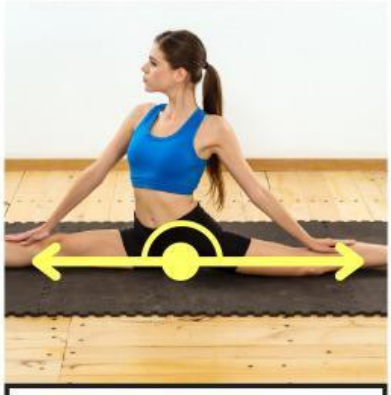

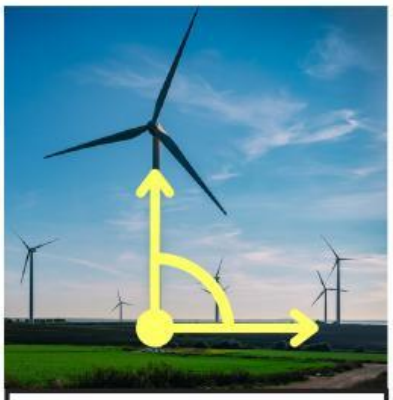

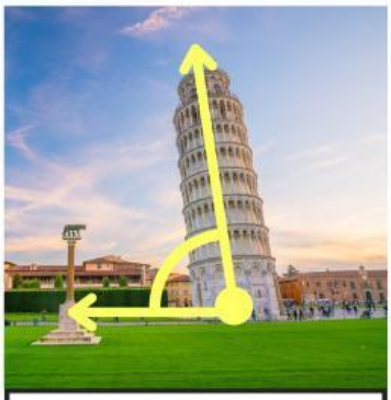

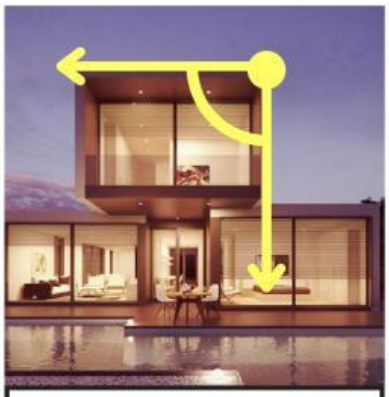

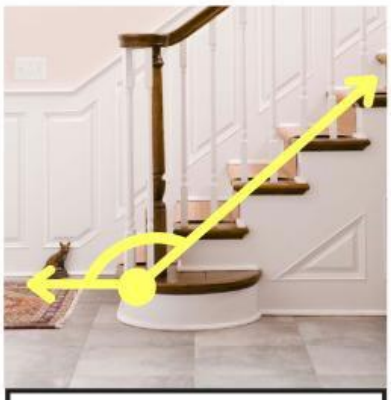

Tulis adapah gambar yang ditunjukan sudut lancip, sudut tumpul , sudut siku-siku atau sudut lurus

LIVEWORKSHEETS

1.

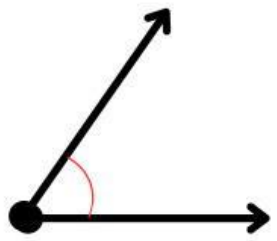

2.

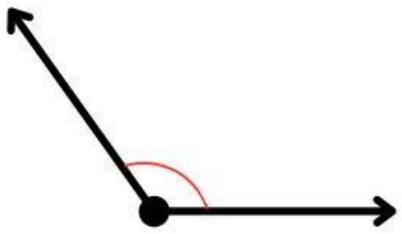

3.

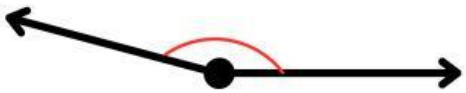

4.

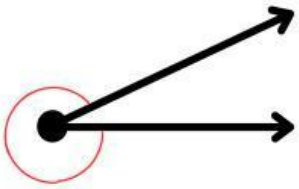

5.

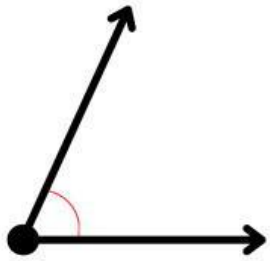

6.

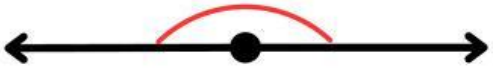

7.

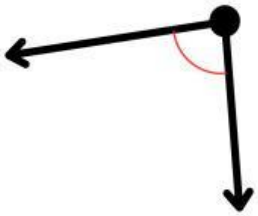

8.

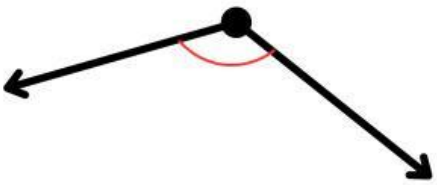

LIVEWORKSHEETS