Name: Click or tap here to enter text.

Calculating Area Worksheet

Directions: Calculate the area of each rectangle then type your answer in each box.
Remember, Area = L (length) X W (width)

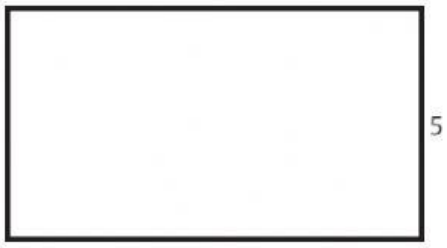

1)

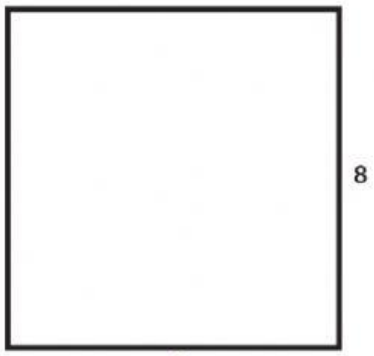

Area = ____ sq. units

2)

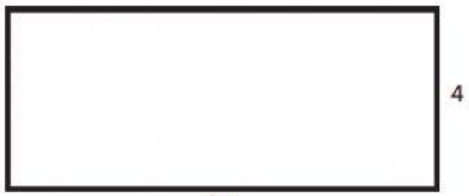

Area = ____ sq. units

3)

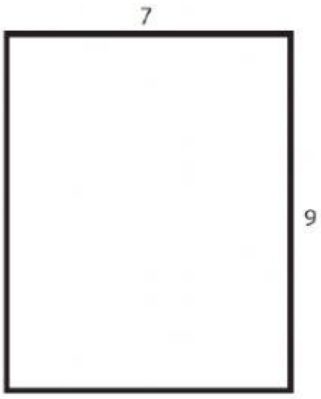

Area = ____ sq. units

4) Area = ____ sq. units

LIVEWORKSHEETS

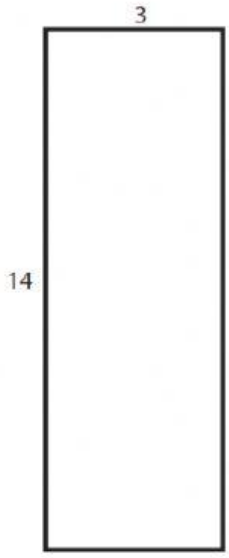

5)

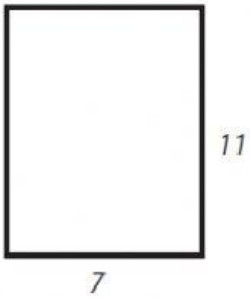

Area = _____ sq. units

6) Area = _____ sq. units

LIVEWORKSHEETS