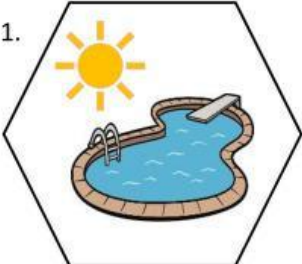



## AIR DALAM KEHIDUPAN (BAHAGIAN AIR)

Nama	
Kelas	

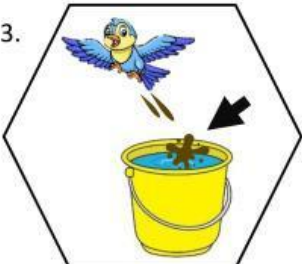
Soalan 1: Pilih jawapan yang betul bagi bahagian air berikut.

1.  →


---

2.  →


---

3.  →

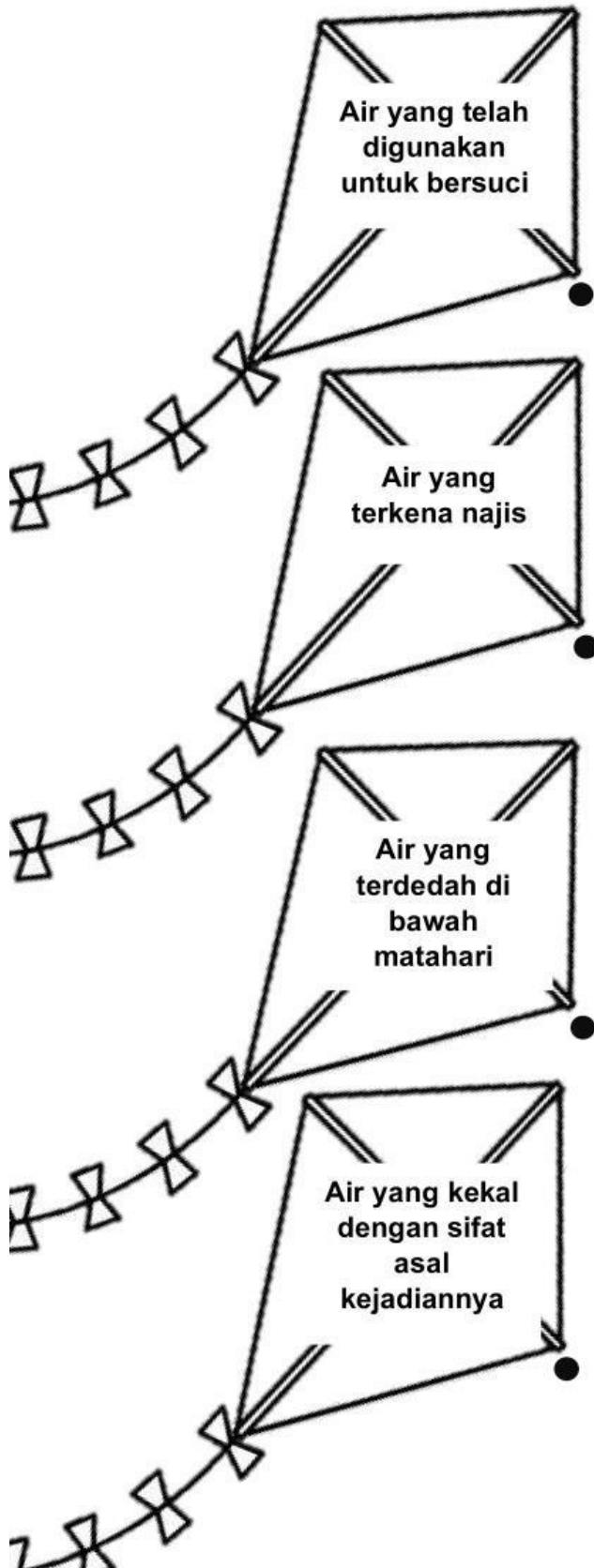
---

4.  →

Soalan 2: Pilih tiga jenis air mutlak dan isi tempat kosong.



Soalan 3: Padankan pengertian bahagian air berikut



Air Mutlak

Air Musyammas

Air Musta'mal

Air Mutanajjis

8

