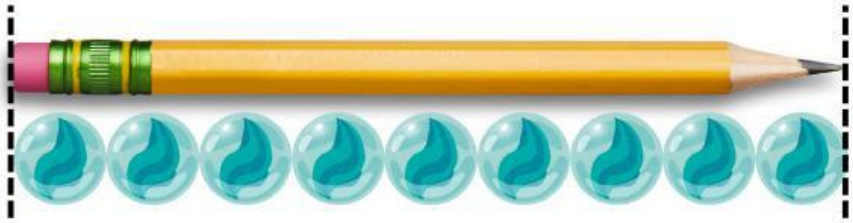

Task: Calculate the non-standard unit for the lenght of the object.

1.

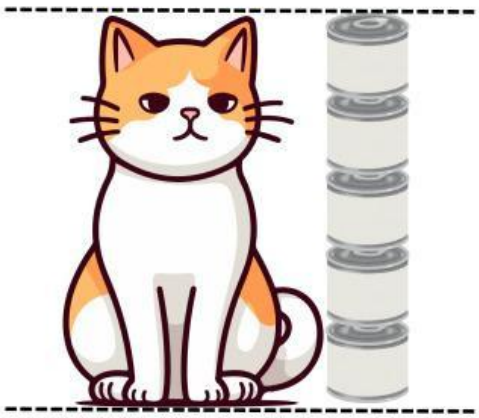

The pencil is_____ marbles long.

2.

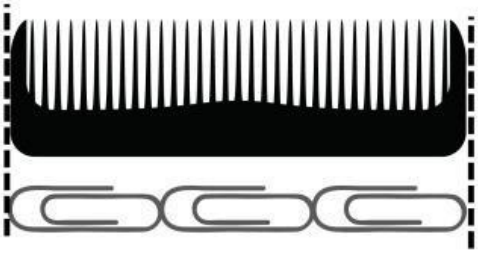

The cat is_____ tins tall.

3.

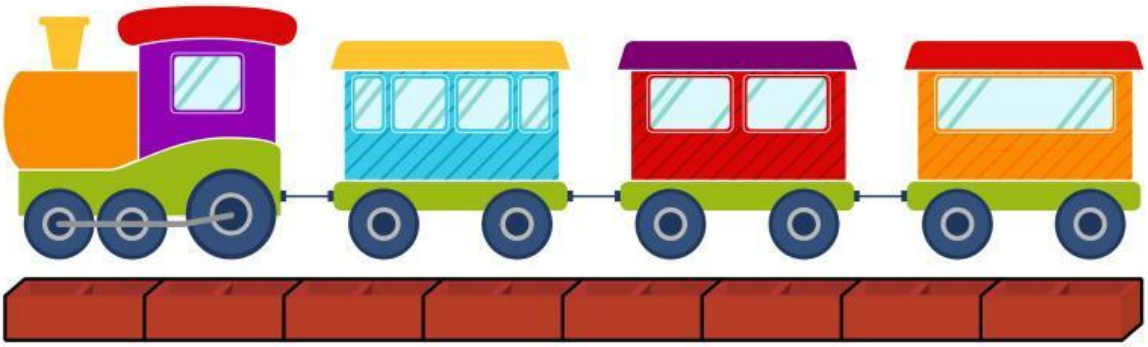

The comb is _____ paper clips long.

4. The train is_____ bricks long.

LIVEWORKSHEETS

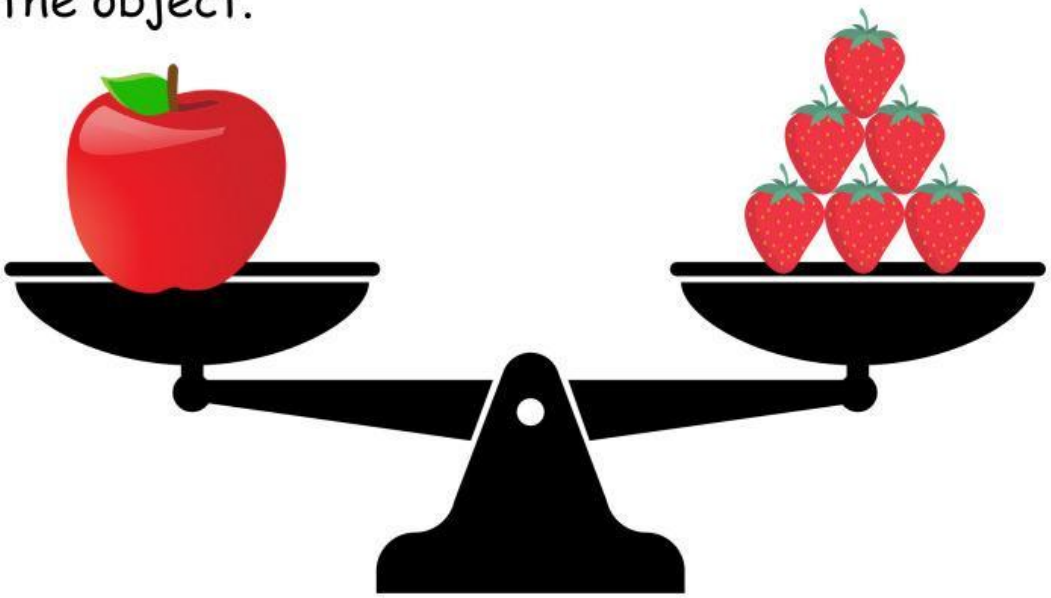

Task: Calculate the non-standard unit for the mass of the object.

5.

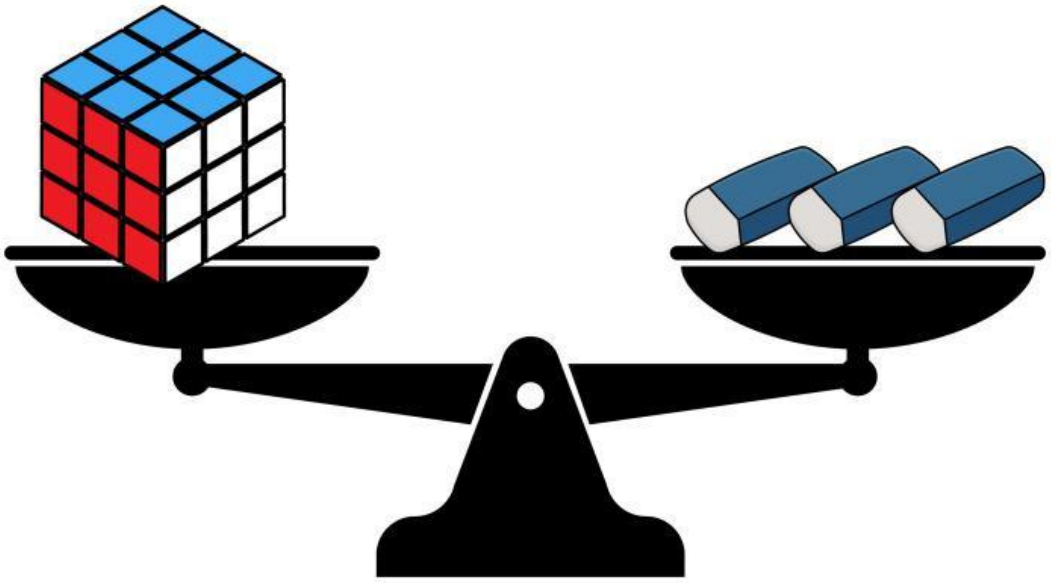

An apple is equal to _____ strawberries.

6. The mass of one rubix cube is equal to _____ erasers.

LIVEWORKSHEETS

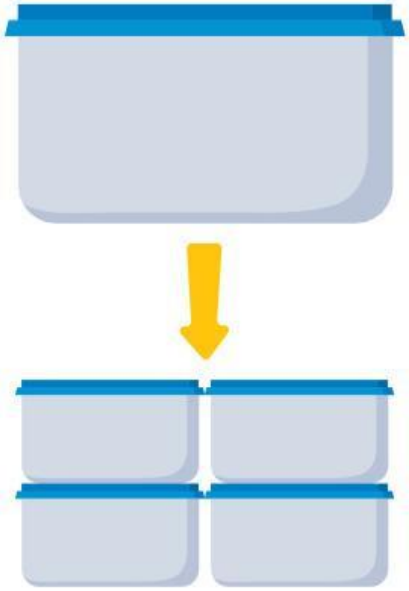

Task: Calculate the non-standard unit for the volume of the object.

7.

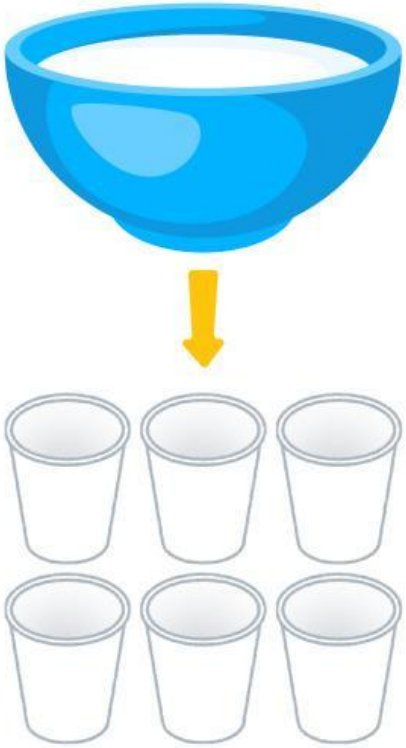

The volume of a big container is equal to _____ small container.

8. The volume of a bowl of milk is equal to _____ small cups.

LIVEWORKSHEETS