Conta e scrivi

- Conta gli elementi di ogni riquadro e scrivi il loro numero.

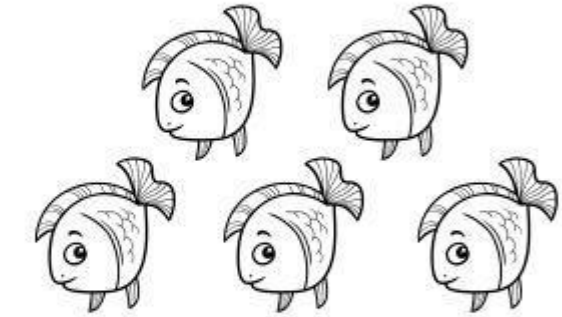

.....

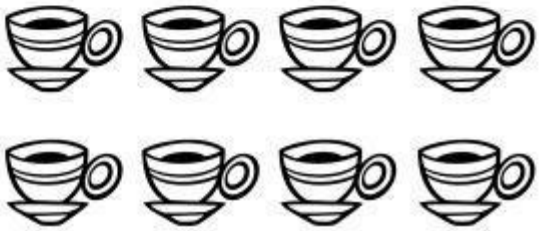

.....

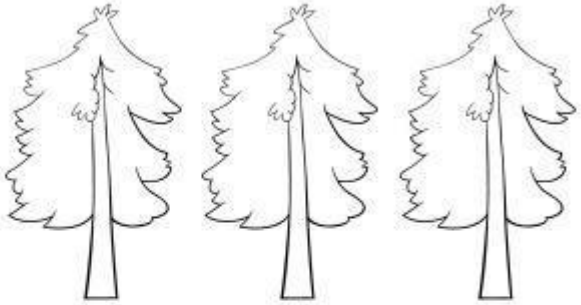

.....

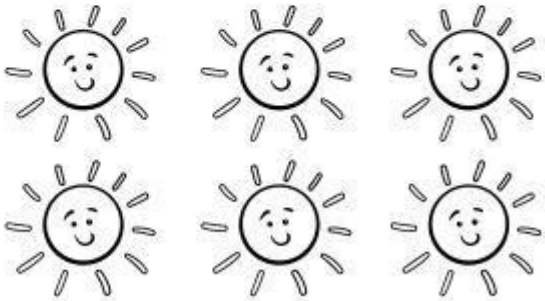

.....

© Pianetabambini.it
LIVEWORKSHEETS