PROFESORA: AILY MELISSA GUTARRA BONIFAZ

# MISCELANIA DE GEOMETRÍA

## COLOCA LOS NOMBRES A LOS ELEMENTOS DE LA GEOMETRÍA

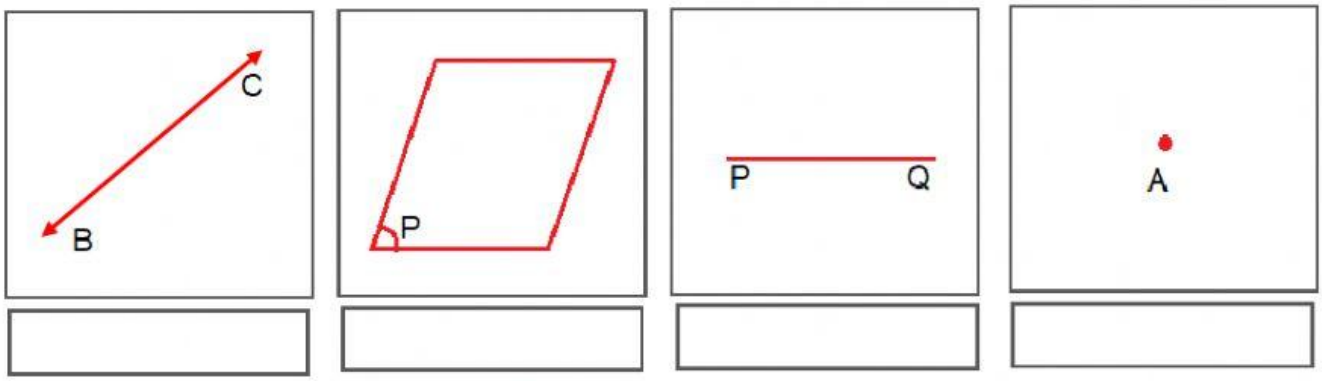


## ESCRIBE LOS NOMBRES DE LOS POLÍGONOS REGULARES

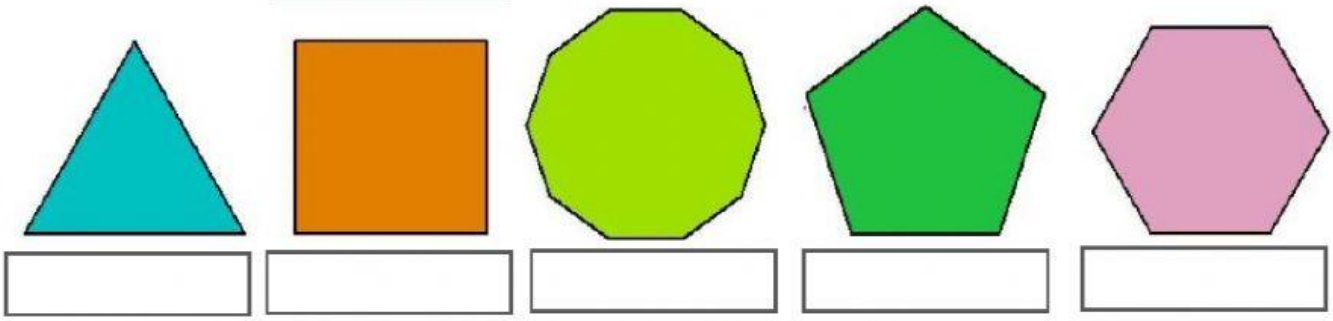

## MENCIONA CUALES SON POLIGONOS IRREGULARES (SI o NO)

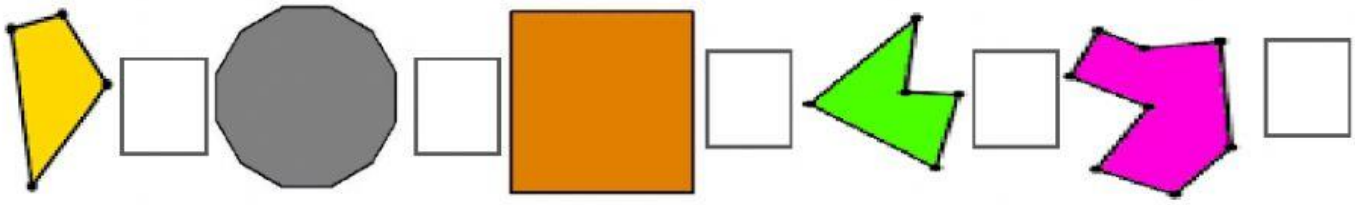

## RELACIONA CON SU PERÍMETRO

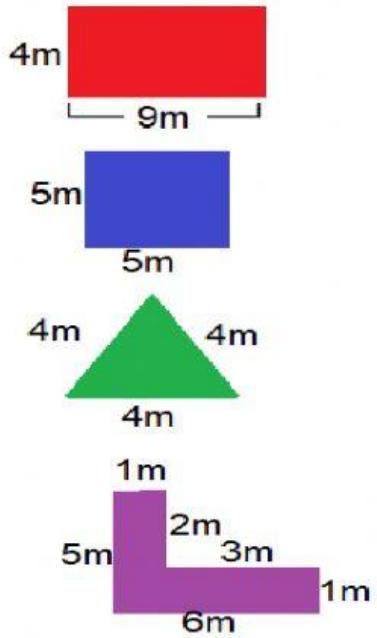


18m

16m

20m

26m

LIVEWORKSHEETS