Nama : Tanggal :

AYO BERHITUNG

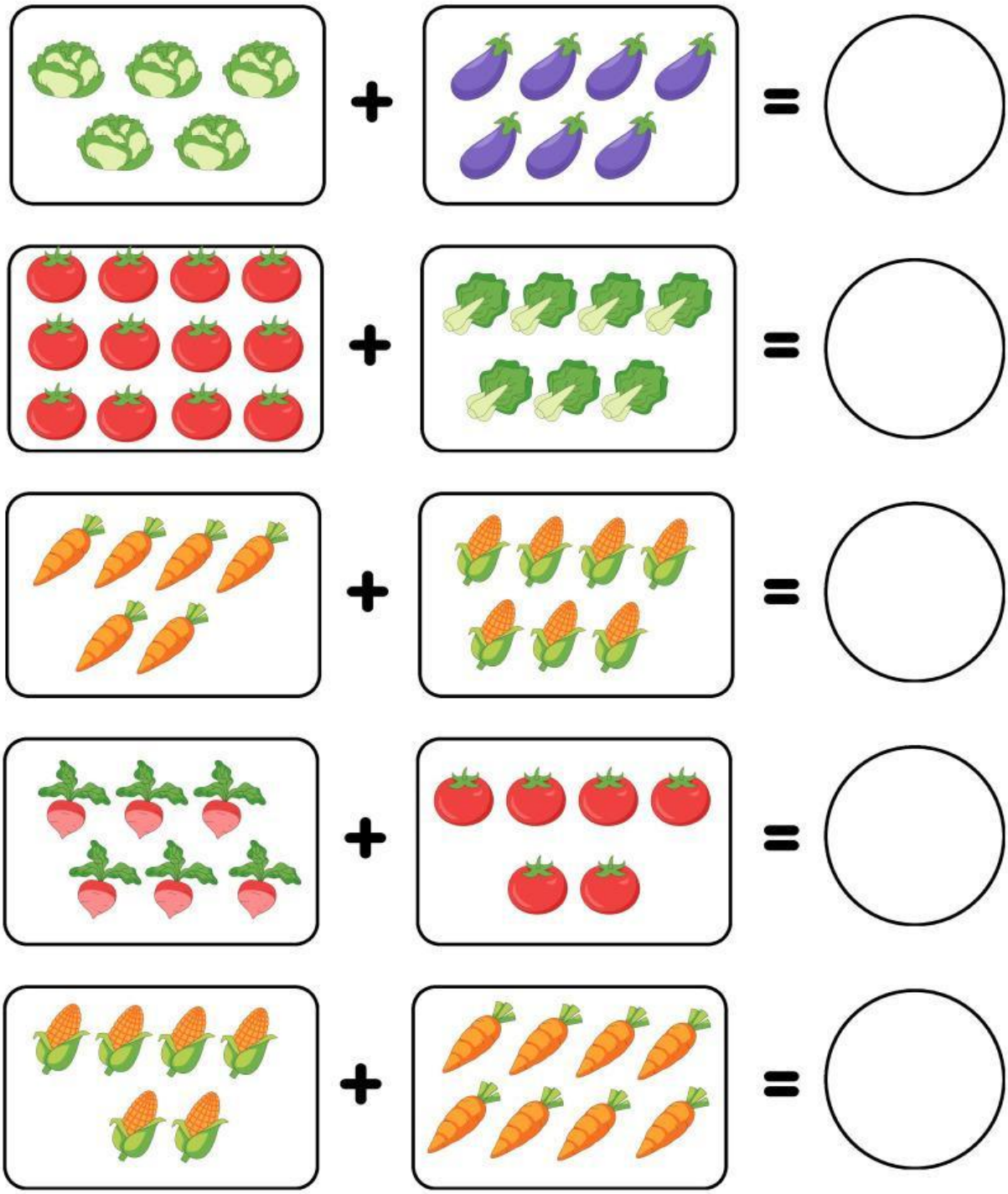

Hitunglah hasil dari operasi penjumlahan dibawah ini dengan benar!

LIVEWORKSHEETS

AYO BERHITUNG

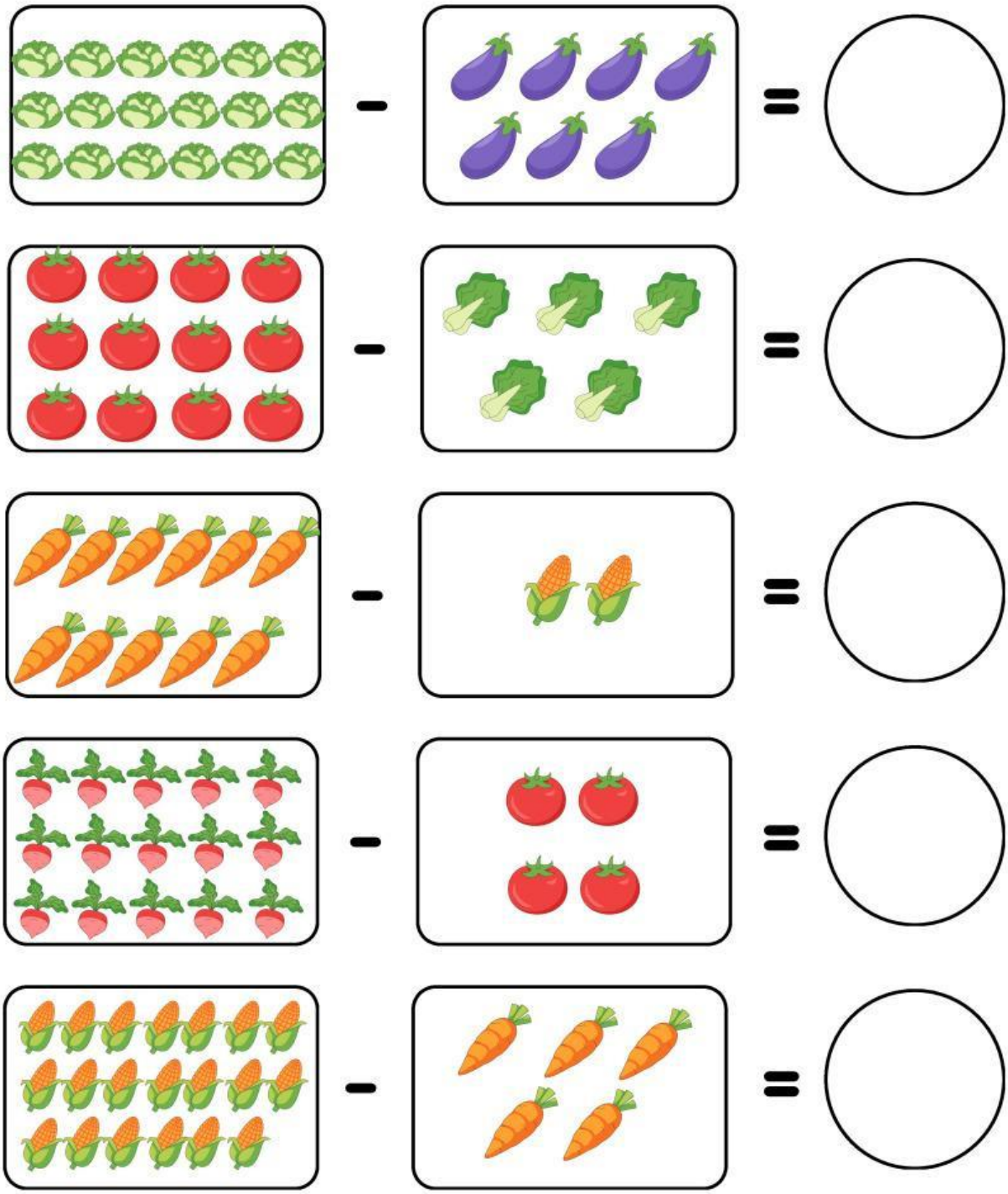

Hitunglah hasil dari operasi pegurangan dibawah ini dengan benar!

LIVEWORKSHEETS

AYO BERHITUNG

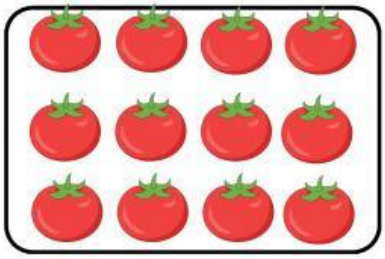

Cocokanlah soal dengan jawaban dengan menghubungkan kolom soal (kanan) dengan kolom jawaban (kiri) denganbenar

9 + 9 =

18 - 5 =

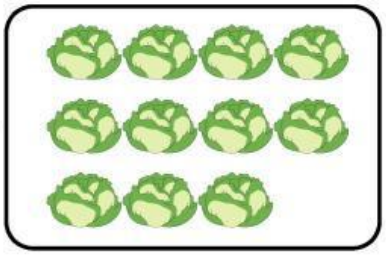

7 - 5 =

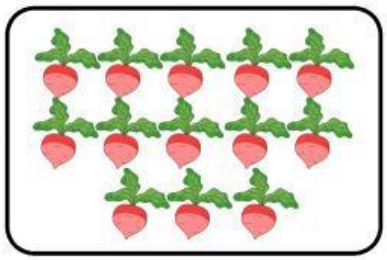

18 - 5 =

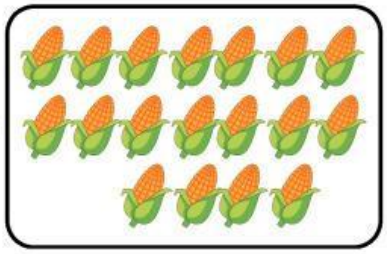

LIVEWORKSHEETS