## Task

Fill in the missing spaces in the table below: -

| Name of substance | Diagram of molecule | Chemical formula | Element or compound? |
|---|---|---|---|
| Water | 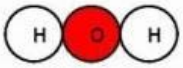  | | |
| Nitrogen | 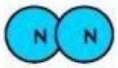  | | |
| Carbon dioxide | 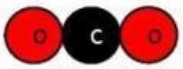  | | |
| Ammonia | 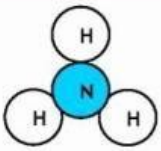  | | |
| Sulfur dioxide | 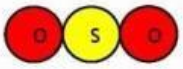  | | |
| Hydrogen | 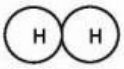  | | |
| Hydrogen chloride | 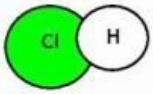  | | |
| Oxygen | 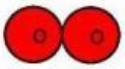  | | |



LIVEWORKSHEETS