Name _____ Date _____

Area & Perimeter of a Rectangle

Directions: Find the area and perimeter of each rectangle.

1.

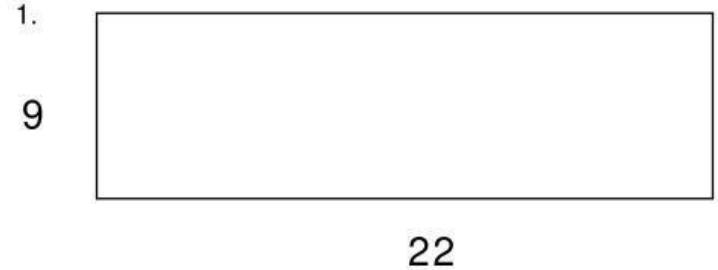

Area =

Perimeter =

2.

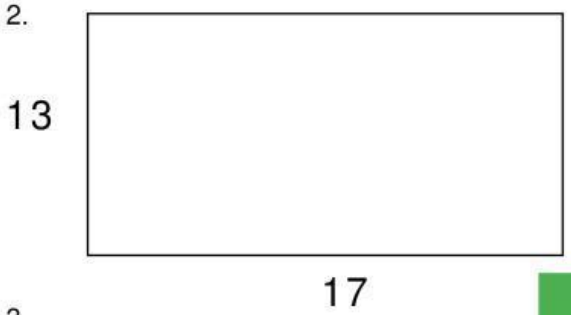

Area =

Perimeter =

3.

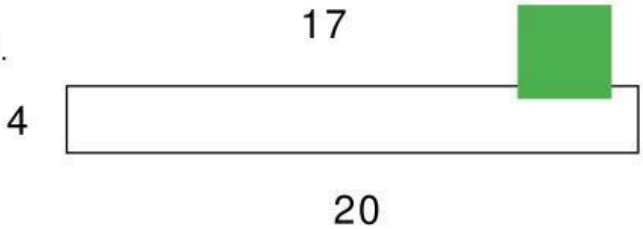

Area =

Perimeter =

4.

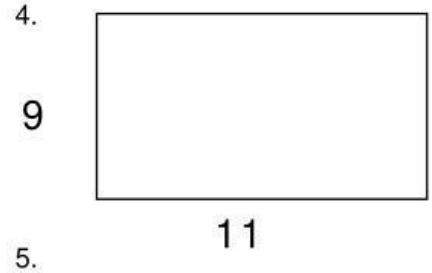

Area =

Perimeter =

5.

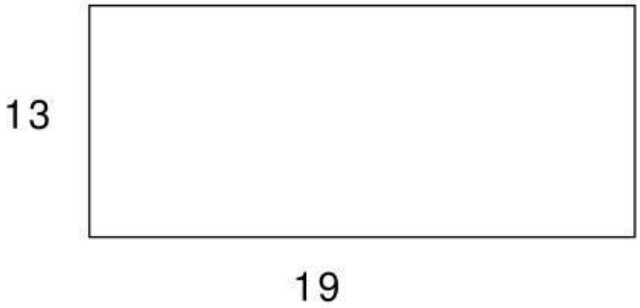

Area =

Perimeter =

© This area and/or perimeter worksheet is from www.teach-nology.com

LIVEWORKSHEETS