Codingal

Where kids love coding

Name: _____

Grade: _____

Look at the Tally graph below. Use the graph to answer the count of each number.

	TALLY	NUMBER
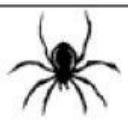 spider	𝍸 𝍸 |	
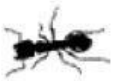 ant	𝍸 𝍸 𝍸 𝍸 ||	
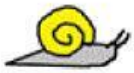 snail	|||	
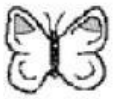 butterfly	𝍸 |	
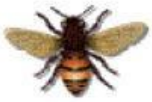 bee	𝍸 |||	

LIVEWORKSHEETS