# Diagnostic Exam
# 5° Grade

## 1.

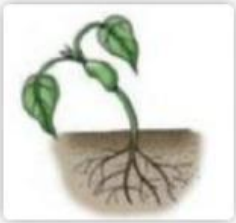

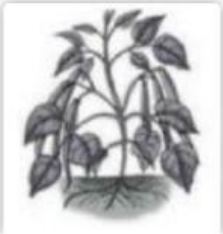

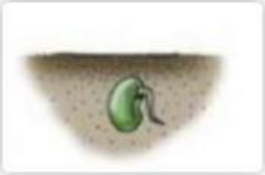

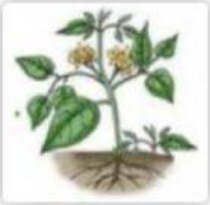

Put the plant's life cycle in order:

| germination | flowering | leaf growth | death |
|---|---|---|---|
| | | | |

## 2.

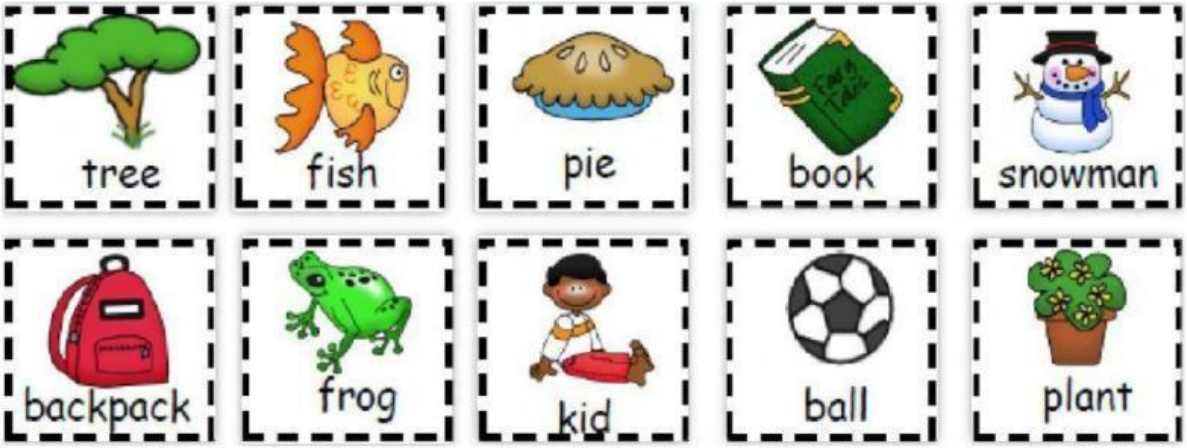

Identify living and non-living things:

| living | non-living |
|---|---|
| | |

LIVEWORKSHEETS

## 3.

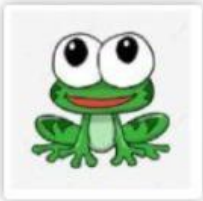

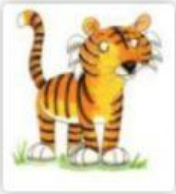

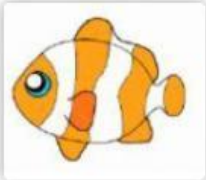

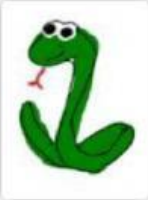

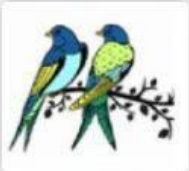

Classify the following vertebrate animals:

| fish | amphibian | reptile | bird | mammal |
|---|---|---|---|---|
| | | | | |

## 4.

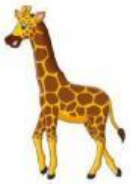

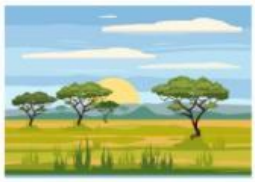

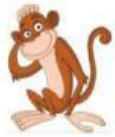

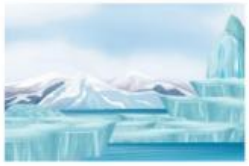

Match the animal to its habitat:

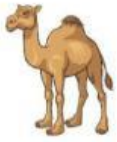
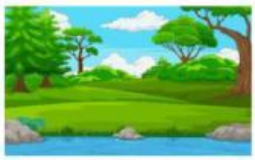
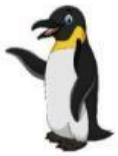
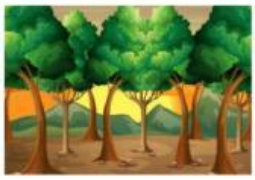
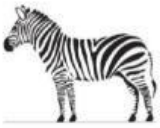
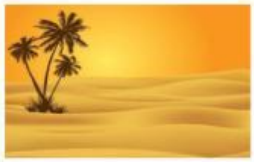

LIVEWORKSHEETS

## 5.

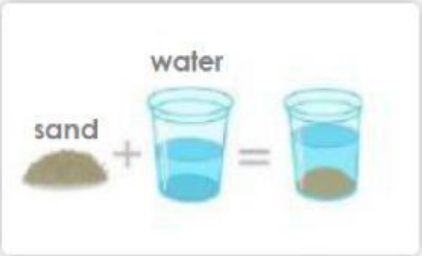

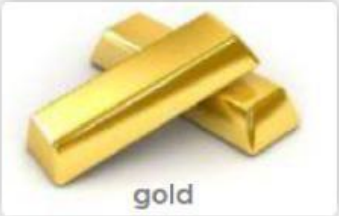

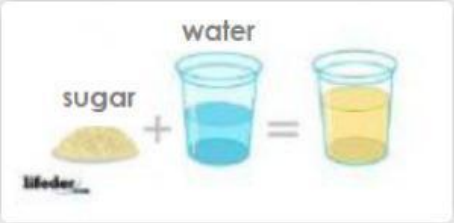

Specify the type of substance:

| pure substance | homogeneous | heterogeneous |
|---|---|---|
| | | |

## 6. Name the human bones:

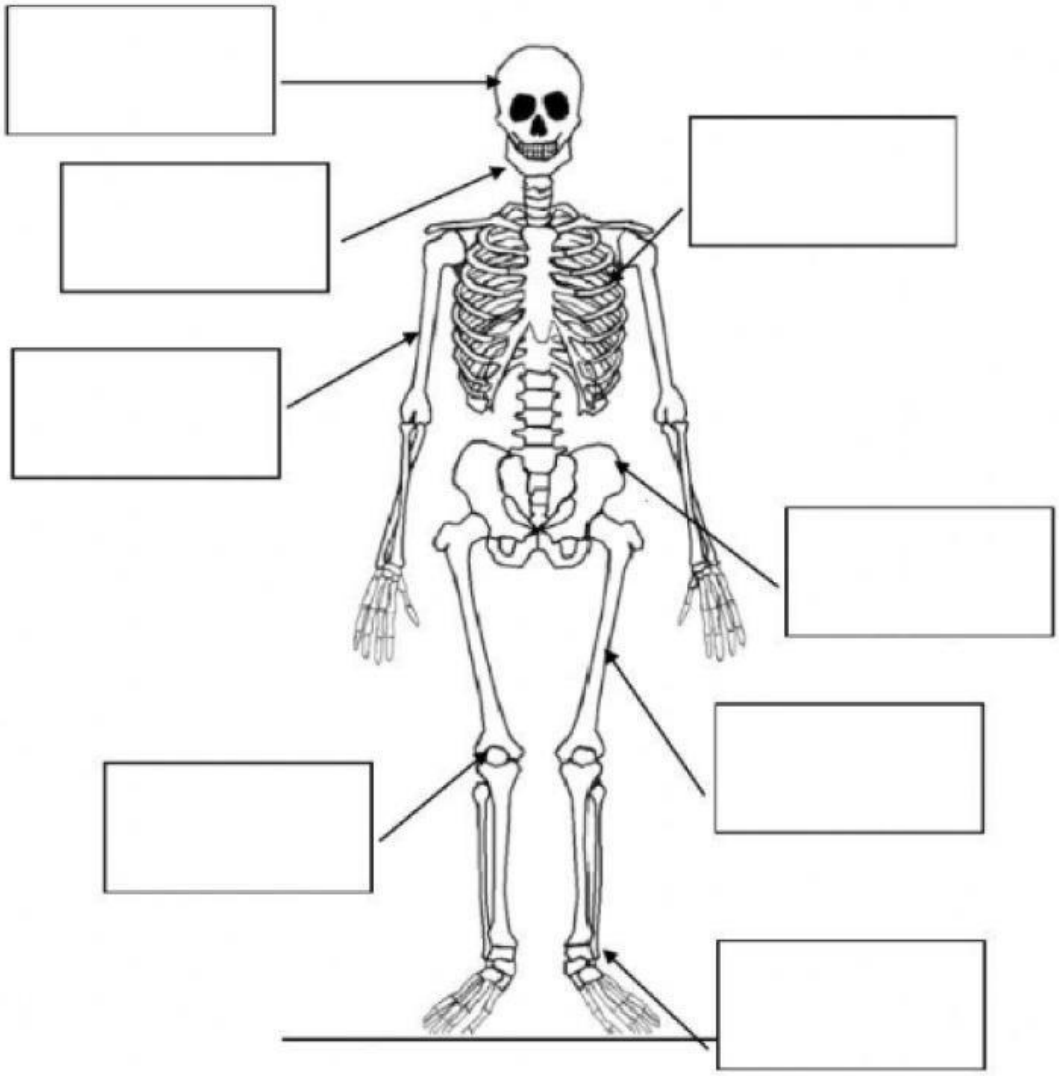

LIVEWORKSHEETS

## 7. Choose if the resource is renewable or non-renewable:

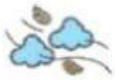
wind _____

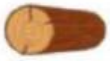
wood _____

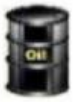

oil _____

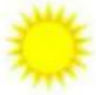
sunlight _____

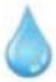
water _____

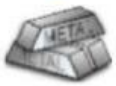

metal ore _____

## 8.

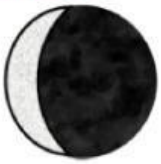

Match the lunar phases:

full moon


half moon

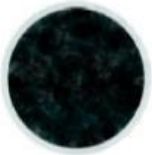
crescent moon

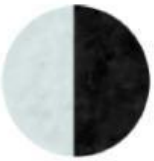
new moon

LIVEWORKSHEETS