Pictograph

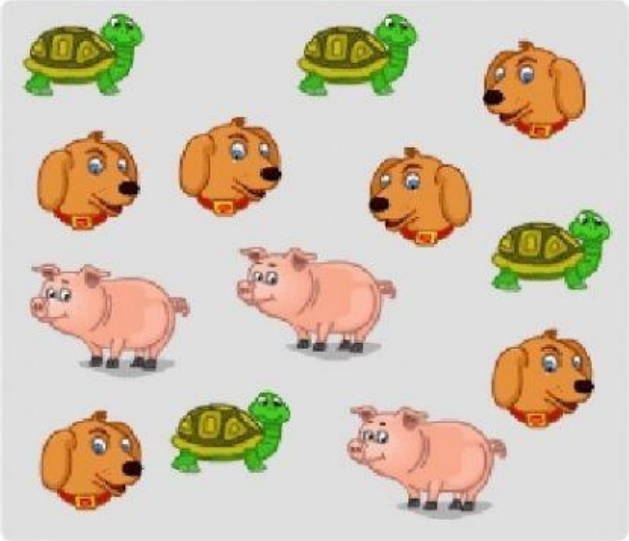

Collect the Data, complete the Pictograph and answer the questions.

DATA	

Choose a name for the Pictograph.

1. Drag and drop the animals in the box above to complete the pictogaph.
2. Which animal has the most?
3. How many more turtles are there than pigs? 3 1 4

LIVEWORKSHEETS