Fraction

Match the fraction below with the correct answer.

1. 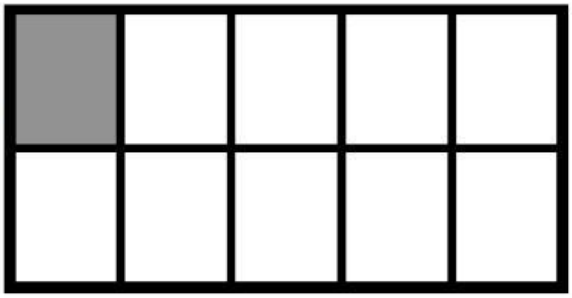

2. 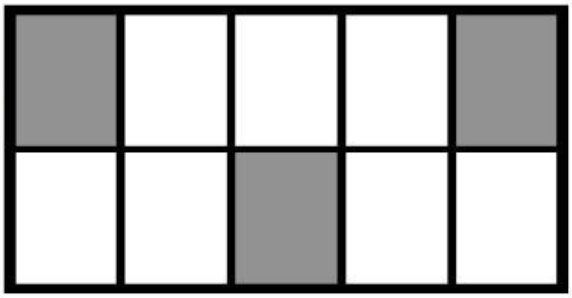

3. 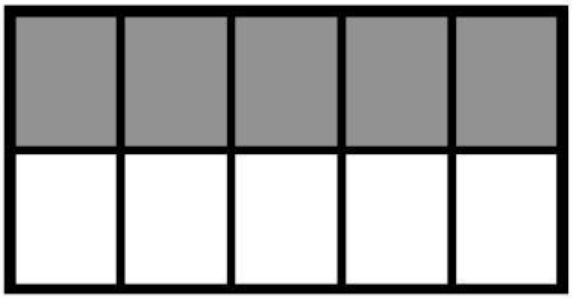

4. 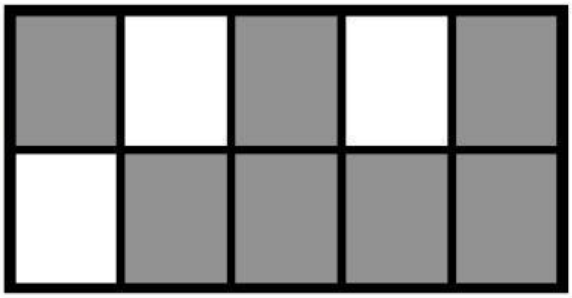

$\frac{5}{10}$

$\frac{1}{10}$

$\frac{7}{10}$

$\frac{3}{10}$

LIVEWORKSHEETS

Fraction

Match the fraction below with the correct answer.

1. 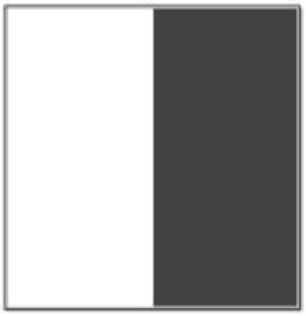

Two over four

2. 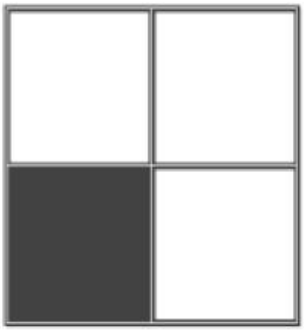

One over two

3. 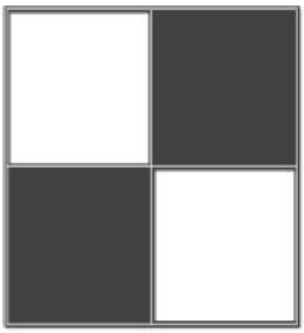

Three over four

4. 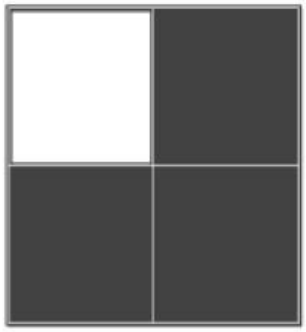

One over four

LIVEWORKSHEETS

Fraction

Match the fraction below with the correct answer.

1. 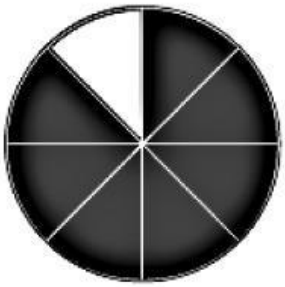

2. 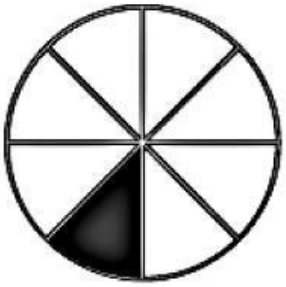

3. 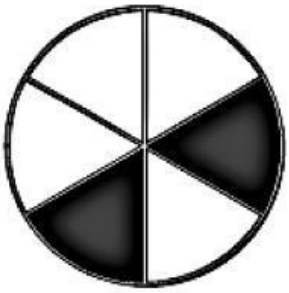

4. 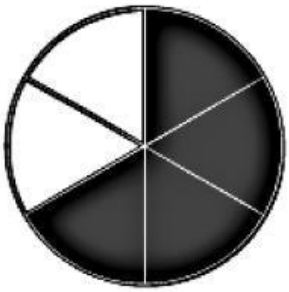

Two over six

Seven over eight

Four over six

One over eight

LIVEWORKSHEETS