Prism And Cylinder

Name:

Class / No. :

Fill in the answer with numbers : Have students fill in their answers with the correct numbers.

clause	prism and cylinder	Basearea (square unit)	Volume (cubic unit)
1.	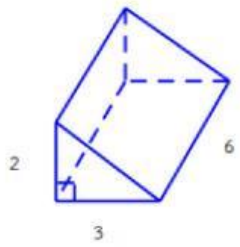		
2.	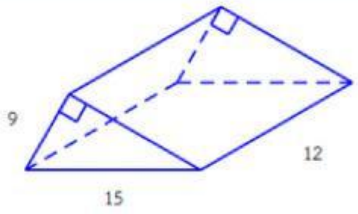		
3.	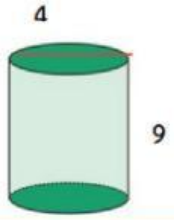		
4.	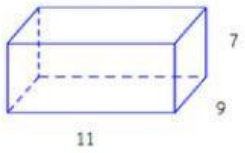		
5.	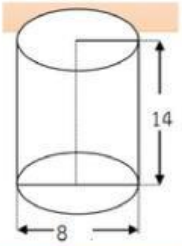		

LIVEWORKSHEETS