Mathematic For Preschoolers

By Teacher Janetty

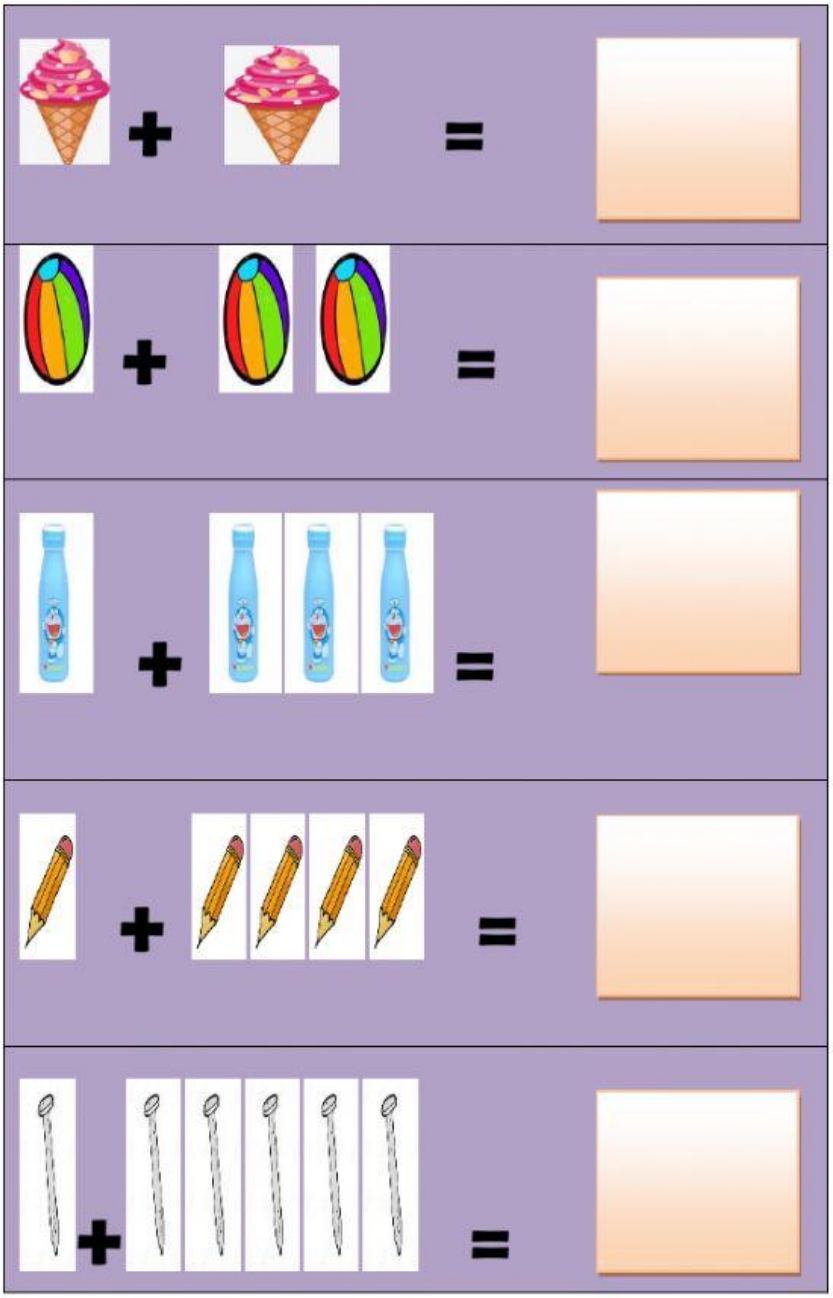

Please choose the correct answer.

5

6

2

4

3

LIVEWORKSHEETS