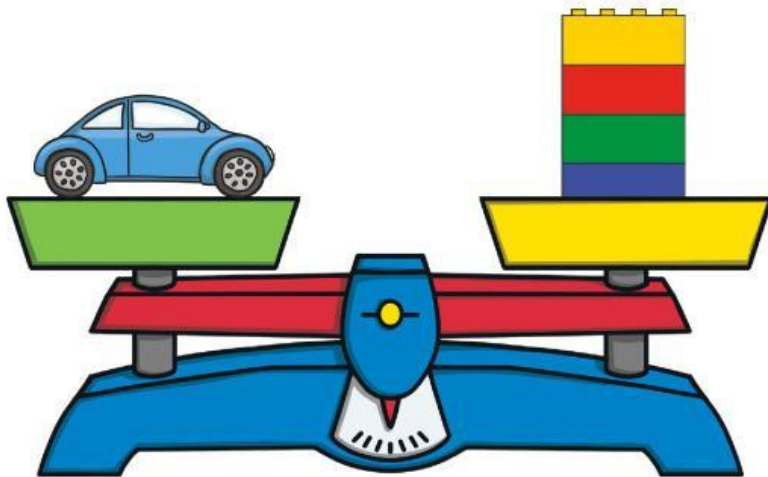



Measure Mass

1. Read the sentences.
Choose true or false from the drop-down menu.


The car weighs the same as 4 bricks.



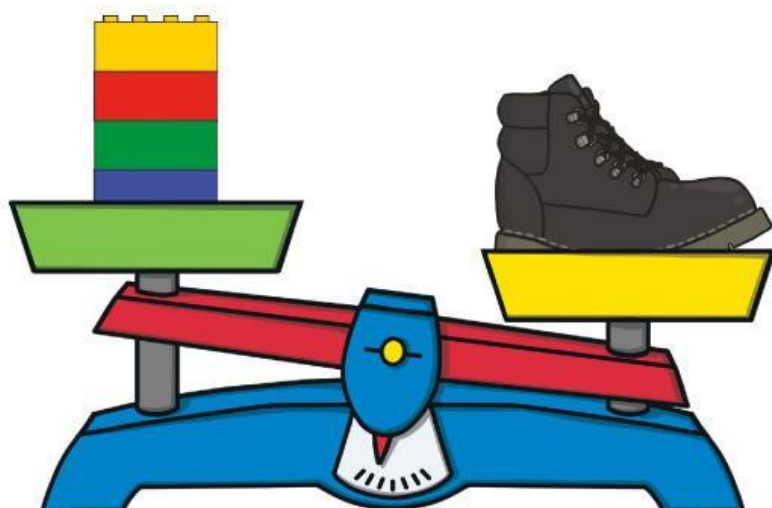
The robot weighs the same as 4 bricks.






The water bottle weighs the same as 5 bricks.



The shoe does not weigh the same as 4 bricks.



2.



The banana weighs the same as bricks.

Which fruit is the heaviest?

Explain your answer.

How many bricks might the grapes weigh?

3. How many pens weigh the same as 4 marbles? Type your answer in the box on the scales.

