April 2021 Math Theme: Developing, Using, and Evaluating Probability Models"
Pre/Post Unit Math Assessment Grades 6-8

Level 4

1.

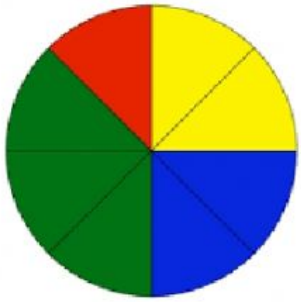

What is the probability of the spinner landing on yellow?

$\frac{\square}{\square}$

2.

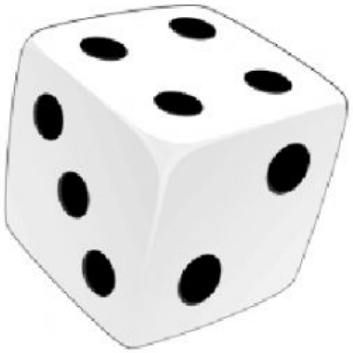

What is the probability of throwing a 6?

$\frac{\square}{\square}$

PMC Method Used: _____

Completed Task: Yes _____ No _____

LIVEWORKSHEETS

3. Which coin you are **most likely** to pull out of the coin jar?

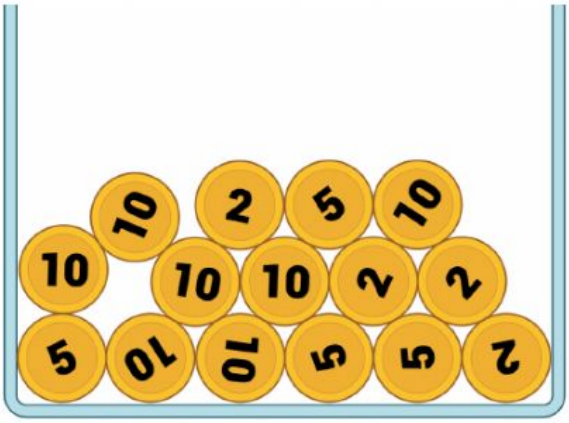

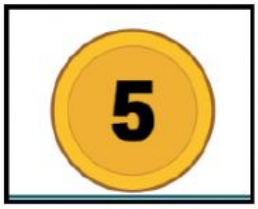

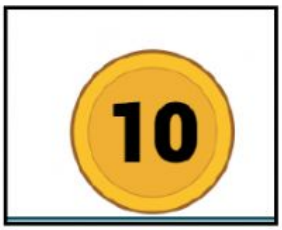

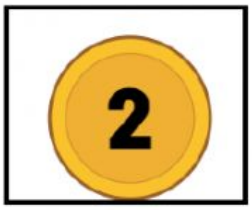

PMC Method Used: _____

Completed Task: Yes _____ No _____

LIVEWORKSHEETS

4.

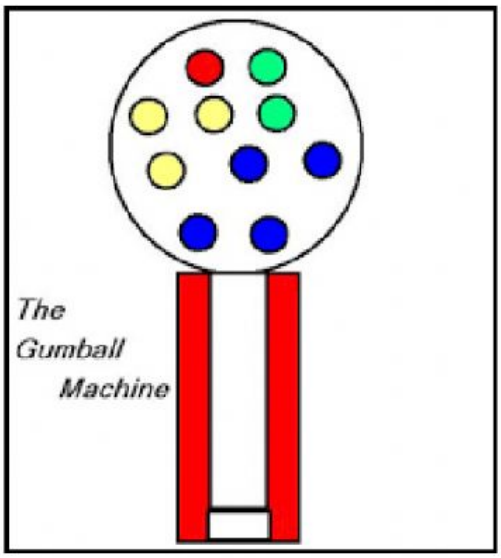

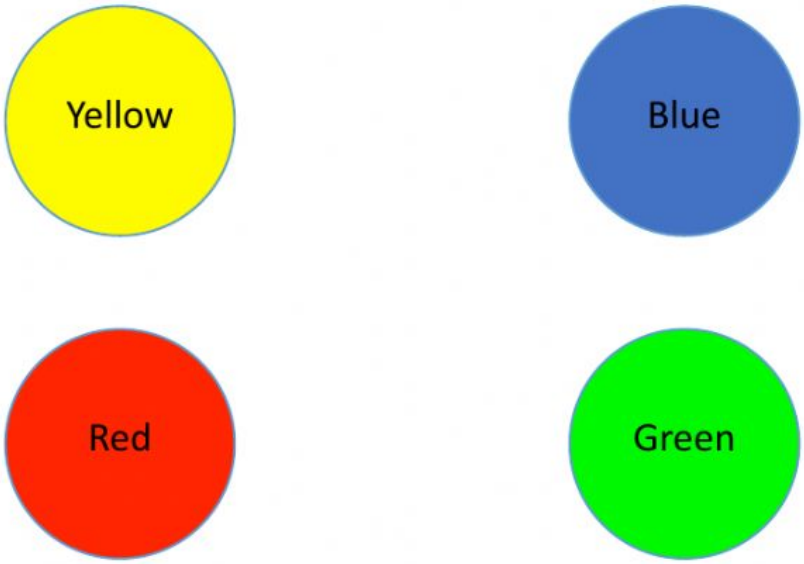

It is **less likely** to get a _____ gum-ball than any other color.

PMC Method Used: _____

Completed Task: Yes _____ No _____

LIVEWORKSHEETS