APPLE MATH

จงใส่คำตอบที่ถูกต้อง

7+1=	1+2=	5+3=
6+2=	2+0=	3+4=
5+0=	3+1=	5+2=
9+0=	4+4=	3+4=
2+4=	5+5=	1+3=
3+1=	4+6=	3+4=
2+6=	3+3=	2+6=

LIVEWORKSHEETS