Schede didattiche sugli angoli

- Scrivi in ogni riquadro se si tratta di un angolo concavo o convesso.

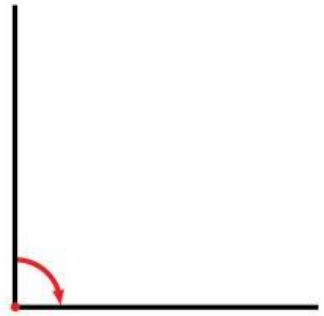

Angolo .....

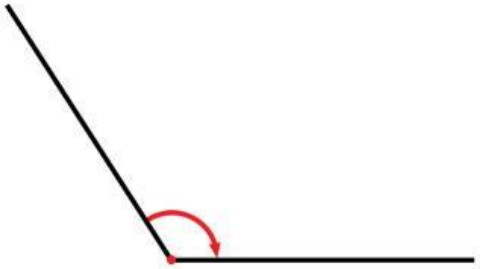

Angolo .....

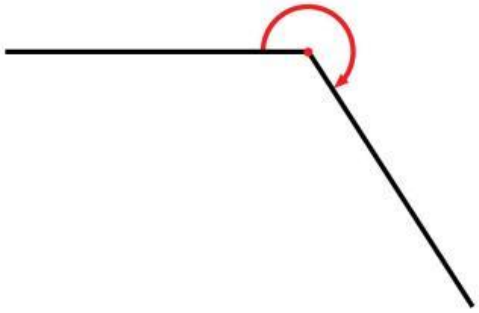

Angolo .....

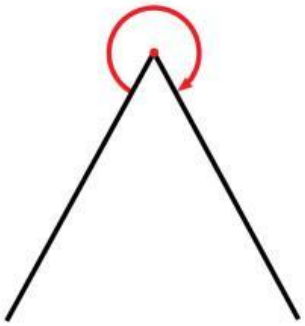

Angolo .....

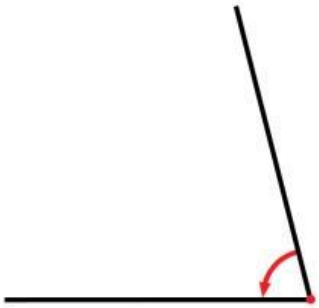

Angolo .....

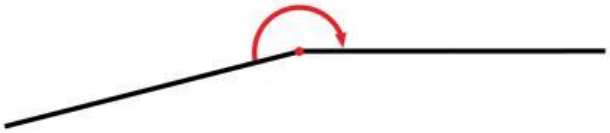

Angolo .....

© Pianetabambini.it LIVEWORKSHEETS