MATHEMATICS

DIRECTIONS: Drag and drog the the days of the week in the correct order.

Sunday
Friday

Friday

Monday

Saturday

Thursday

Tuesday

Wednesday

Directions: Select the next month of the year.

January, February, _____, April

May, _____, July, _____

September, _____, November, _____

Directions: Follow the directions.

a.

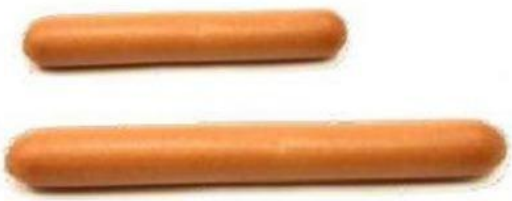

Which hotdog is shorter?

LIVEWORKSHEETS

b. Which pencil is longer?

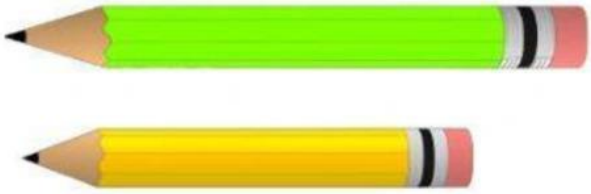

c. Which lighthouse is taller?

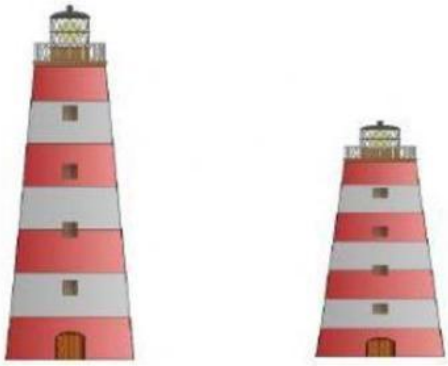

d. Which item is heavier?

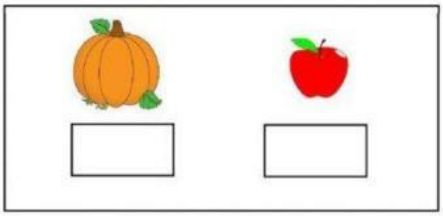

e. Which item is lighter?

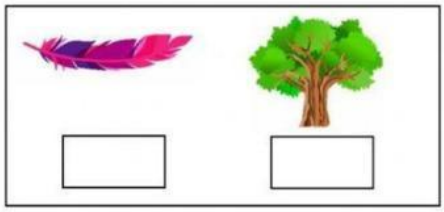

LIVEWORKSHEETS

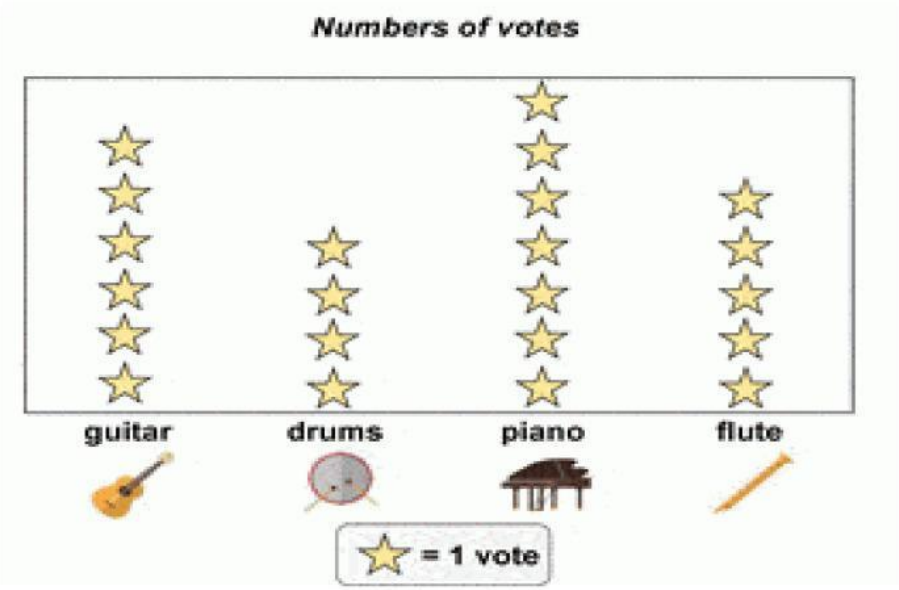

Directions: Use the picture graph to answer the questions.

a. Which instrument has the most vote? _____

b. Which instrument have the least votes?_____

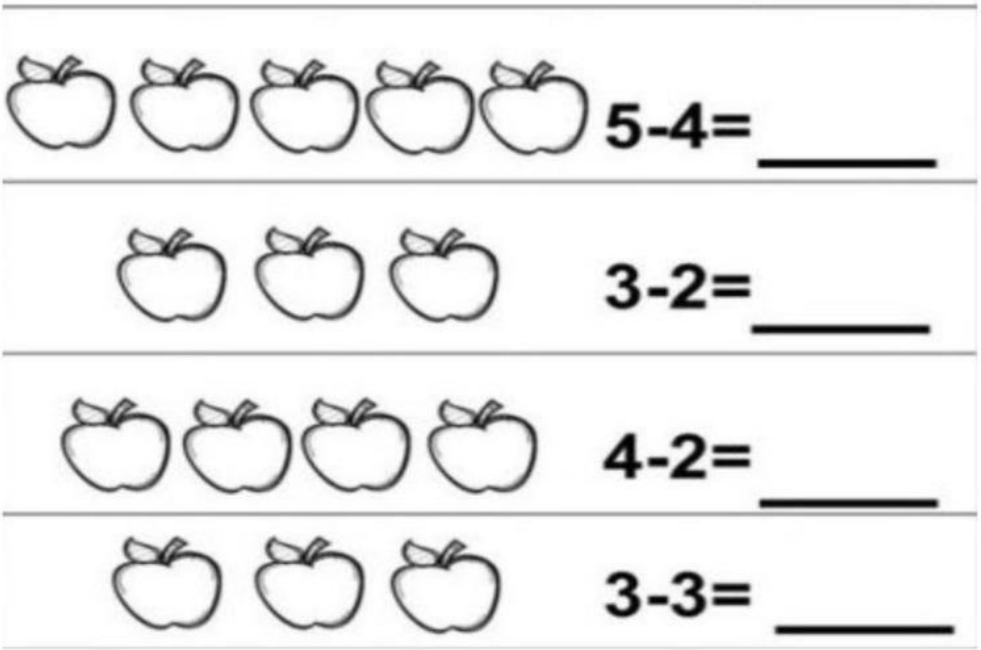

DIRECTIONS: Subtract.

LIVEWORKSHEETS

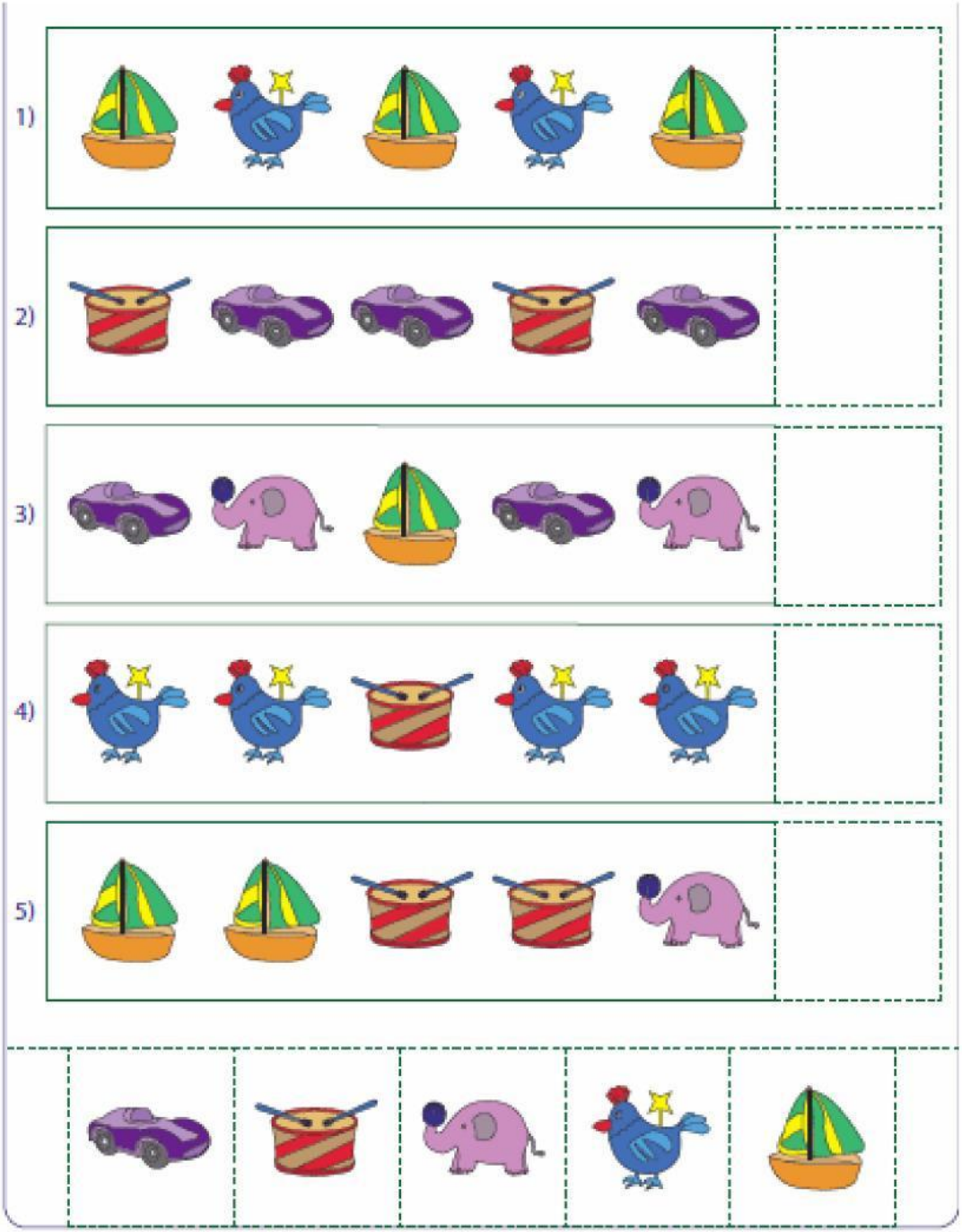

Directions: Drag and drop to continue the pattern.

LIVEWORKSHEETS