SCIENCE FORM 3 - CHAPTER 1
TOPIC 1.1

QUESTION 1

Nervous system involves several components which are receptor, nerve cells and effector to detect stimulus and produce response. Match the components with the correct function.

Receptor	Carry impulse
Nerve Cells	Produce response
Brain	Detects stimulus and produces impulse
Effector	Interpret impulse and produce information

QUESTION 2

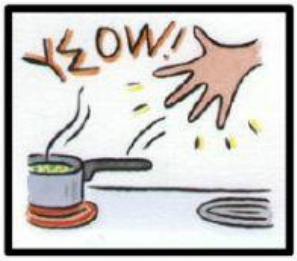

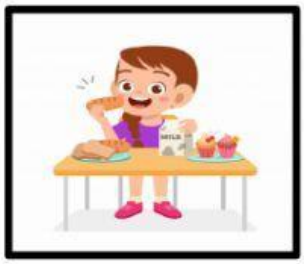

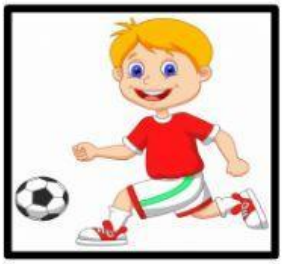

State whether the action in the following pictures are voluntary or involuntary actions.

Voluntary	Voluntary	Involuntary

LIVEWORKSHEETS