Directions: Subtract using the number line.
(Jump backwards while you solve)

14 - 6 = 8	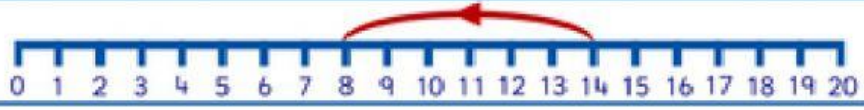
17 - 5 =	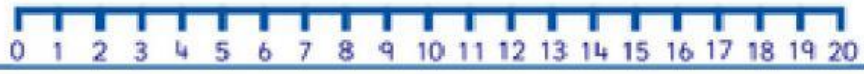
20 - 9 =	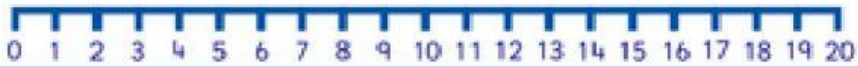
12 - 7 =	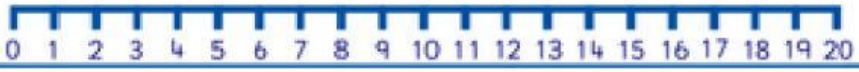
19 - 10 =	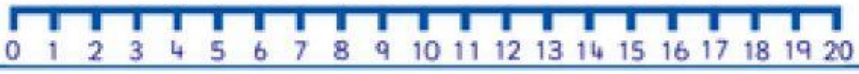
11 - 4 =	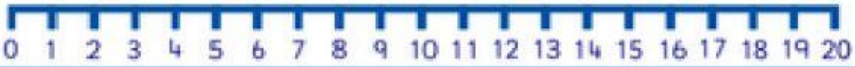
15 - 11 =	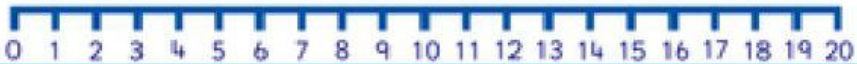
16 - 3 =	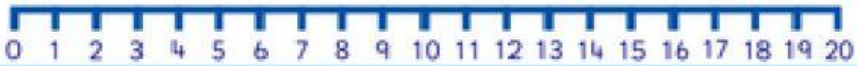

LIVEWORKSHEETS

LIVEWORKSHEETS