Write the correct time underneath each clock. The first one has been done for you.

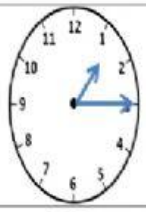	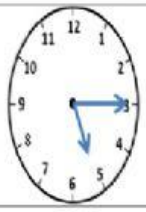	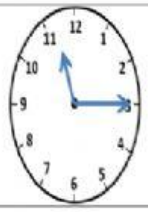
Quarter past 1	Quarter past ___	Quarter past ___
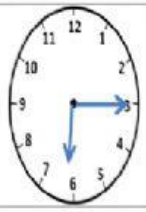	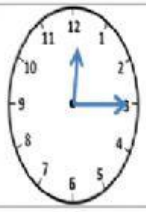	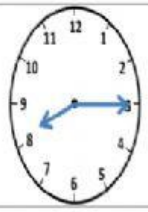
Quarter past ___	Quarter past ___	Quarter past ___
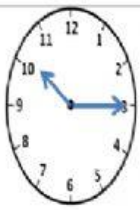	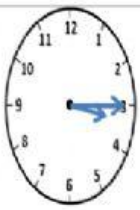	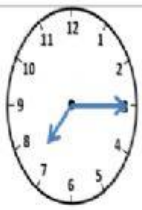
Quarter past ___	Quarter past ___	Quarter past ___

Write the correct time underneath each clock. The first one has been done for you.

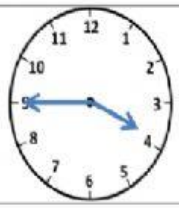	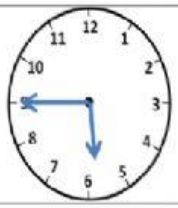	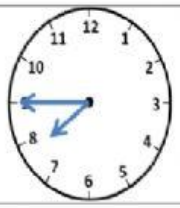
Quarter to 4	Quarter to ___	Quarter to ___
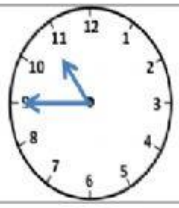	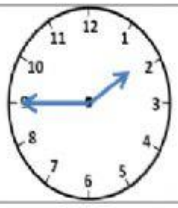	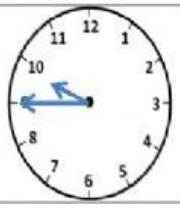
Quarter to ___	Quarter to ___	Quarter to ___
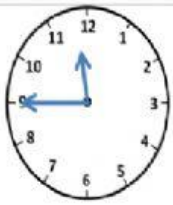	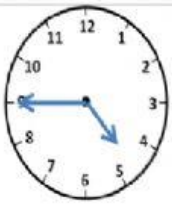	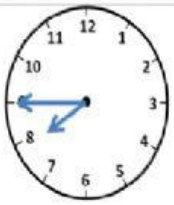
Quarter to ___	Quarter to ___	Quarter to ___

LIVEWORKSHEETS