Name …….

Write down how many blocks are in each set.

1) 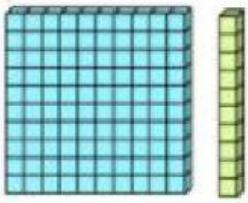 _____ blocks	2) 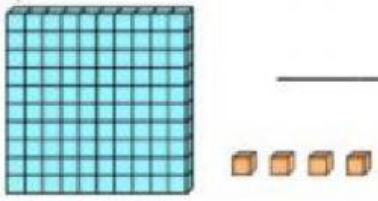 _____ blocks
3) 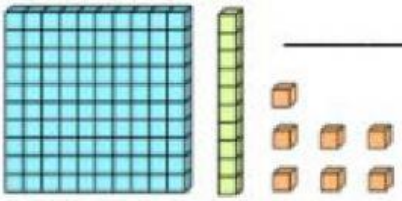 _____ blocks	4) 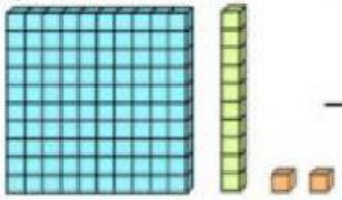 _____ blocks
5) 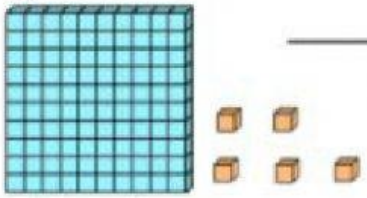 _____ blocks	6) 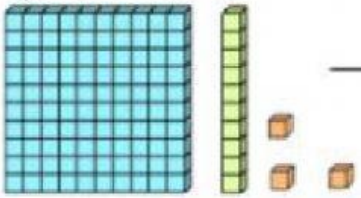 _____ blocks
7) 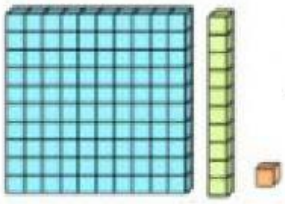 _____ blocks	8) 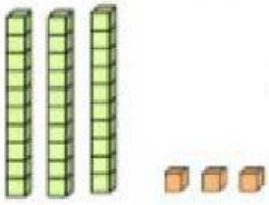 _____ blocks

LIVEWORKSHEETS