# Gorputz geometrikoak: piramideak eta prismak

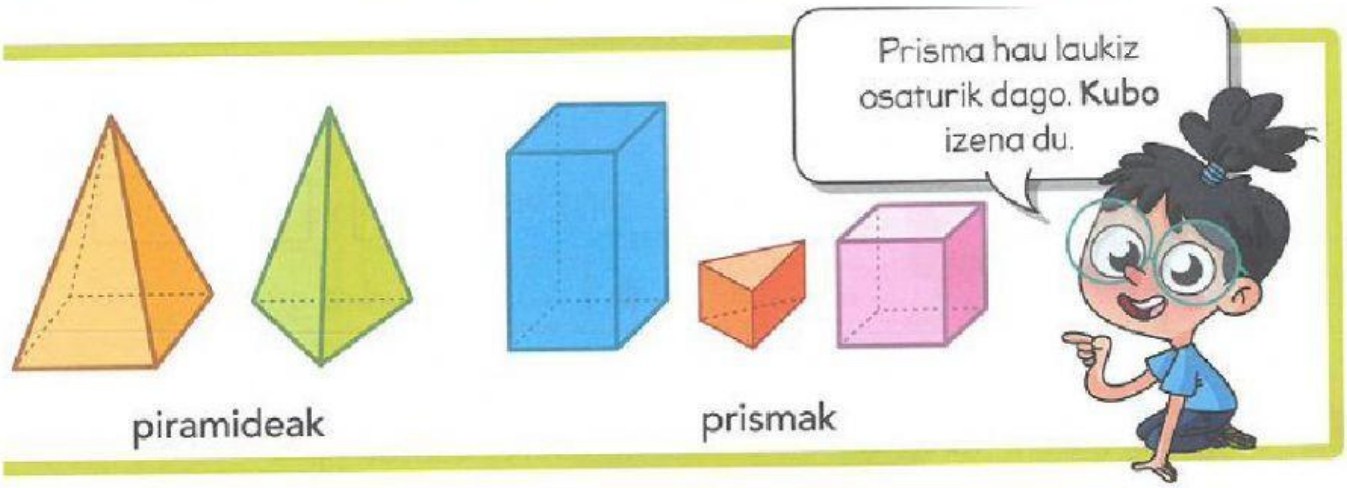


1.

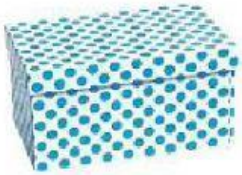

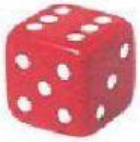

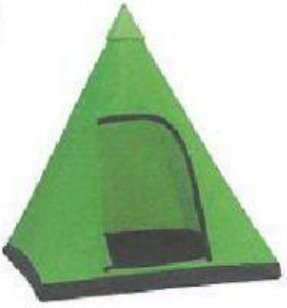

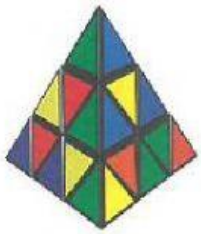

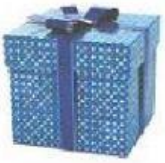

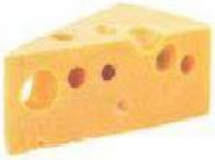

Zer forma dute gorputz geometriko hauek? Idatzi beren izenak.

LIVEWORKSHEETS

## 2.

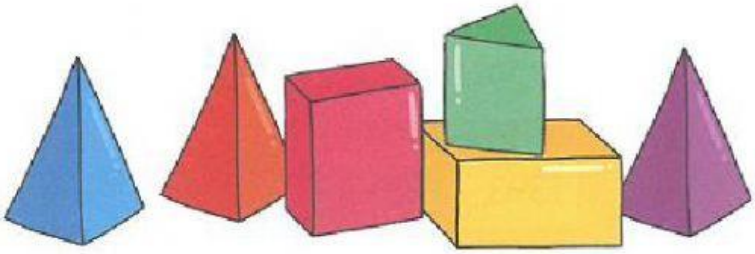

Zenbatu eta idatzi.

| | |
|---|---|
| piramideak | |
| prismak | |

## 3.

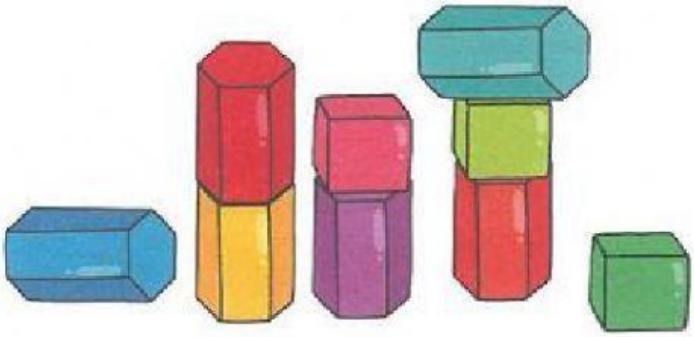

Zenbat kubo daude? Eta zenbat prisma?

☐ kubo daude.

☐ prisma daude.

## 4.

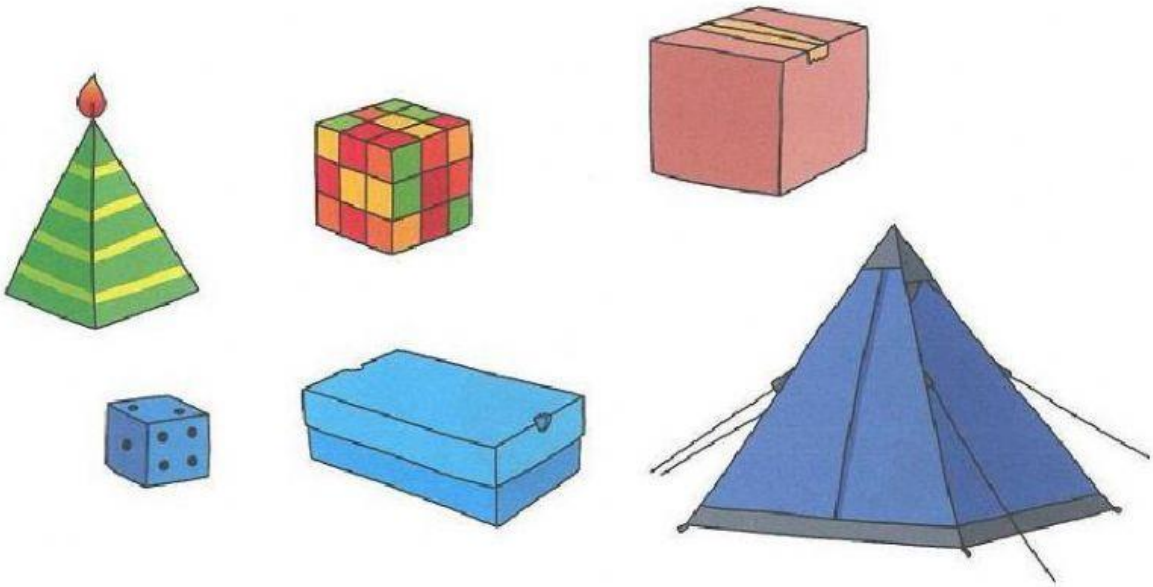

Nor naiz? Irakurri eta seinalatu.

– Kolore urdina dut.

– Ez naiz prisma.

LIVEWORKSHEETS

5.

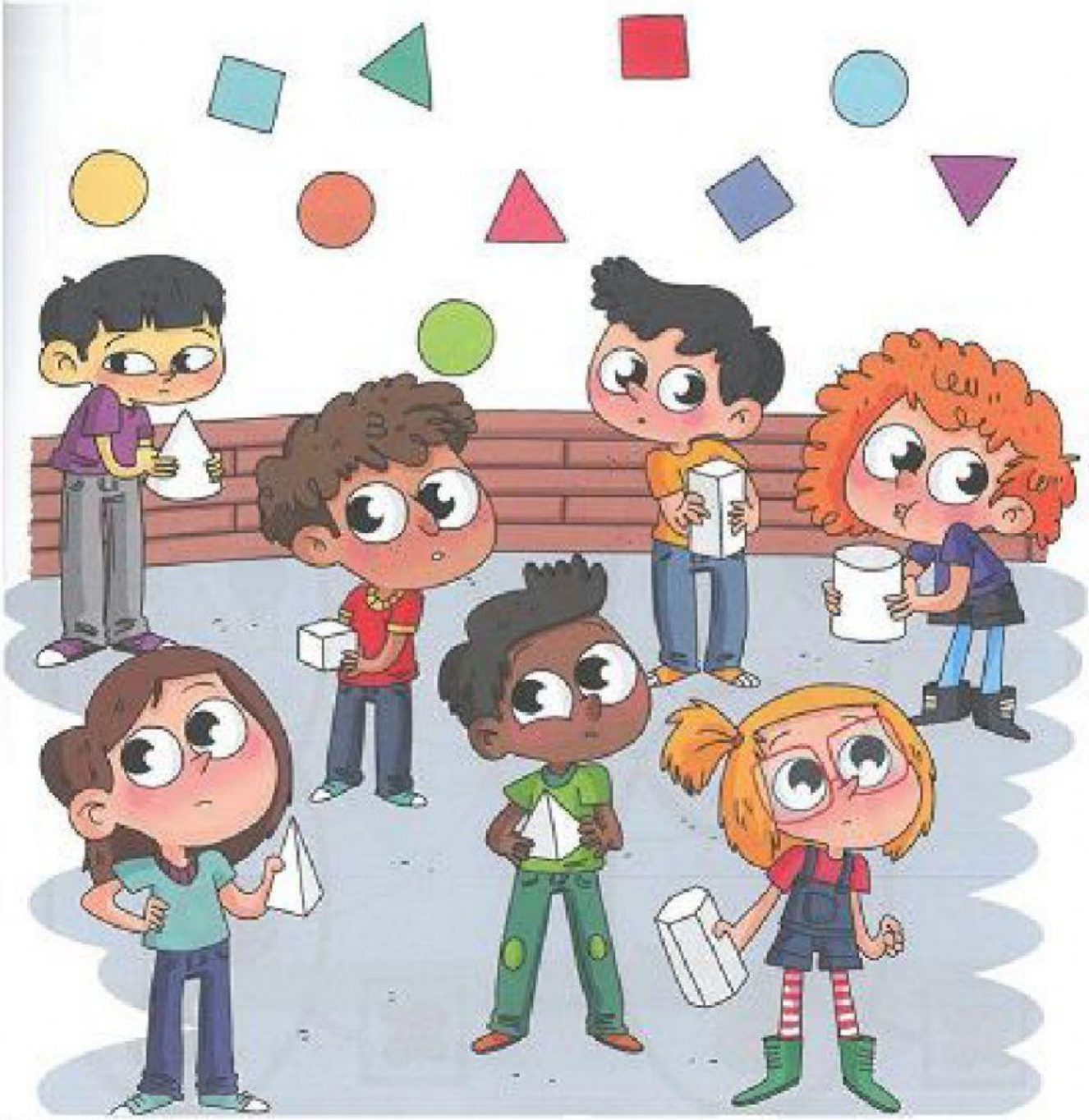

Begiratu forma-irudi berriari! Zure ustez nork ez du parterik hartu? Seinalatu eta azaldu.

Ozen

Azalpena: _____

_____

LIVEWORKSHEETS