9. *Halves and Quarters*

Name : ***Sub:Maths***

Class: IV ***Marks:10***

Q.1 Color one-half of the following fractions:-

(a) 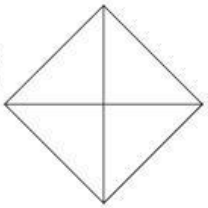

(b) 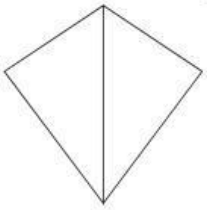

(c) 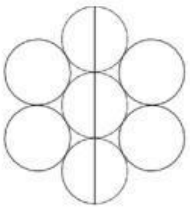

(d) 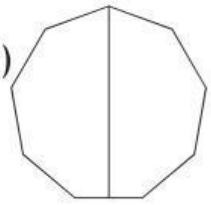

Q.2 Color one-third of the following fractions:-

(a) 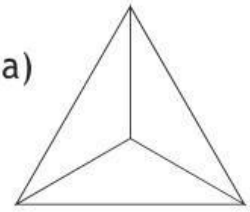

(b) 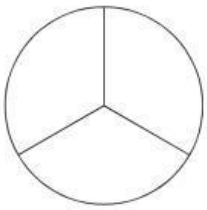

(c) 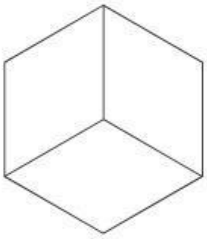

(d) 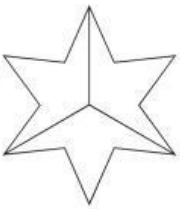

Q.3 Color one-fourth of the following fractions:-

(a) 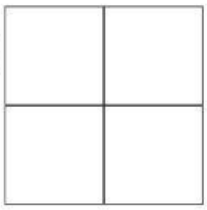

(b) 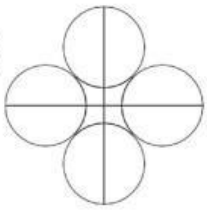

(c) 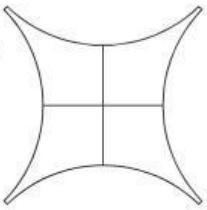

(d) 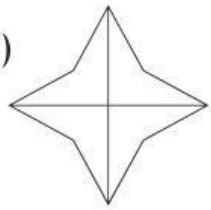

Q.4 What part of the whole is shaded?

(a) 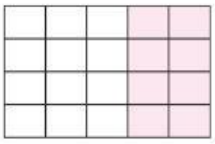 _____

(b) 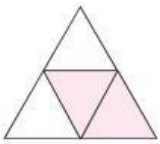 _____

(c) 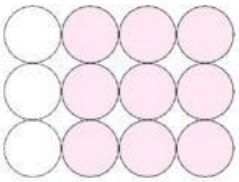 _____

(d) 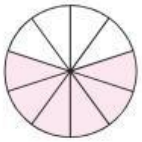 _____

(e) 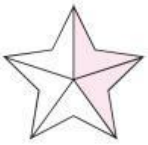

(f) 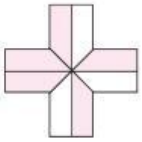

LIVEWORKSHEETS