KENDRIYA VIDYALAYA INS MANDOVI VEREM, GOA.	
CLASS: 8 A/B	WORKSHEET: 1
SUBJECT: COMPUTER	

Select the right option:

1. **An _____ is a step by step procedure for solving problems.**
2. **Algorithms are used for calculations and _____.**
3. **Algoritms play a key role in developing computer _____ .**
4. **The word READ is used when you want an _____ from the user.**
5. **A _____ is a diagrammatic representation of a problem.**

True/ False:

1. **An algorithm should not be very long.**
2. **The word STOP marks the end of an algoritm/flowchart.**
3. **There is no need to number the lines in an algorithm.**

LIVEWORKSHEETS

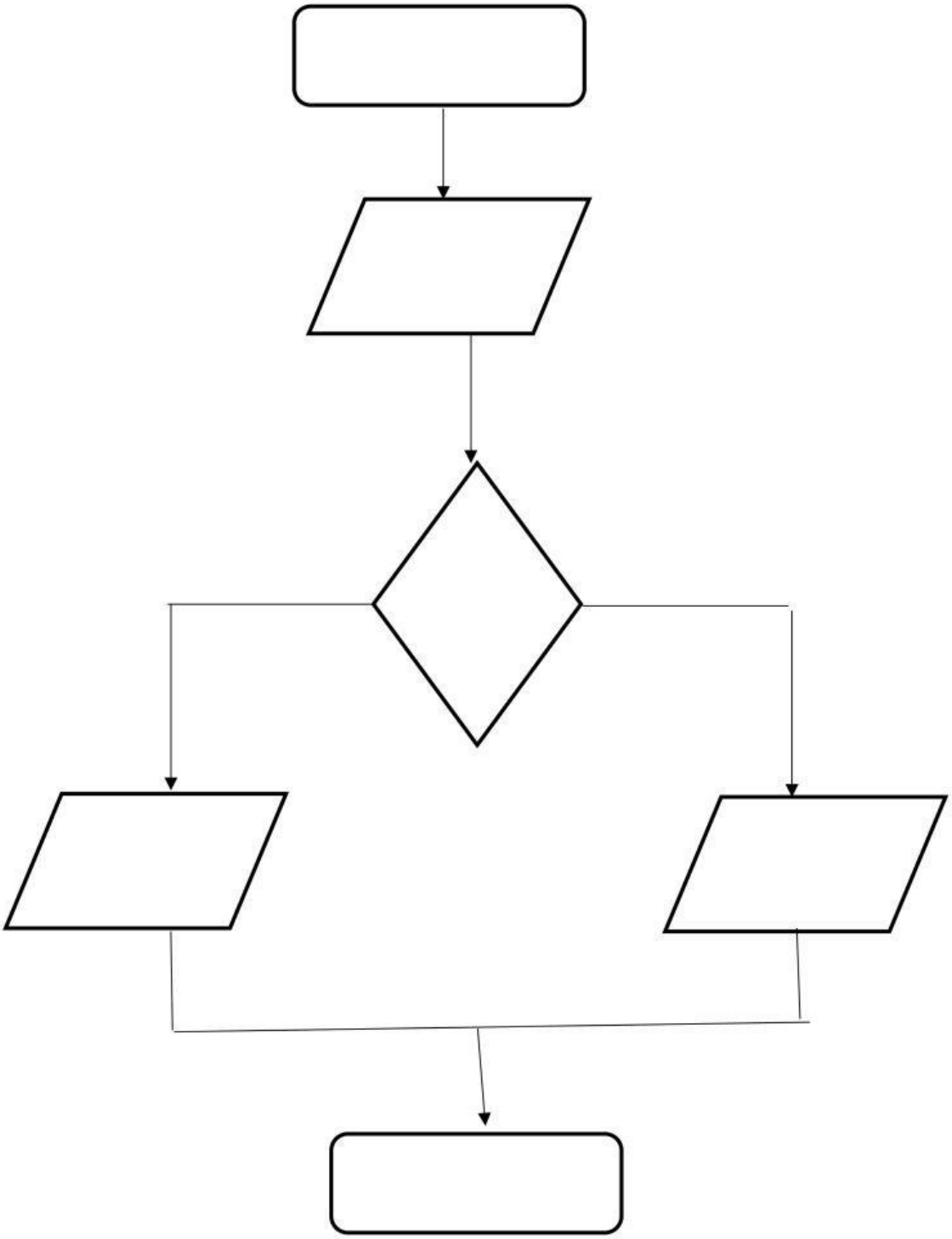

Complete the flowchart by selecting the right sequence of steps :

***Flowchart to check whether a number entered is even or odd.**

LIVEWORKSHEETS

Choose the appropriate name for elements of the flowchart :

1.	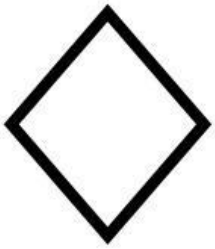	
2.	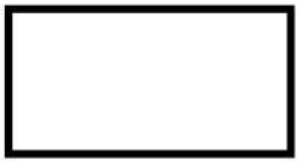	
3.	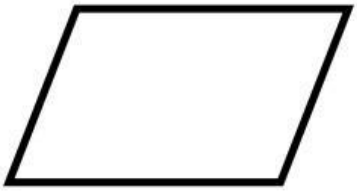	
4.	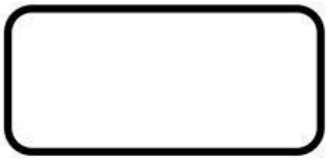	
5.	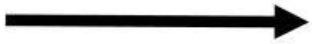	

LIVEWORKSHEETS