Name:

Class: Date:

Subject:

Type the number of how many shapes are on each card below each card. Then type in how many shapes there are altogether on the line at the end.

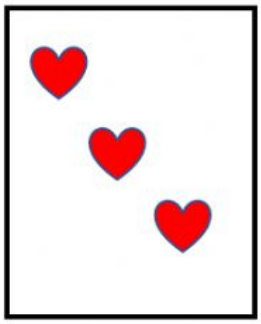

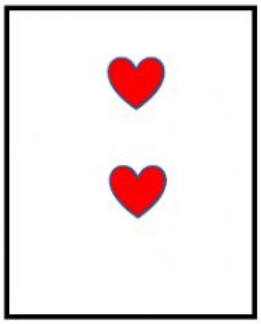

_____ + _____ = _____

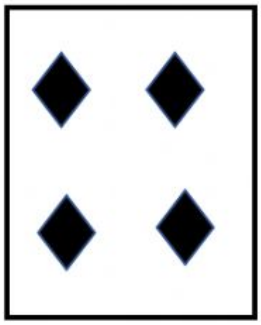

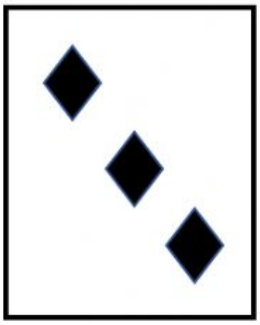

_____ + _____ = _____

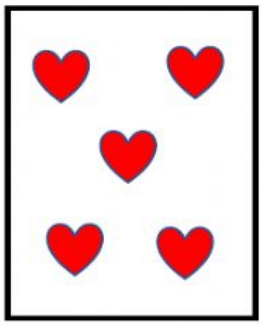

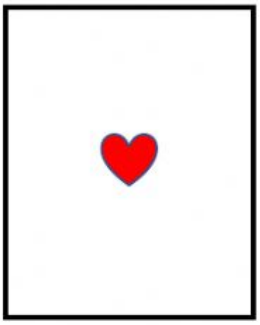

_____ + _____ = _____

LIVEWORKSHEETS