TECHNICAL DRAWING

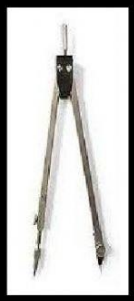

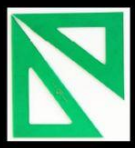

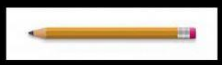

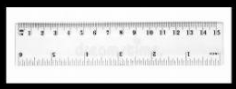

Name these instruments

Set square

Ruler

Compass

Pencil

Lines

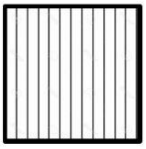

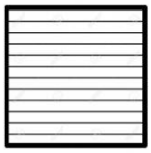

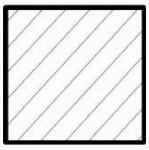

Join the name with the drawing

Horizontal parallel lines

Vertical parallel lines

45 degrees parallel lines

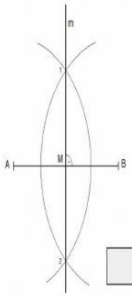

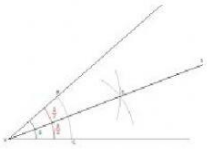

Name these geometric sketches

Bisector of a segment
Bisector of an angle
Division of a segment in equal sections

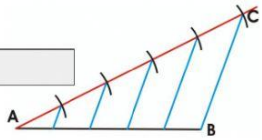

Match the forms with its name

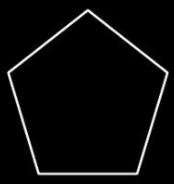

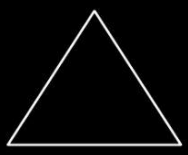

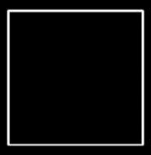

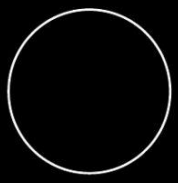

Polygon

Square

Circle

Triangle

LIVEWORKSHEETS