Square

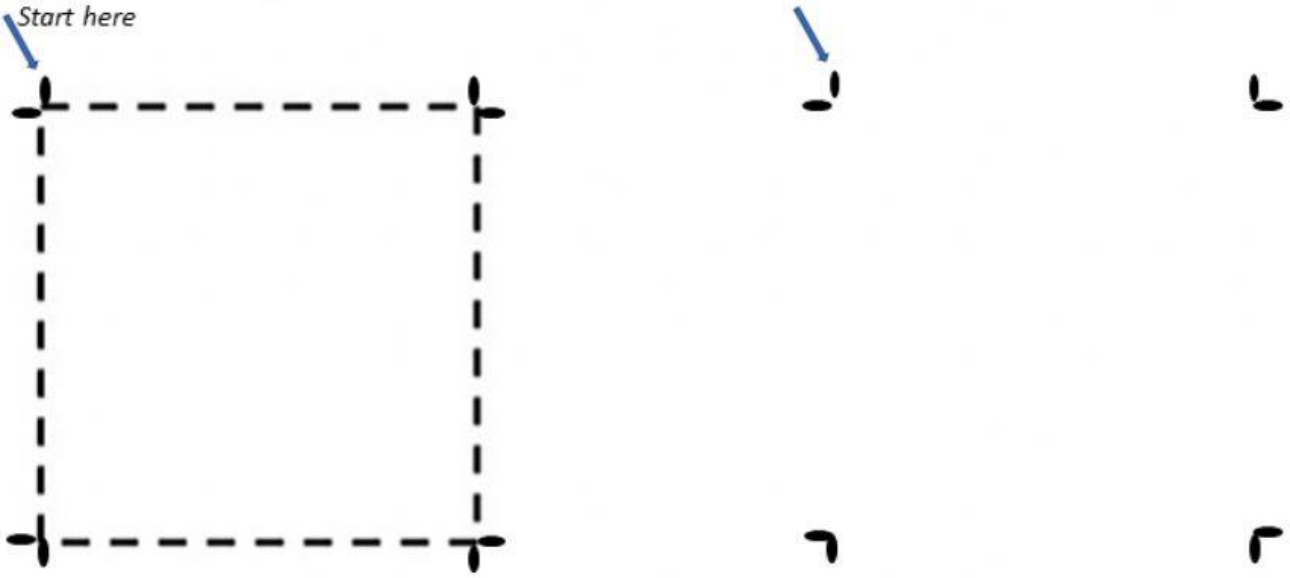

Trace the square and draw one on your own.

A square has _____ sides and _____ corners.

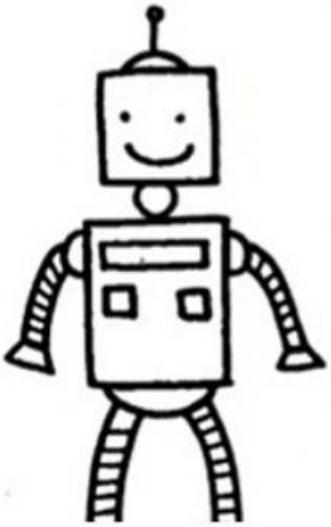

Count the squares.

I see _____ squares.

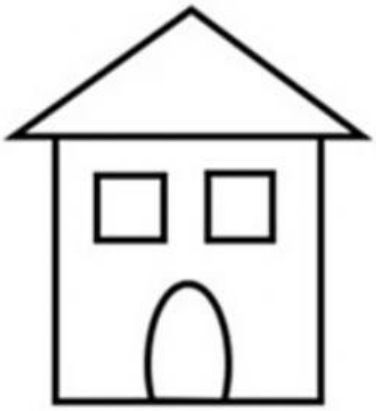

Count the squares.

I see _____ squares.