Name	Date .....

Halves and Quarters.

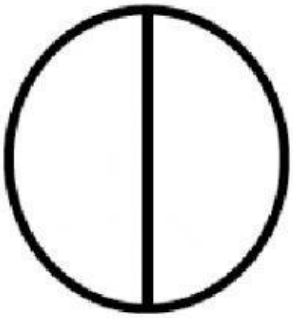

Each of these shapes has been split into halves or quarters.

Choose the correct answer.

Halves

Quarters

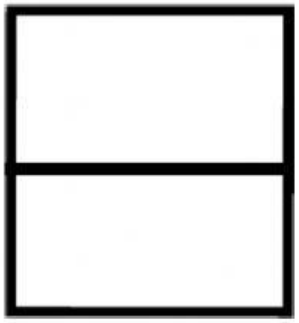

Halves

Quarters

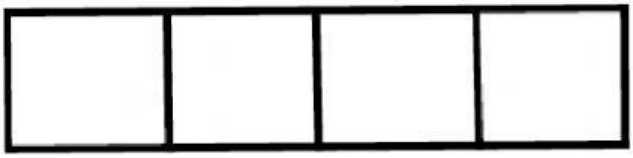

Halves

Quarters

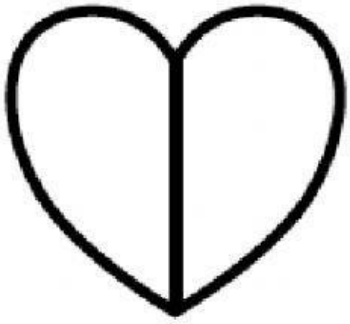

Halves

Quarters

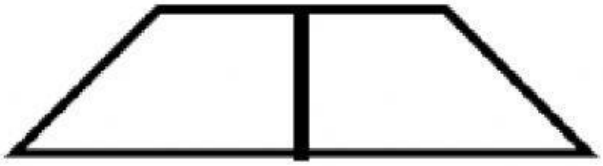

Halves

Quarters

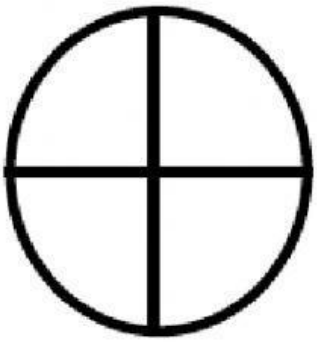

Halves

Quarters

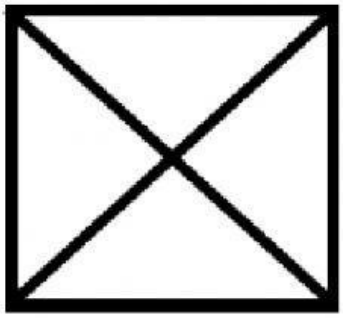

Halves

Quarters

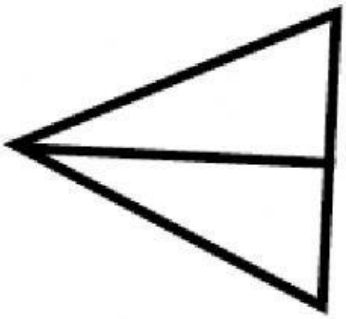

Halves

Quarters