Tell what force is shown in each picture. Select **PUSH** or **PULL**.

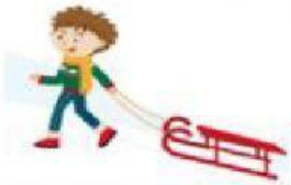

PUSH	PULL

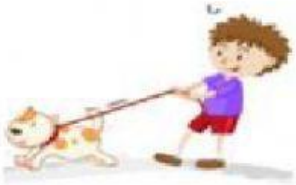

PUSH	PULL

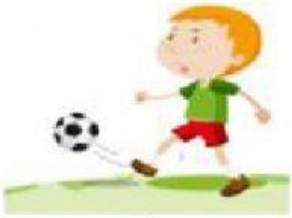

PUSH	PULL

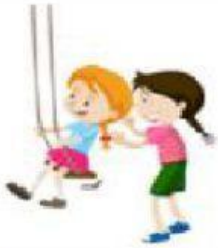

PUSH	PULL

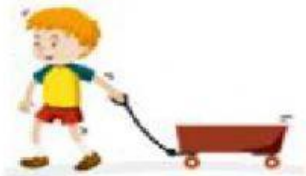

PUSH	PULL

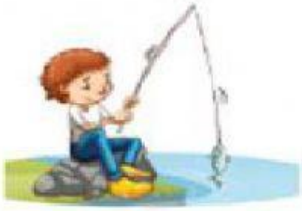

PUSH	PULL

Complete the sentences below.

When you **push** something, it moves _____ you.

When you **pull** something, it moves _____ you.

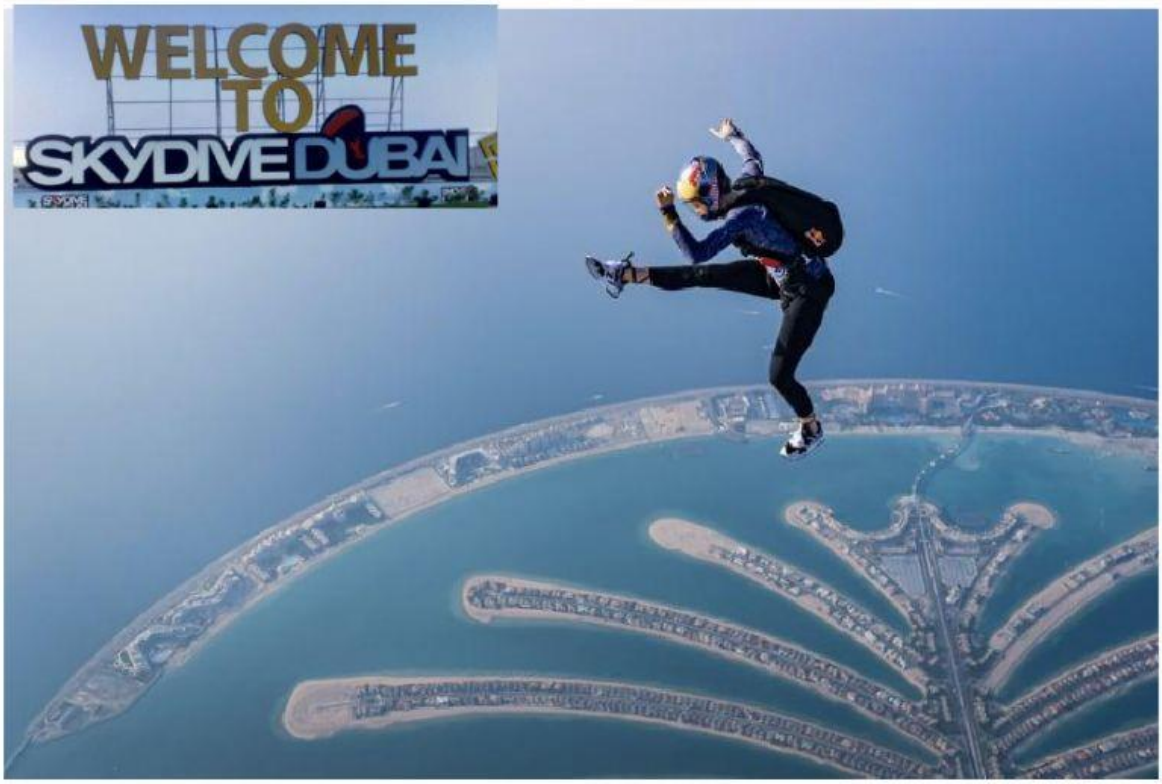

Can this man stay up in the air for the whole day? Why or why not?

SELF-ASSESSMENT

How well did I understand our Science topic today?

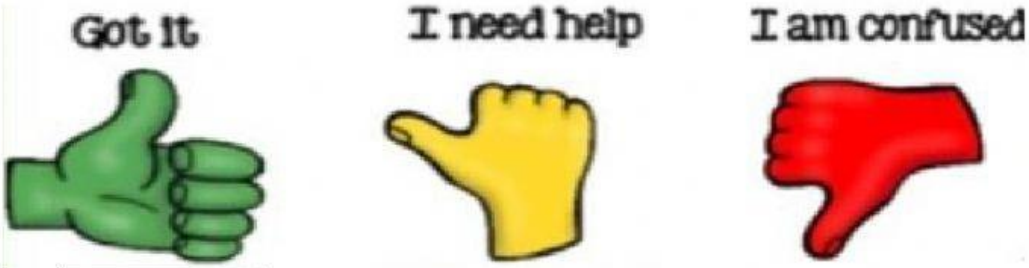

Type your level number:

3	2	1