Money Math

March 23rd,2020

Questions	Answers
1. What is the sum of the money below? 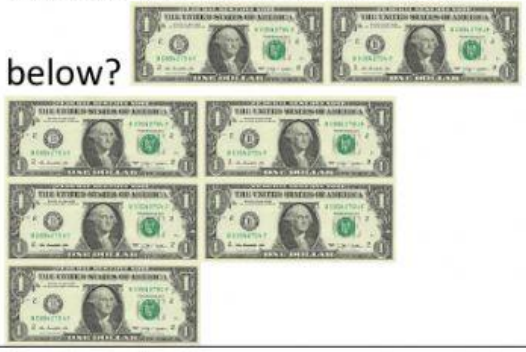	a. $7 b. $2 c. $3
2. Calculate the sum of the money below. 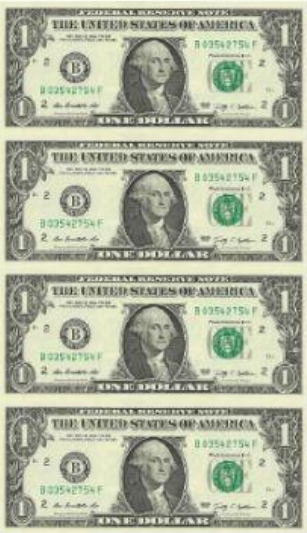	a. $1 b. $4 c. $3
3. What is the sum of the money below? 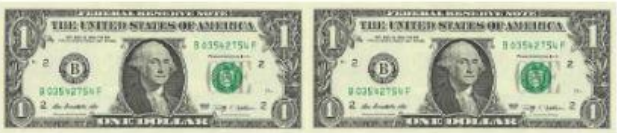	a. $4 b. $5 c. $6

LIVEWORKSHEETS

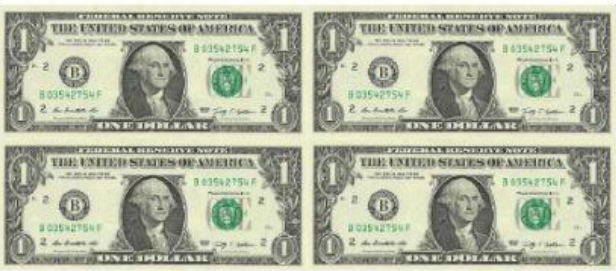	
4. Identify the value of the bill below. 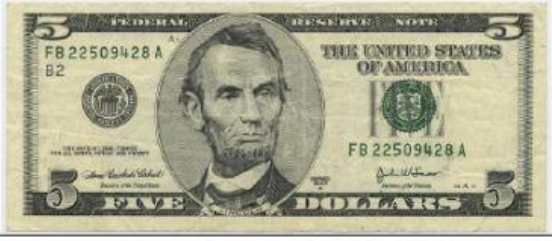	a. $3 b. $5 c. $7
5. Calculate the sum of the money below. 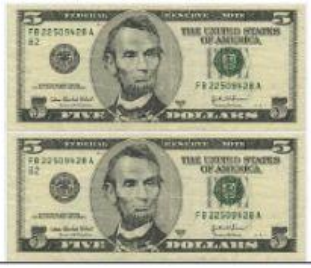	a. $4 b. $5 c. $10

LIVEWORKSHEETS