More or Less Worksheets

Count each picture in boxes below. Find the box that has more or less.

1.)

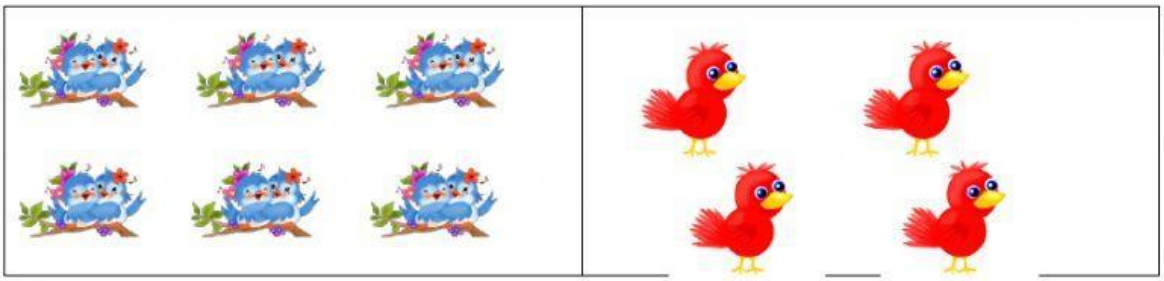

Find the box that has more.

2.)

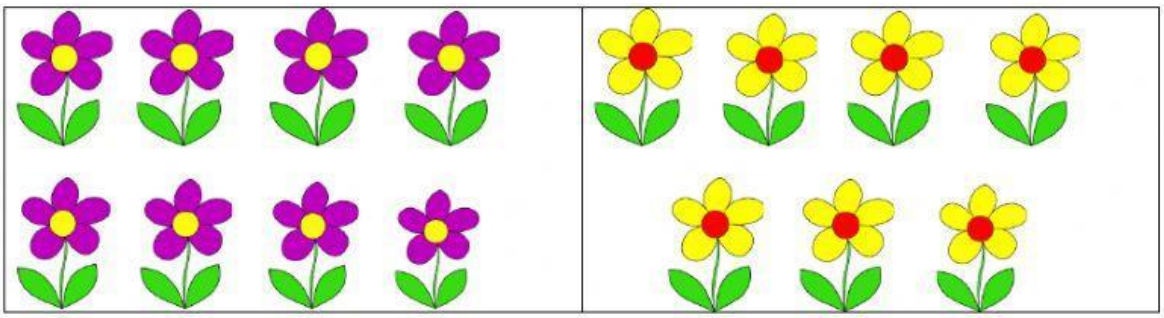

Find the box that has less.

3.)

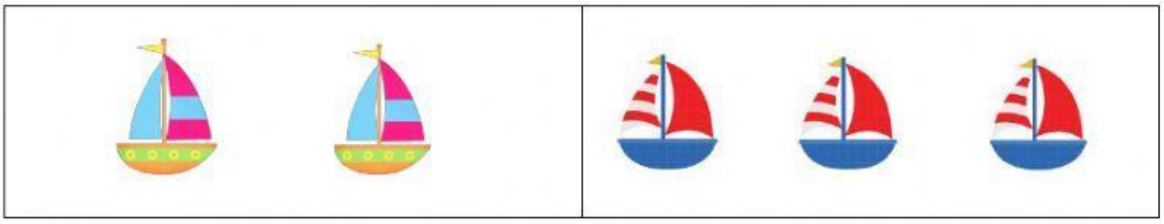

Find the box that has less.

4.)

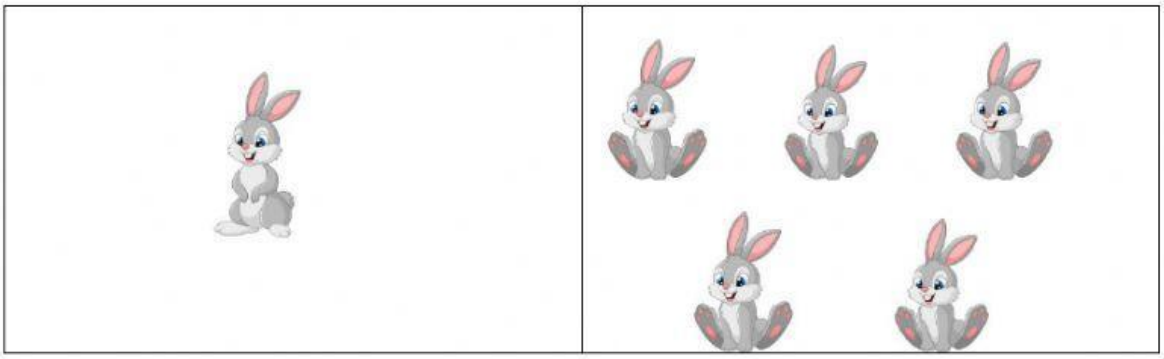

Find the box that has more.

5.)

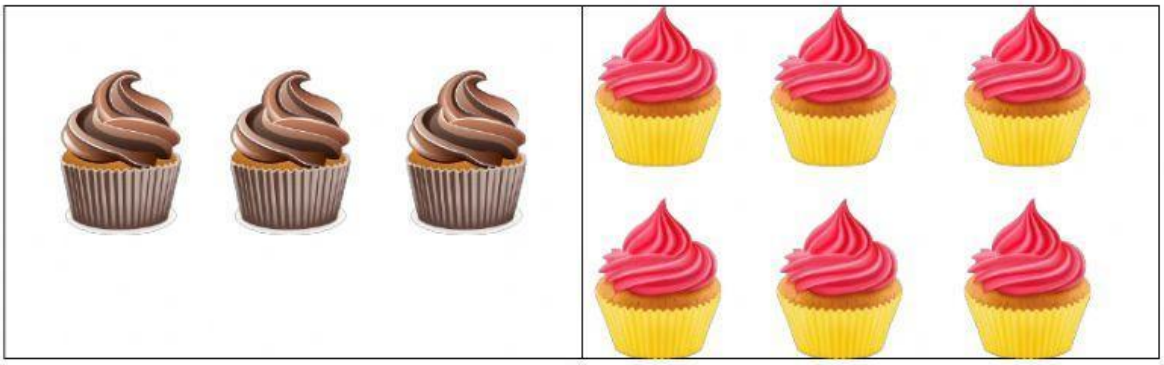

Find the box that has less.

6.)

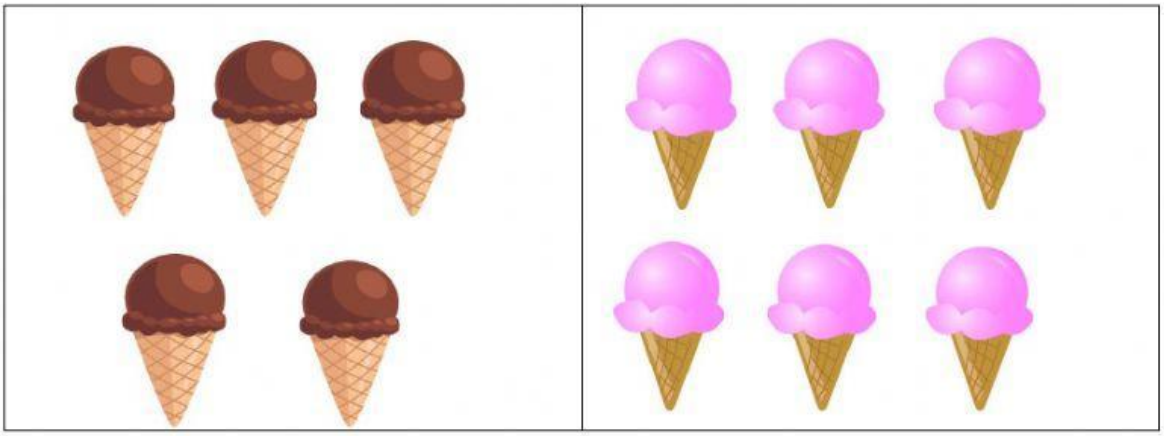

Find the box that has more.