Mathematics

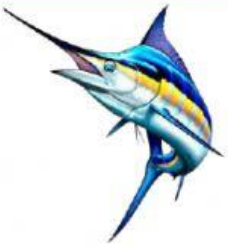

Computation

Horizontal Addition Sums to 10: Add the numbers to find the sum.

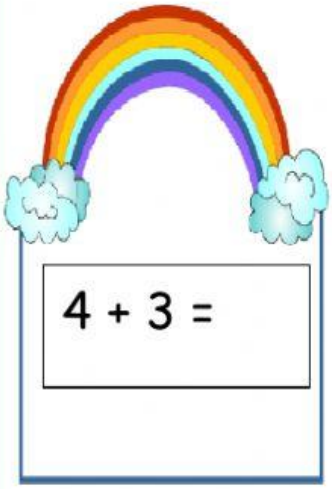

4 + 3 =

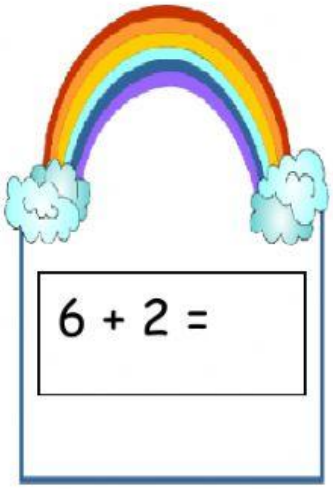

6 + 2 =

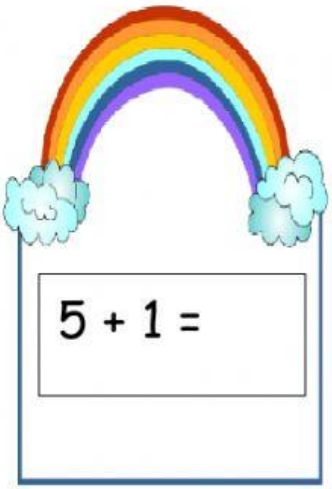

5 + 1 =

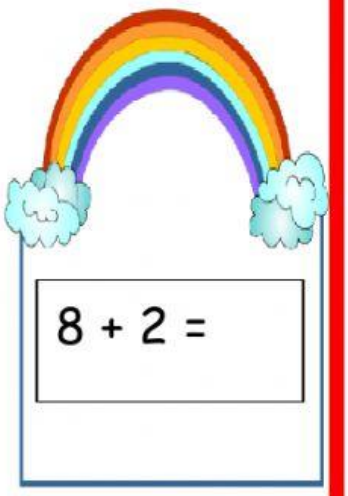

8 + 2 =

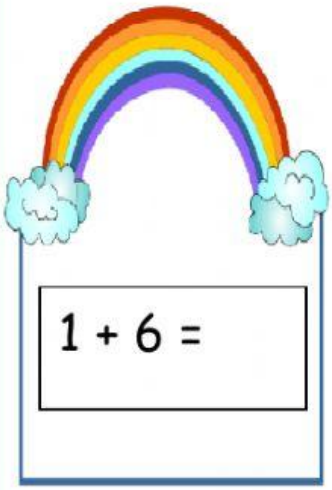

1 + 6 =

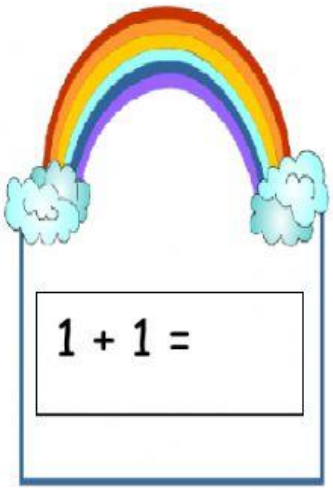

1 + 1 =

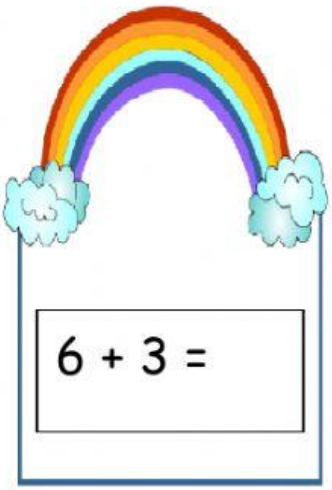

6 + 3 =

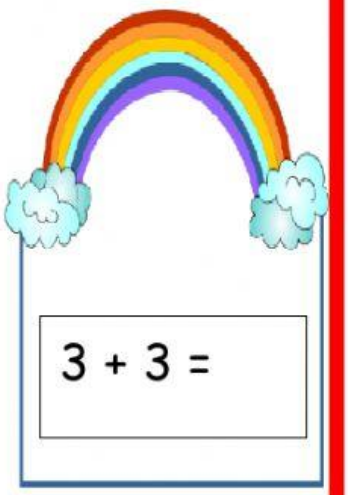

3 + 3 =