Name:

Tally Marks-Application

Count and match the value to the numbers.

Animals	Tally Marks
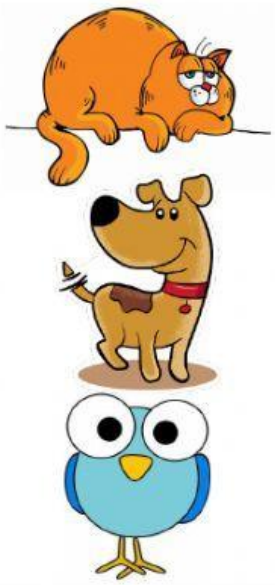	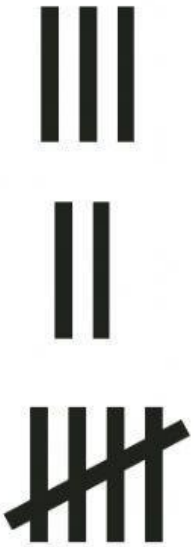

1. How many students chose cats? _____

2. How many students chose dogs? _____

3. How many students chose birds? _____

4. Which animal was the most favorite? _____

5. Which animal was the least favorite? _____