SCHEDA N. 1

LE FRAZIONI

Saper riconoscere e mettere in relazione frazioni e quantità

1. Scrivi accanto ad ogni figura la frazione corrispondente alle parti colorate.

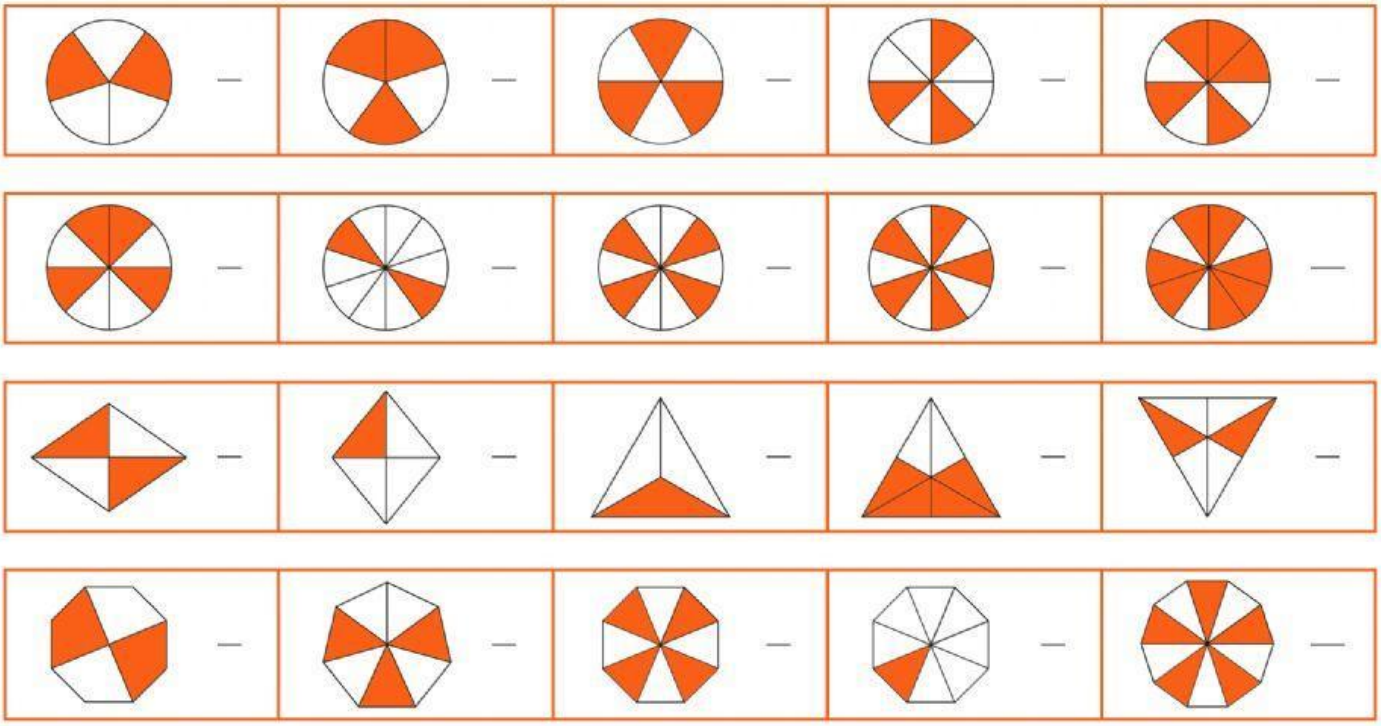